TALLER EVALUATIVO

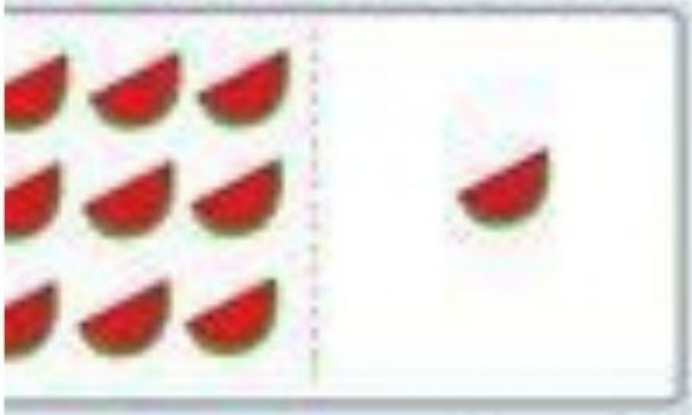

9 + 1 = ☐

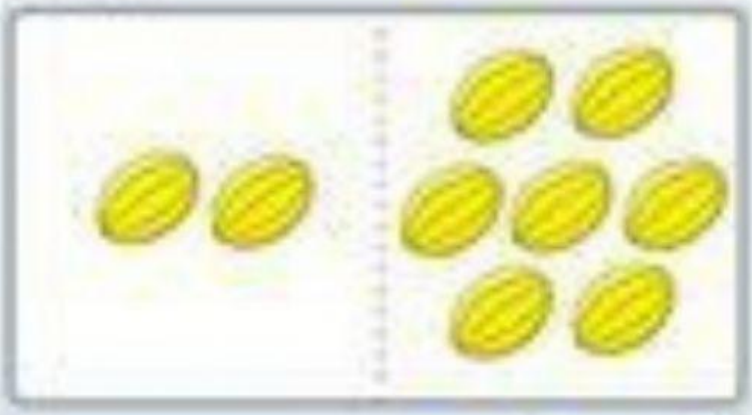

2 + 7 = ☐

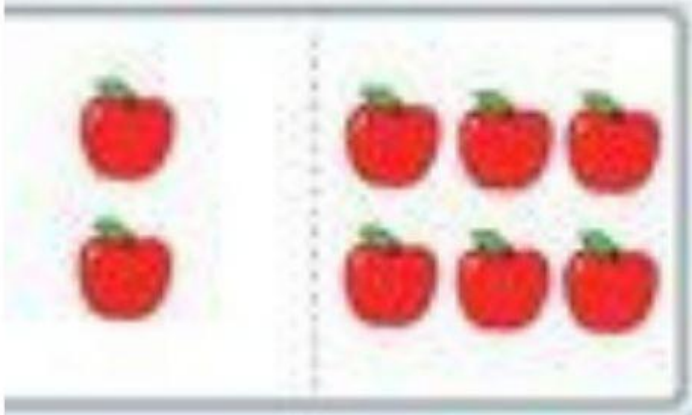

2 + 6 = ☐

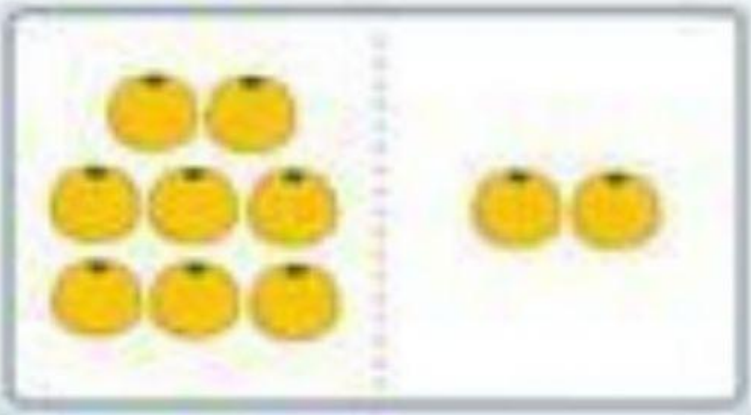

8 + 2 = ☐

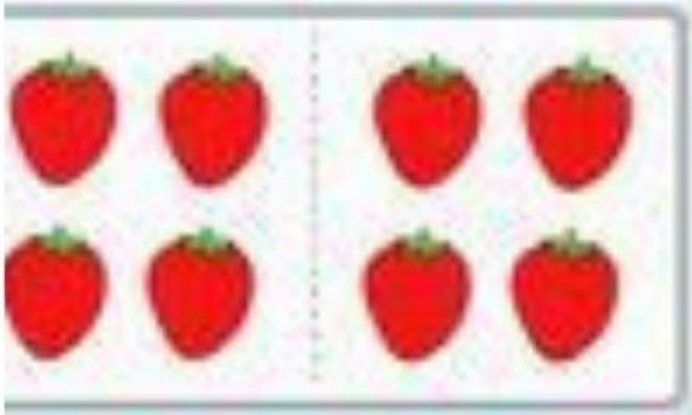

4 + 4 = ☐

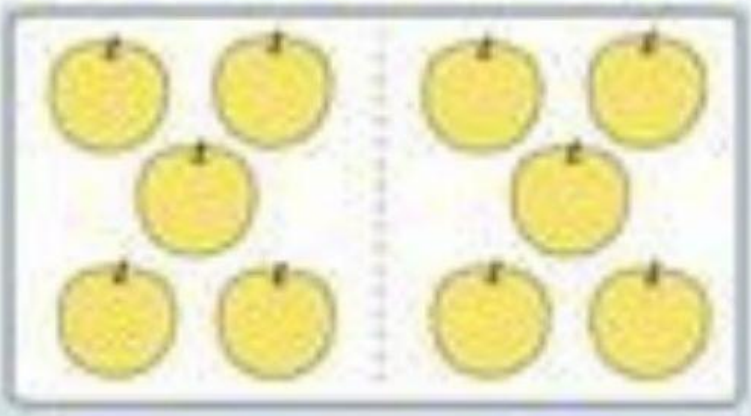

5 + 5 = ☐

LIVEWORKSHEETS