Nombre: _____

Matemáticas Salón Recurso

2DO Grado

Instrucciones: Observa las ilustraciones y establece la oración de multiplicación.

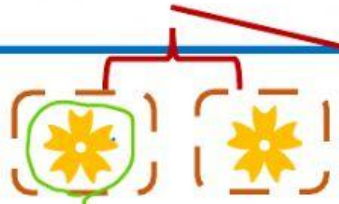	2 x 1 = 2
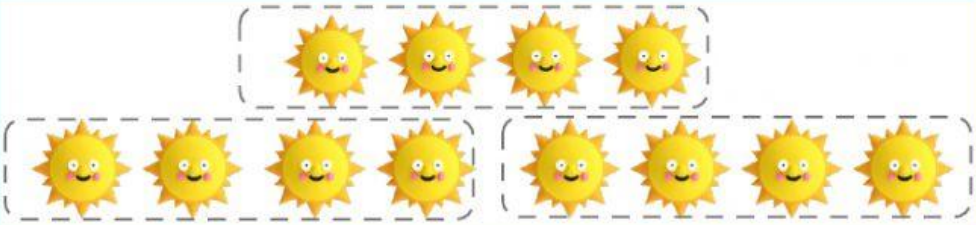	____ X ____ = ____
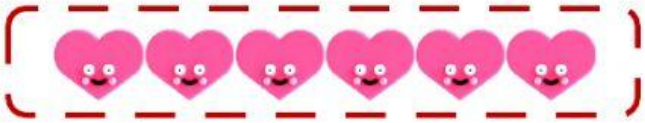	____ X ____ = ____
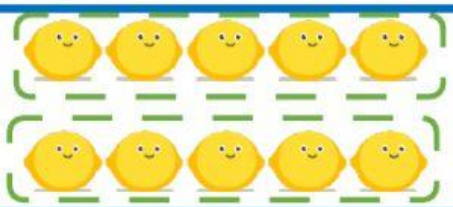	____ X ____ = ____
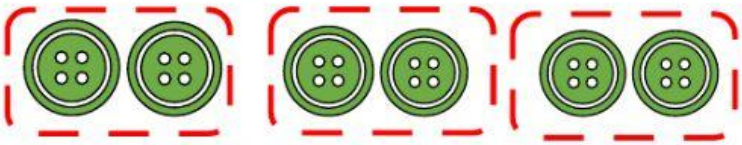	____ X ____ = ____
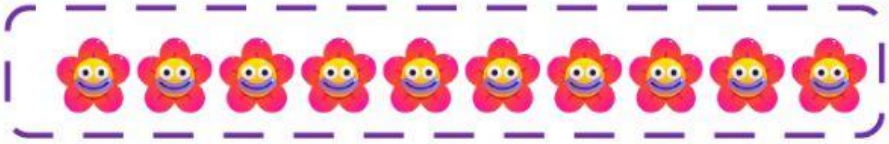	____ X ____ = ____

LIVEWORKSHEETS