Brown Bear Graphing

10						
9						
8						
7						
6						
5						
4						
3						
2						
1						
	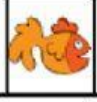	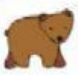	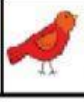	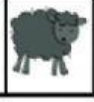	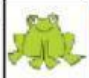	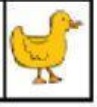

Which animal has the most?

Which animal has the least?

Which animal is there 5 times?

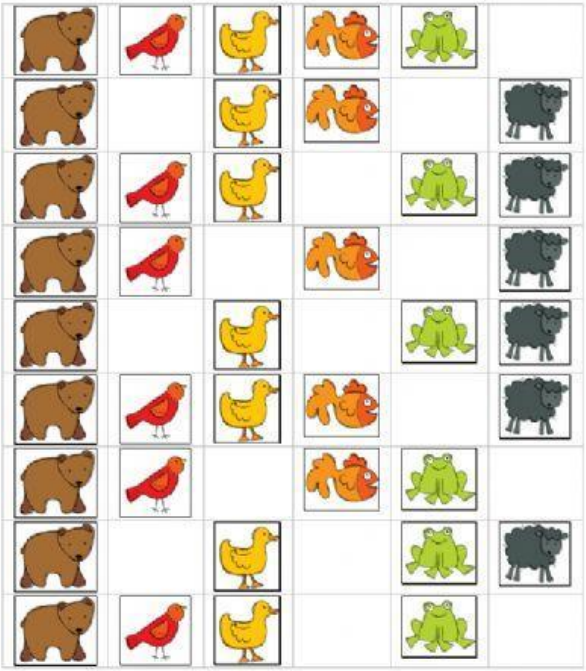

LIVEWORKSHEETS