Mathematics

Subtraction

Solve to find the difference.

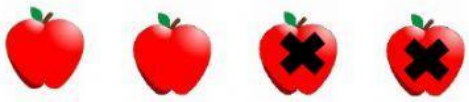

4 - 2 = _____

4

2

3

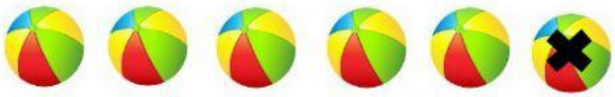

6 - 1 = _____

4

2

5

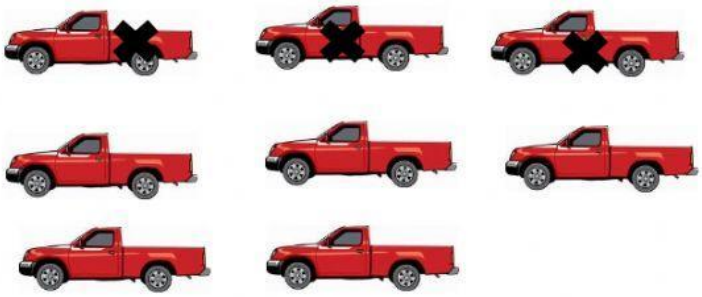

8 - 3 = _____

5

6

4

LIVEWORKSHEETS

LIVEWORKSHEETS