MATHEMATICS WORKSHEET: COUNTING COINS

How to do: Count on and on to find the total amount of the coins.

Count all the coins and write the total in the box.

a)	5 cents, 1 cent, 1 cent, 1 cent, 1 cent		cents
b)	5 cents, 5 cents, 5 cents, 1 cent, 1 cent, 1 cent		cents
c)	10 cents, 5 cents, 5 cents, 1 cent, 1 cent, 1 cent		cents
d)	10 cents, 5 cents, 5 cents, 5 cents, 5 cents		cents
e)	10 cents, 10 cents, 10 cents, 5 cents, 1 cent		cents
f)	5 cents, 5 cents, 5 cents, 5 cents, 5 cents		cents
g)	10 cents, 10 cents, 10 cents, 10 cents, 10 cents		cents

Tick (√) some coins to show the amount of money. ***(Some are extras)***.

38 cents	71 cents
10 cents, 10 cents, 50 cents, 5 cents, 1 cent, 1 cent, 10 cents, 1 cent	50 cents, 5 cents, 10 cents, 1 cent, 10 cents

LIVEWORKSHEETS