Money

Q.1:- Choose the correct coin for the total.

5c + 4c+ 1c	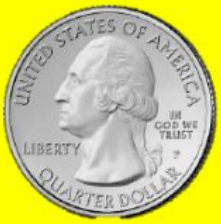
1c+1c+1c+1c+1c+1c+1c+1c+1c+1c +1c+1c+1c+1c+1c+1c+1c+1c+1c+1c 1c+1c+1c+1c+1c	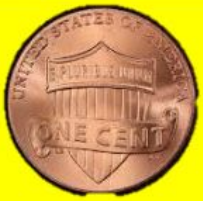
1c	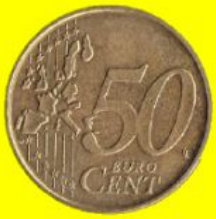
10c+10c+10c+10c+10c	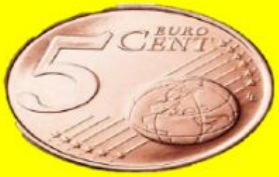
1c+1c+1c+1c+1c	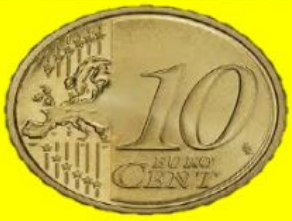

LIVEWORKSHEETS

LIVEWORKSHEETS