Cambridge Primary Mathematics 1

TIMES

Name: _____ **Date:** _____ **Class:** _____

Part 1.

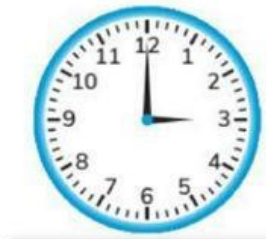

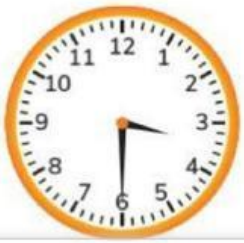

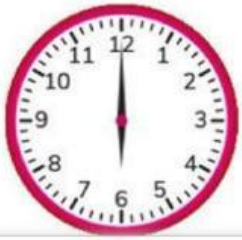

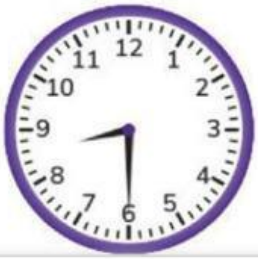

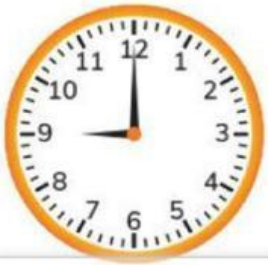

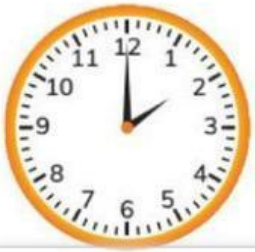

Write the times these clocks show.

half past	o'clock

Part 2.

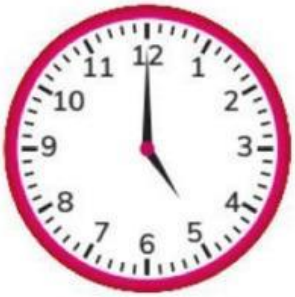

Draw a ring around the correct time.

4 o'clock 5 o'clock 6 o'clock

LIVEWORKSHEETS

Part 2. Write the correct day in each empty space.

Monday	**Tuesday**	**Wednesday**	**Thursday**	**Friday**	**Saturday**	**Sunday**

1.

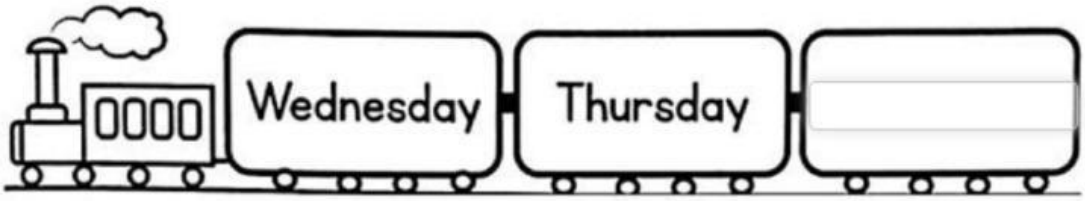

2.

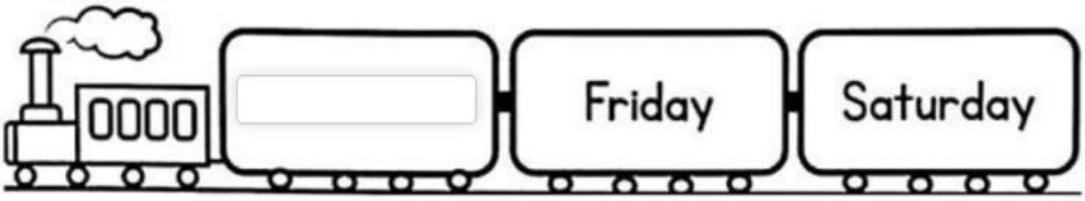

3.

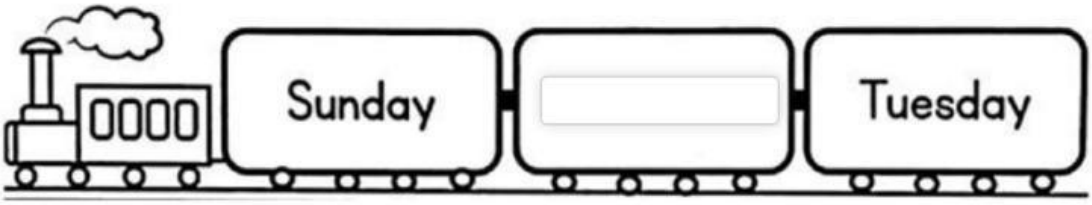

4.

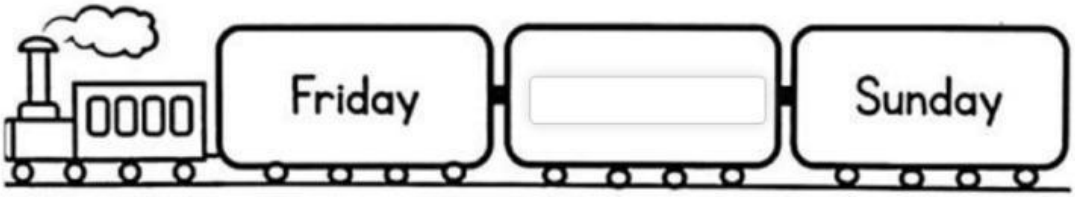

5.

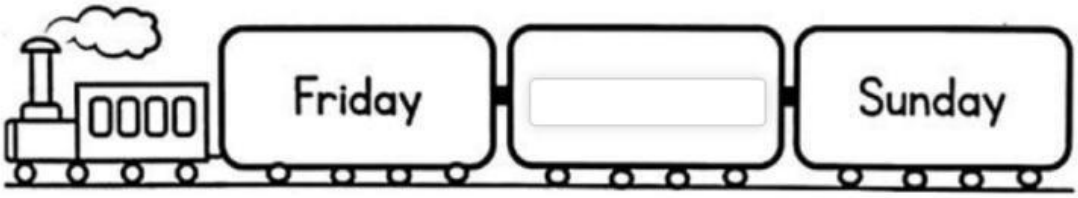

6.

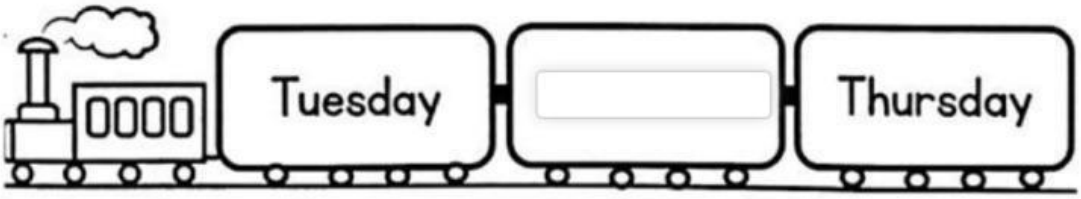

7.

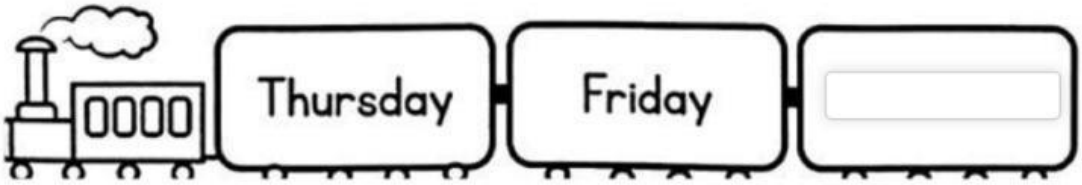

LIVEWORKSHEETS