LOS POLÍGONOS

1.

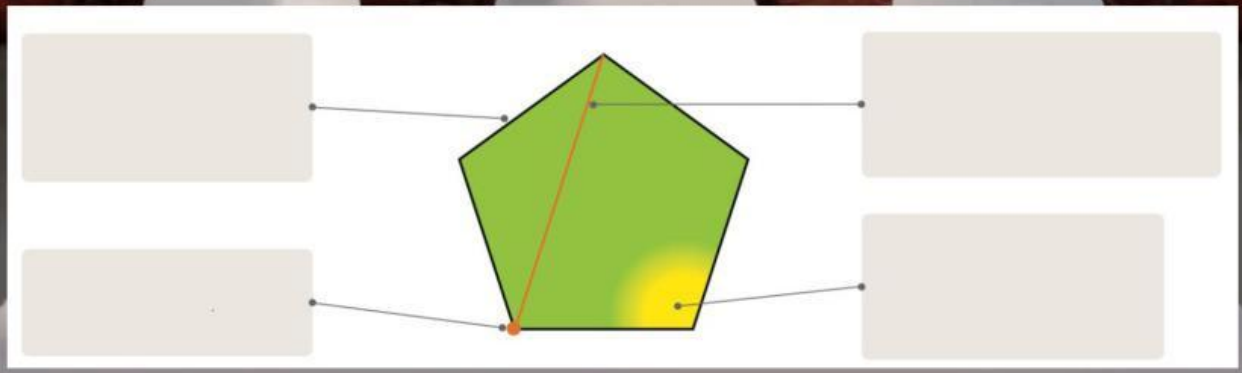

Coloca correctamente los nombres.

LADO | VÉRTICE | DIAGONAL | ÁNGULO

2. Escribe el nombre de cada polígono atendiendo al número de lados.

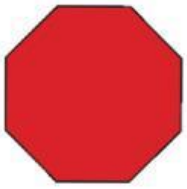	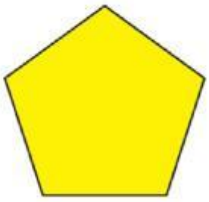	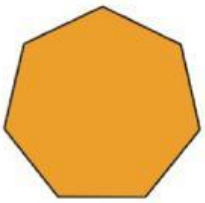	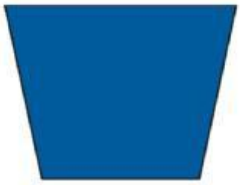
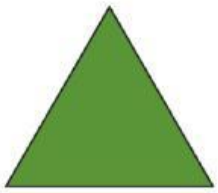	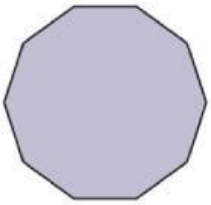	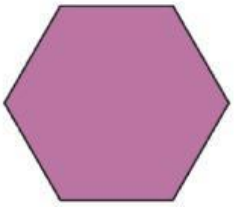	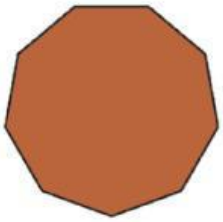

LIVEWORKSHEETS

3.

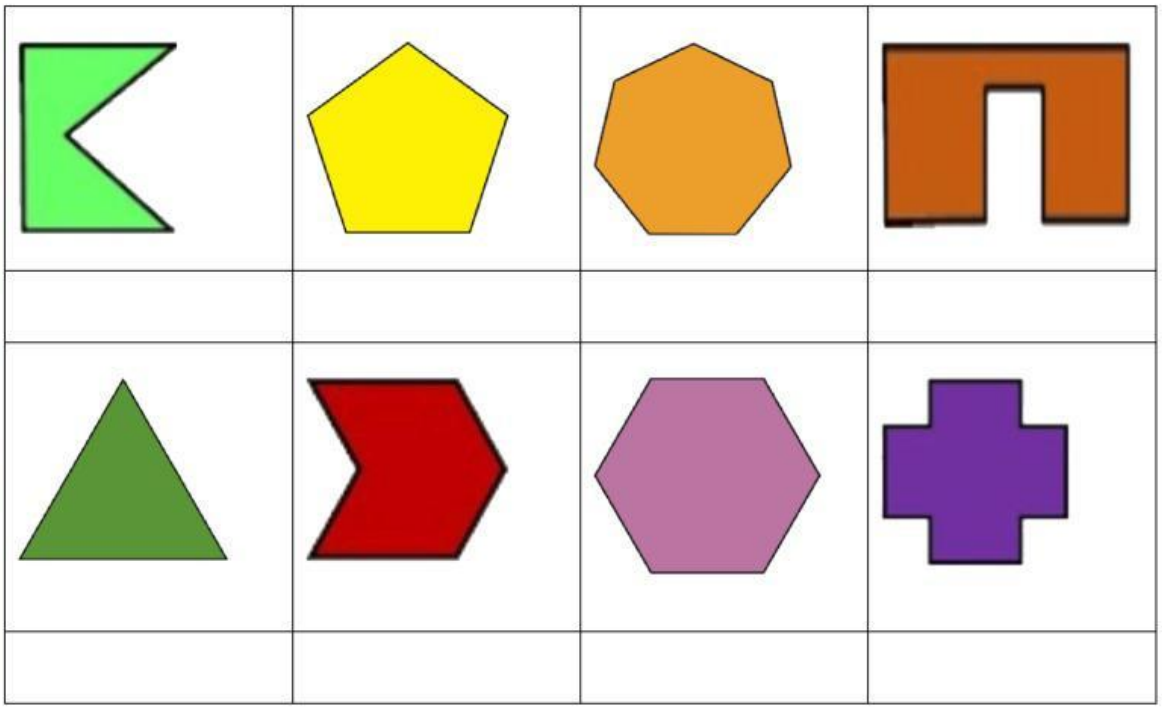

Determina si los siguientes polígonos son regulares o irregulares.

4.

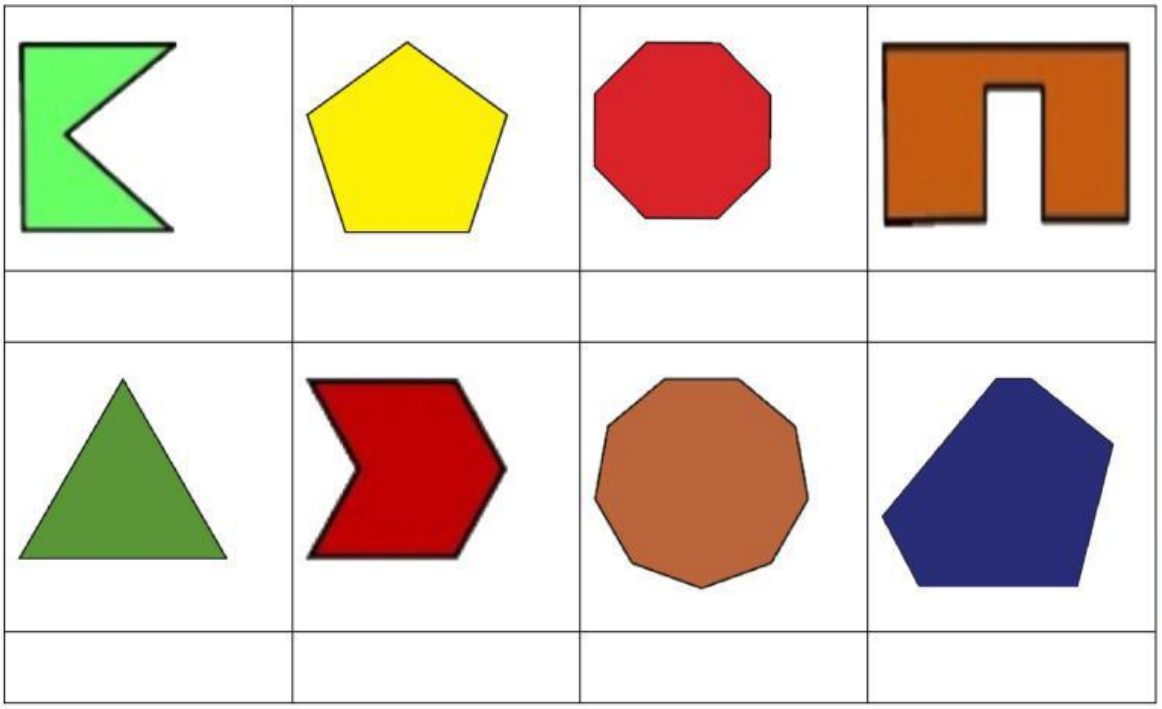

Determina si los siguientes polígonos son cóncavos o convexos.

LIVEWORKSHEETS