# LKPD

## Panca Indera Manusia

Nama:

Kelas:

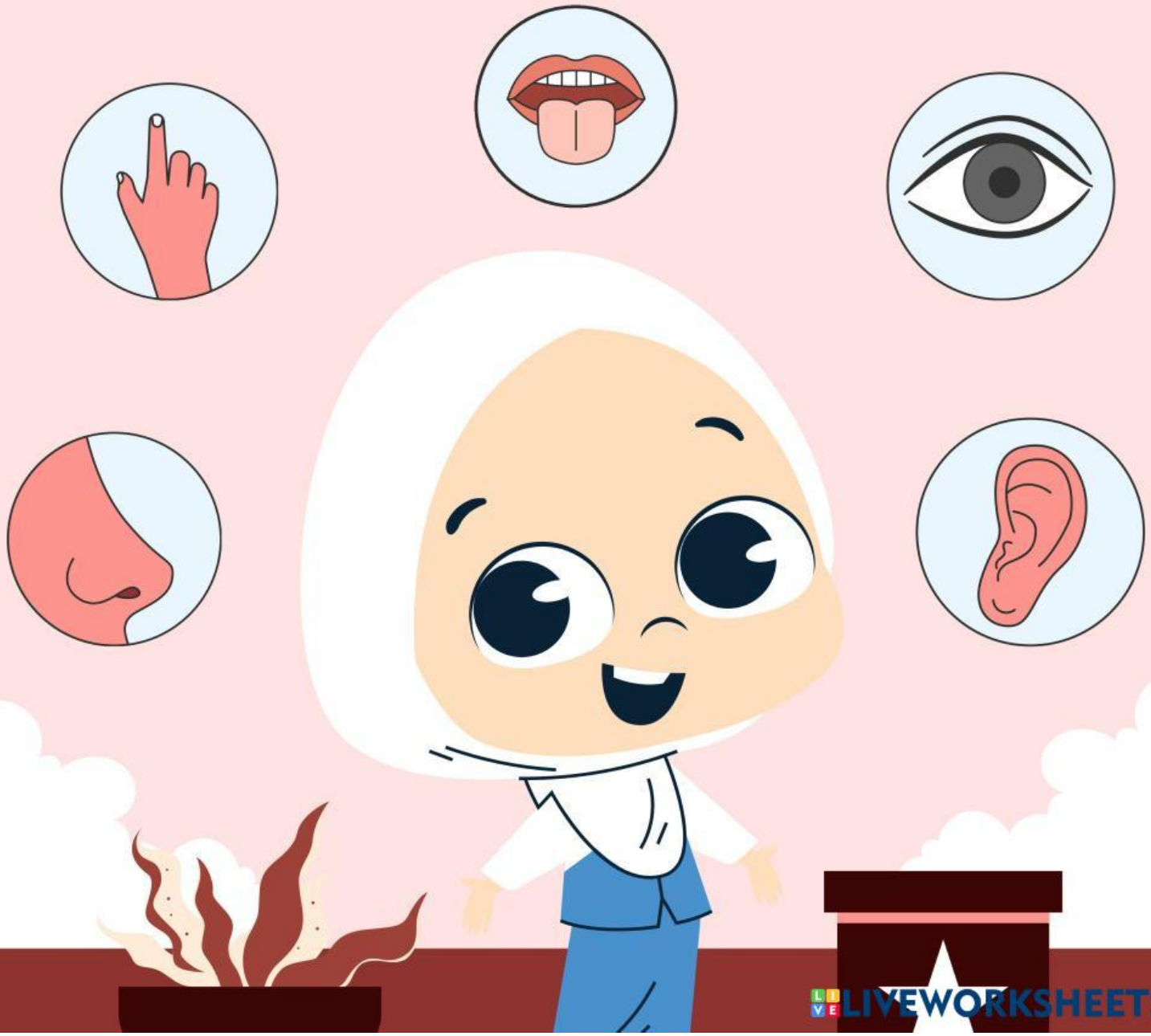

LIVEWORKSHEETS

# FUNGSI PANCA INDRA

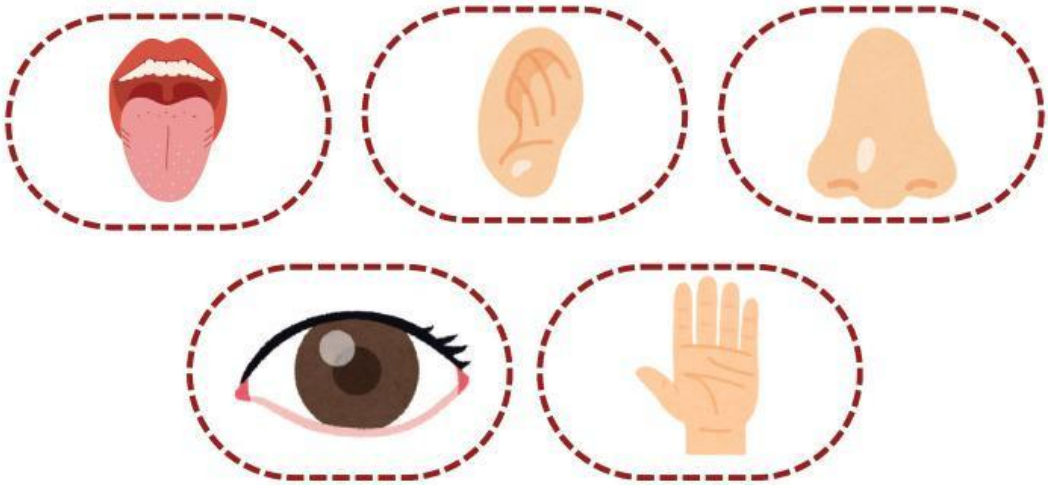

Letakkan gambar di bawah sesuai dengan fungsi panca indranya!

PENCIUMAN

PERABA

PENDENGARAN

PENGLIHATAN

PENGECAP

LIVEWORKSHEETS

Nama : Kelas :

# MENGETAHUI FUNGSI PANCA INDRA

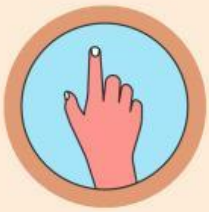

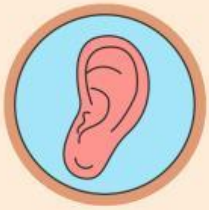

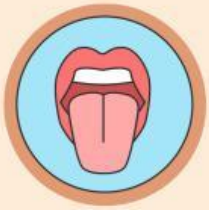

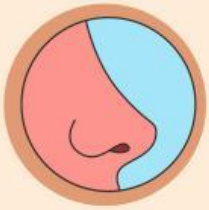

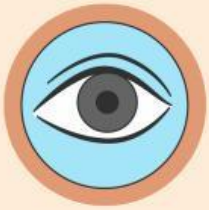

Tarik garis dari gambar panca indra ke fungsi yang tepat!

**Mencium**

**Meraba**

**Melihat**

**Mendengar**

**Mengecap**

LIVEWORKSHEETS

Tekan tombol “speaker” untuk mendengarkan sebuah instruksi. Kemudian centang gambar organ indra yang sesuai!

1.

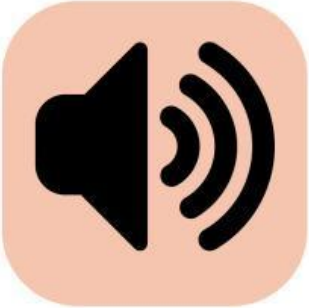

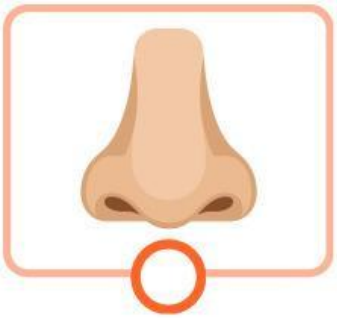

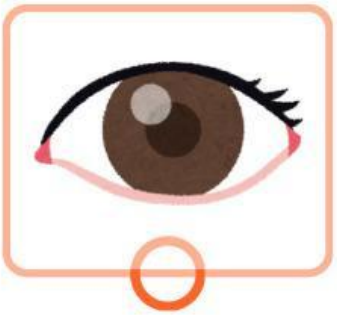

2.

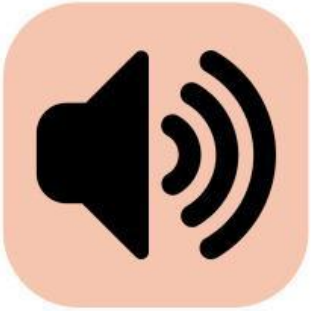

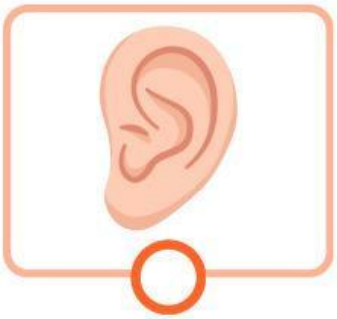

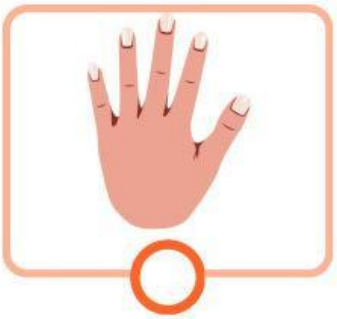

3.

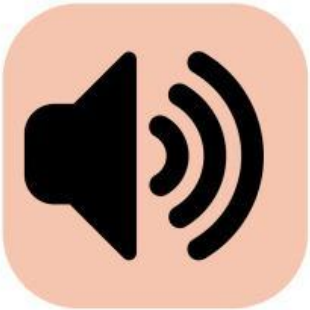

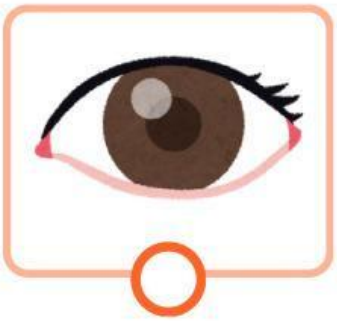

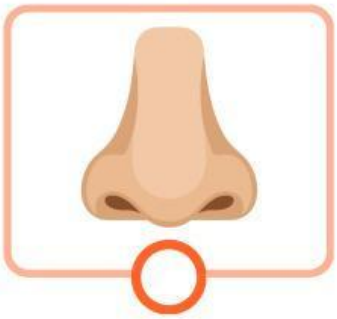

4.

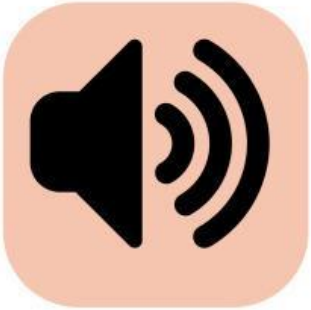

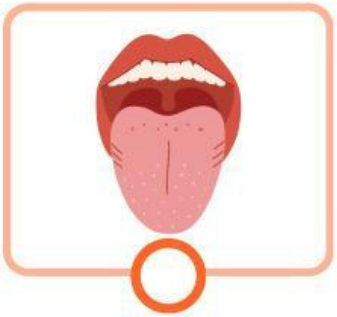

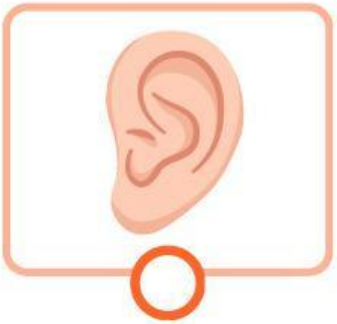

LIVEWORKSHEETS

# Teka-teki Silang

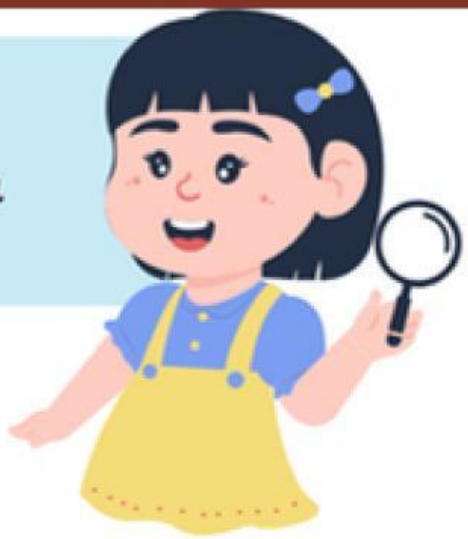

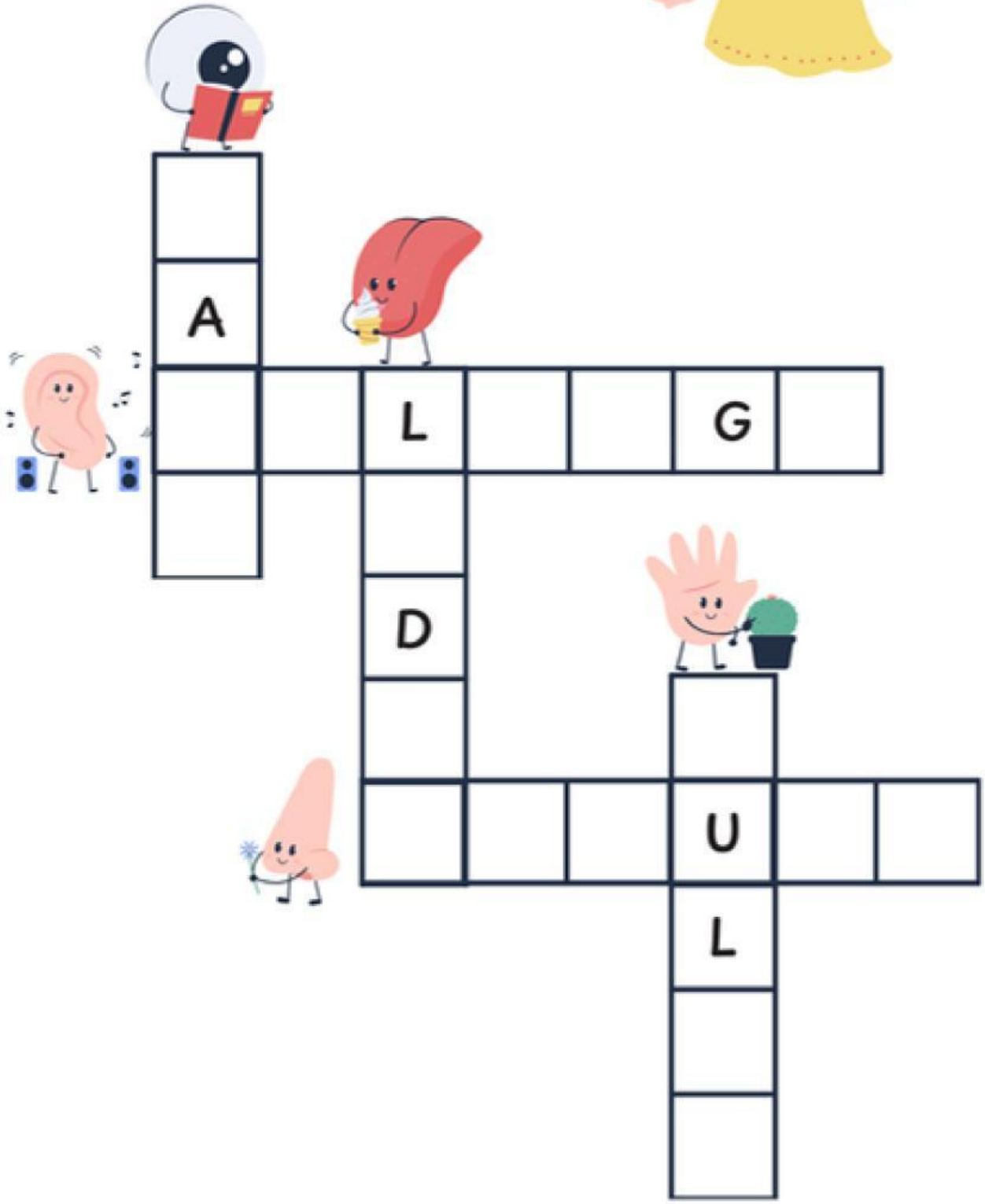

**Tulislah panca indra manusia pada teka-teki silang di bawah ini.**

LIVEWORKSHEETS

# Mengenal Sistem Indera

**Berilah keterangan nama sistem indera di bawah ini beserta fungsinya!**

Nama:

Kelas:

| GAMBAR | NAMA | FUNGSI |
|---|---|---|
| 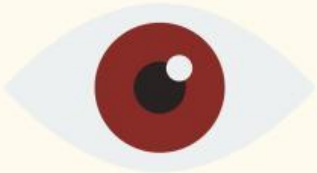 | | |
| 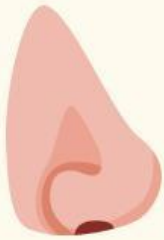 | | |
| 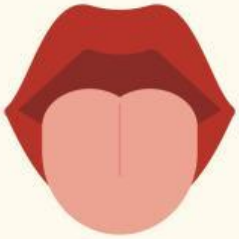 | | |
| 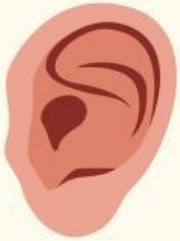 | | |
| 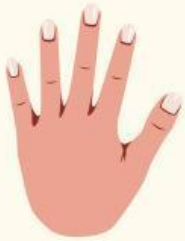 | | |

LIVEWORKSHEETS