FUNMOM 편맘

한 자리 수의 덧셈

월 일 이름

• 그림을 보고 덧셈을 하여 □안에 알맞은 숫자를 쓰세요

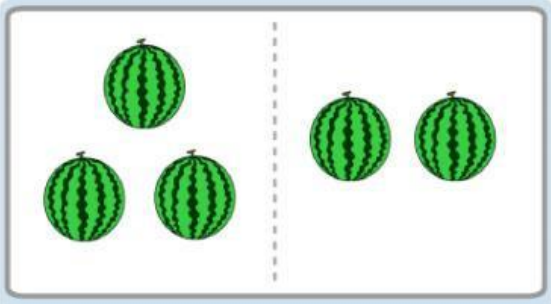

3 + 2 = □

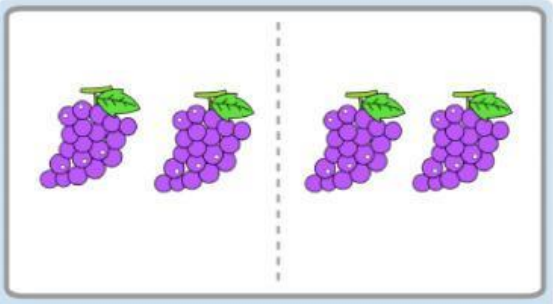

2 + 2 = □

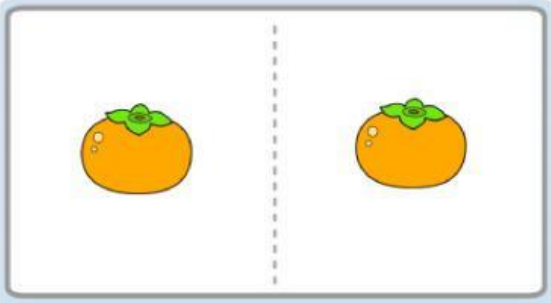

1 + 1 = □

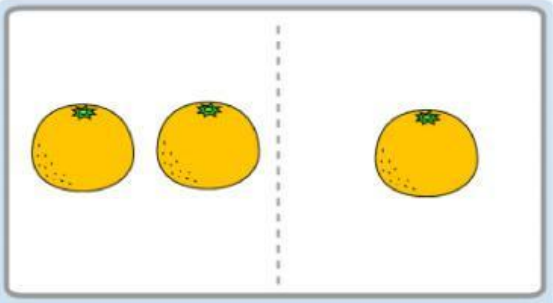

2 + 1 = □

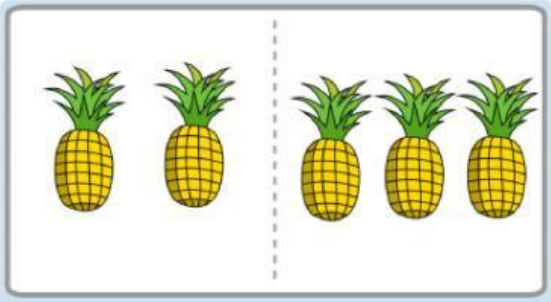

2 + 3 = □

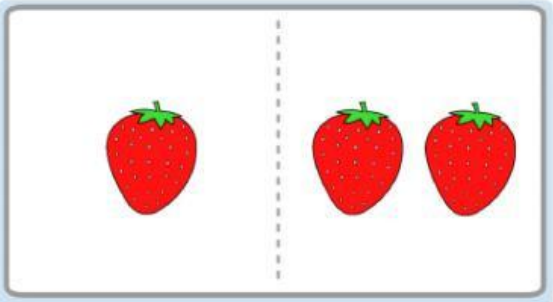

1 + 2 = □

Copyright© 2018. http://funmom.tistory.com/ .All rights reserved by 편맘.

LIVEWORKSHEETS

LIVEWORKSHEETS