MATH 16

A. Count and select the correct answer.

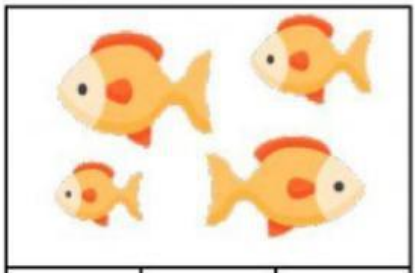

3	4	5

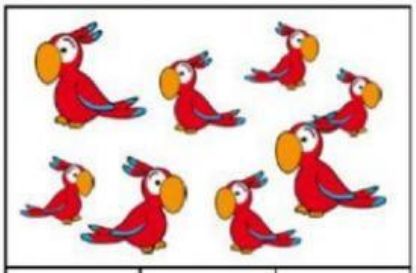

8	9	7

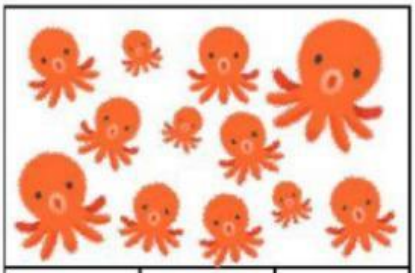

9	12	10

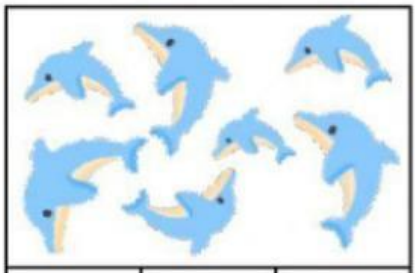

6	5	7

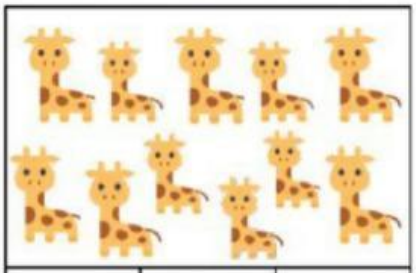

12	11	10

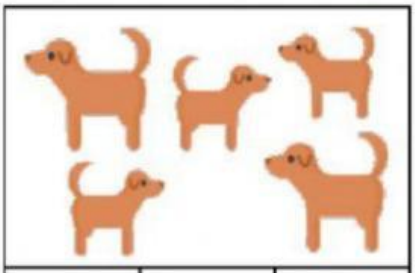

5	6	4

B.

1. Count by 2

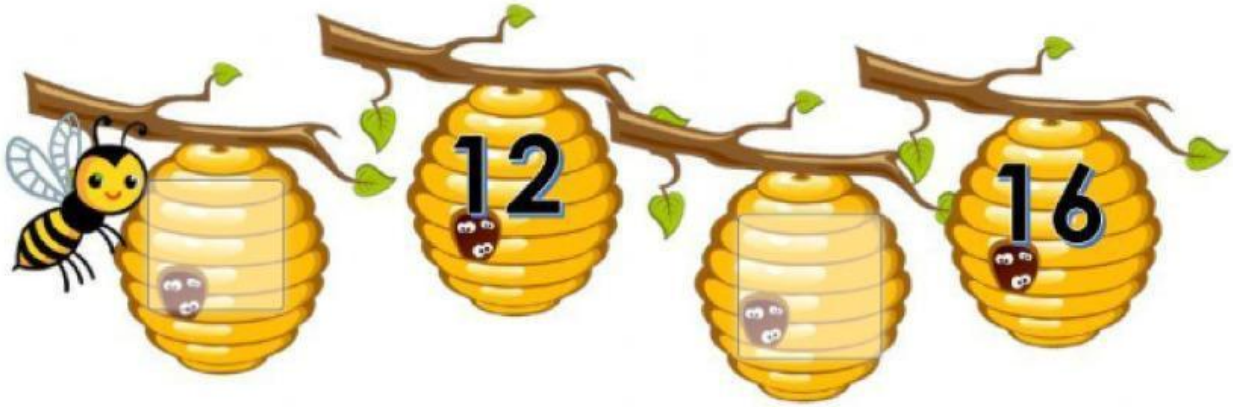

LIVEWORKSHEETS

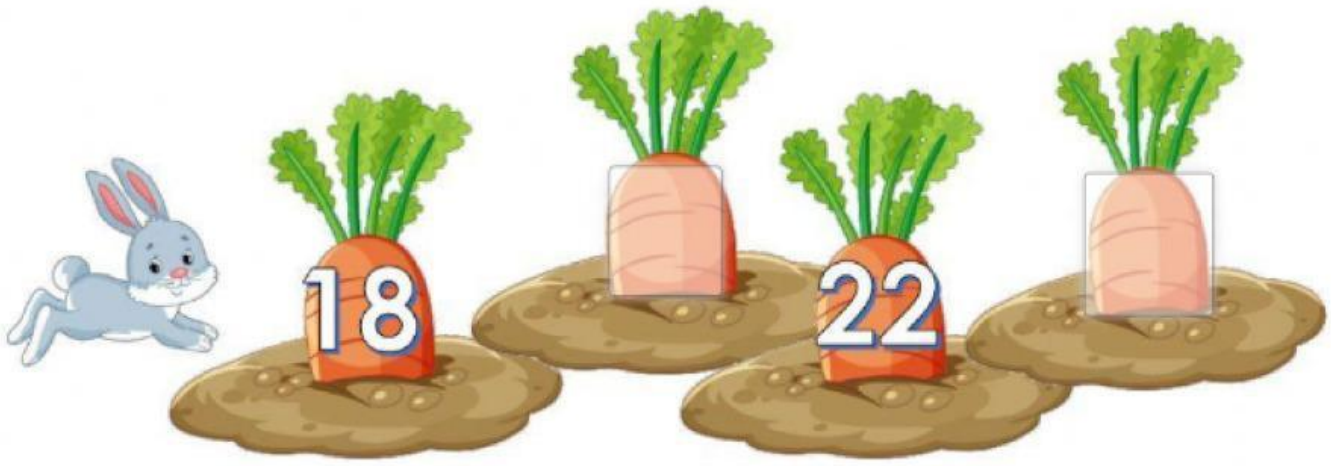

2.

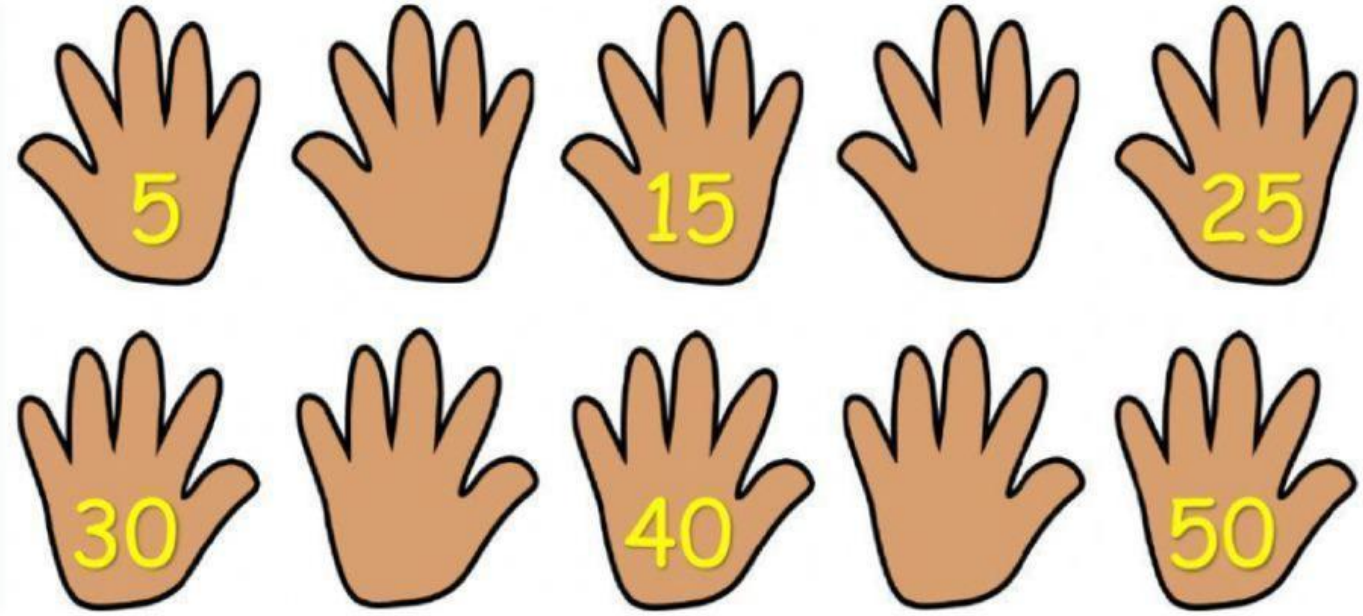

Count by 5

3. Count by 10

1. 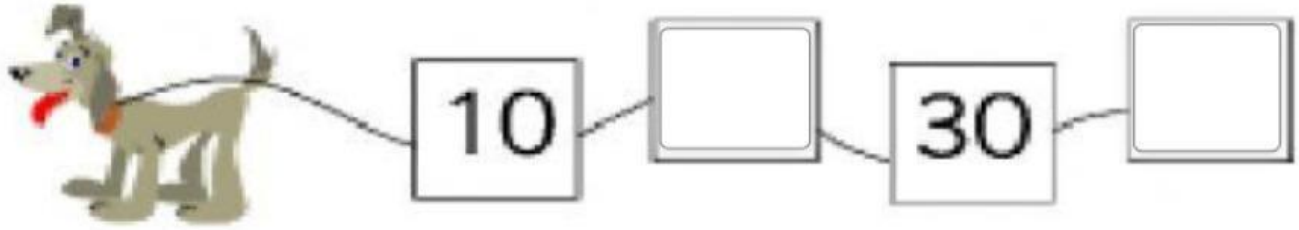

LIVEWORKSHEETS

2. 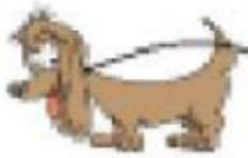

30 ☐ ☐ 60

3. 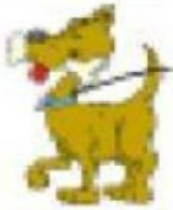

20 ☐ ☐ ☐

C. Odds and evens

Count the objects. Then, circle even or odd.

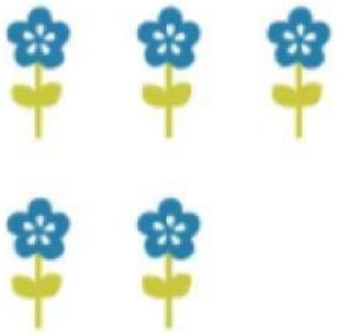 Odd Even	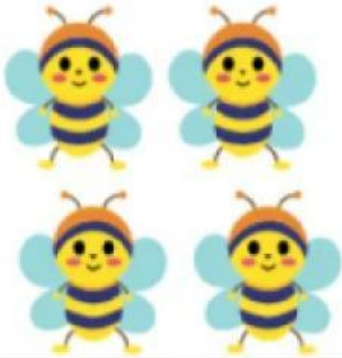 Odd Even
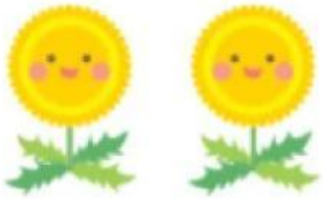 Odd Even	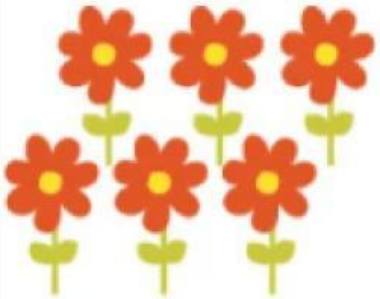 Odd Even

LIVEWORKSHEETS

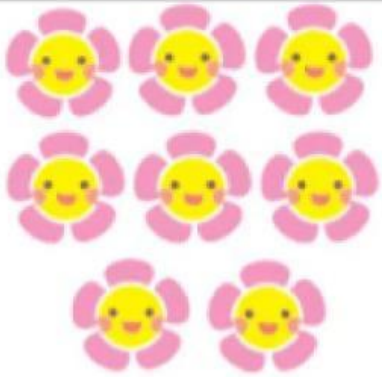 Odd Even	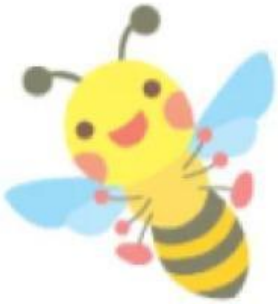 Odd Even

D. The pictograph shows the students favorite foods. Use the graph to answer the questions.

Favorite Food	
Pizza	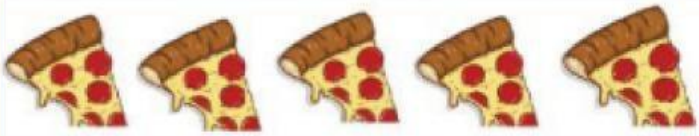
Chicken Nuggets	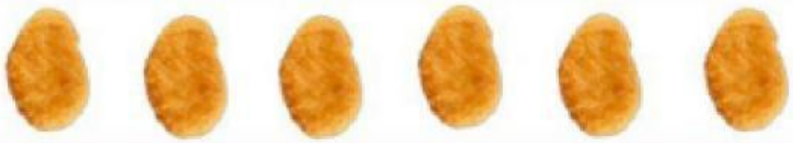
Hamburger	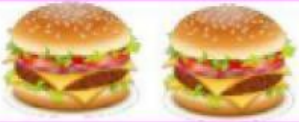
Hot Dog	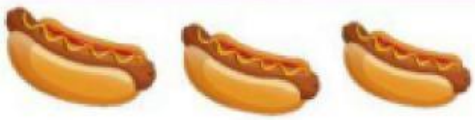

Key	each food item = 1

1. What is the title of the graph? _____

LIVEWORKSHEETS

2. How many students like hot dog? _____

3. How many students like pizza? _____

4. Which food item is the favorite? _____
Món nào được yêu thích nhất?

5. Which food got the least votes? _____
Món nào ít bạn chọn nhất?

6. How many students voted altogether? _____
Tổng cộng có bao nhiêu bạn bình chọn?

LIVEWORKSHEETS