MATHEMATICS 1

LENGTH

Name: _____

I. Write the length in centimeters.

The pencil is _____ cm long.

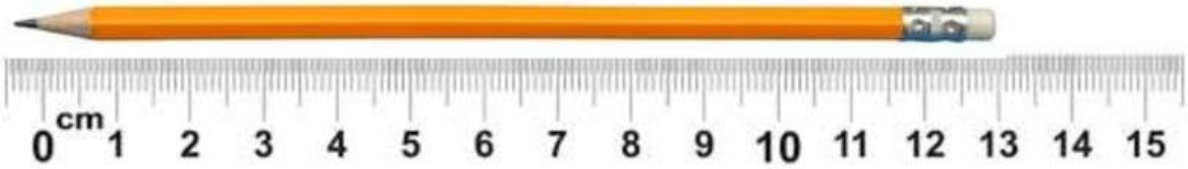

The pencil is _____ cm long.

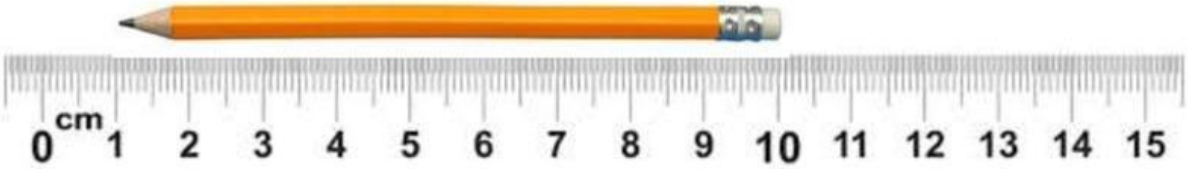

The pencil is _____ cm long.

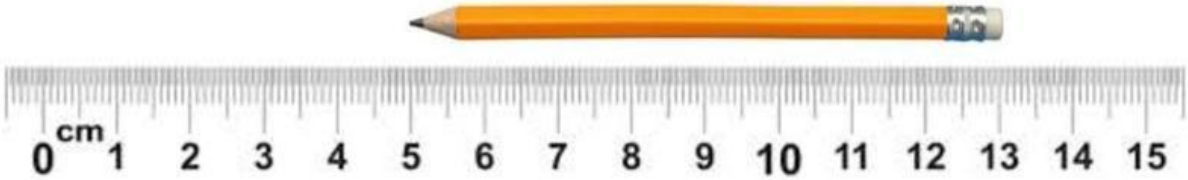

The pencil is _____ cm long.

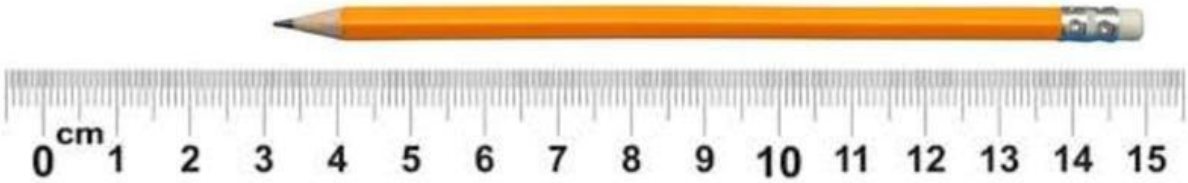

LIVEWORKSHEETS

The spoon is _____ cm long.

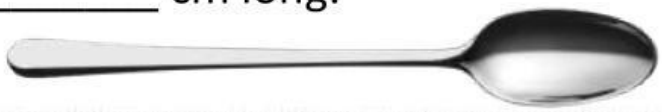

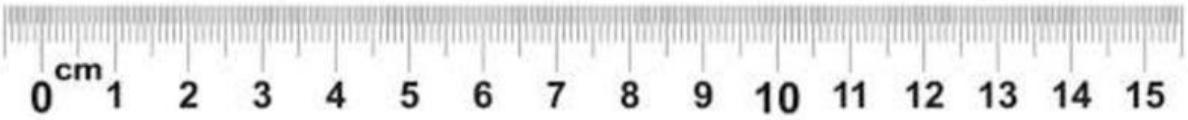

The remote is _____ cm long.

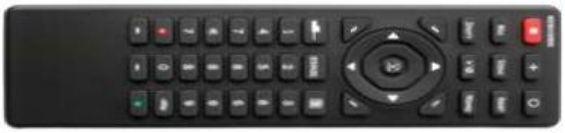

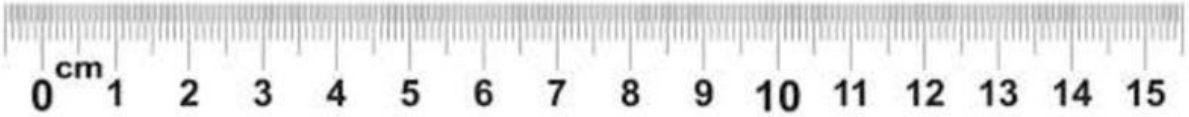

The marker is _____ cm long.

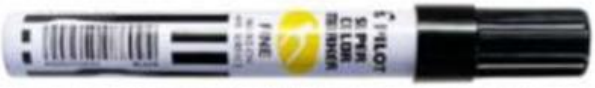

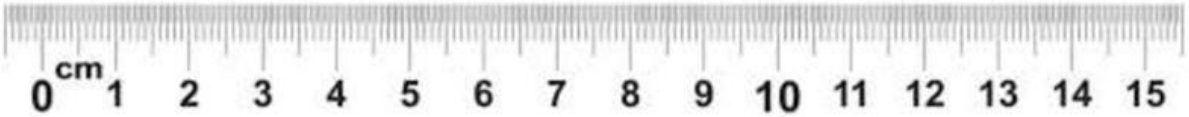

The lego is _____ cm long.

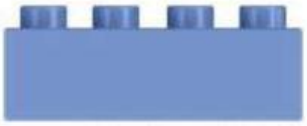

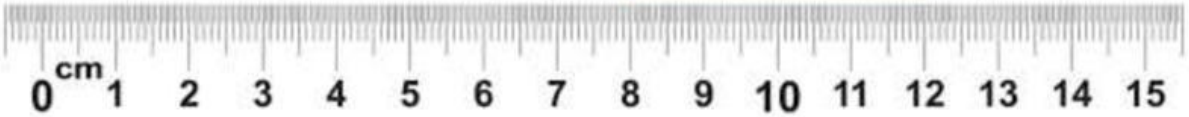

The five pesos is _____ cm long.

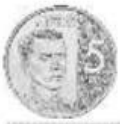

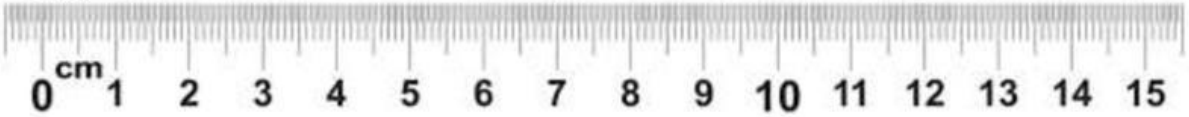

LIVEWORKSHEETS