Name:_____

Addition

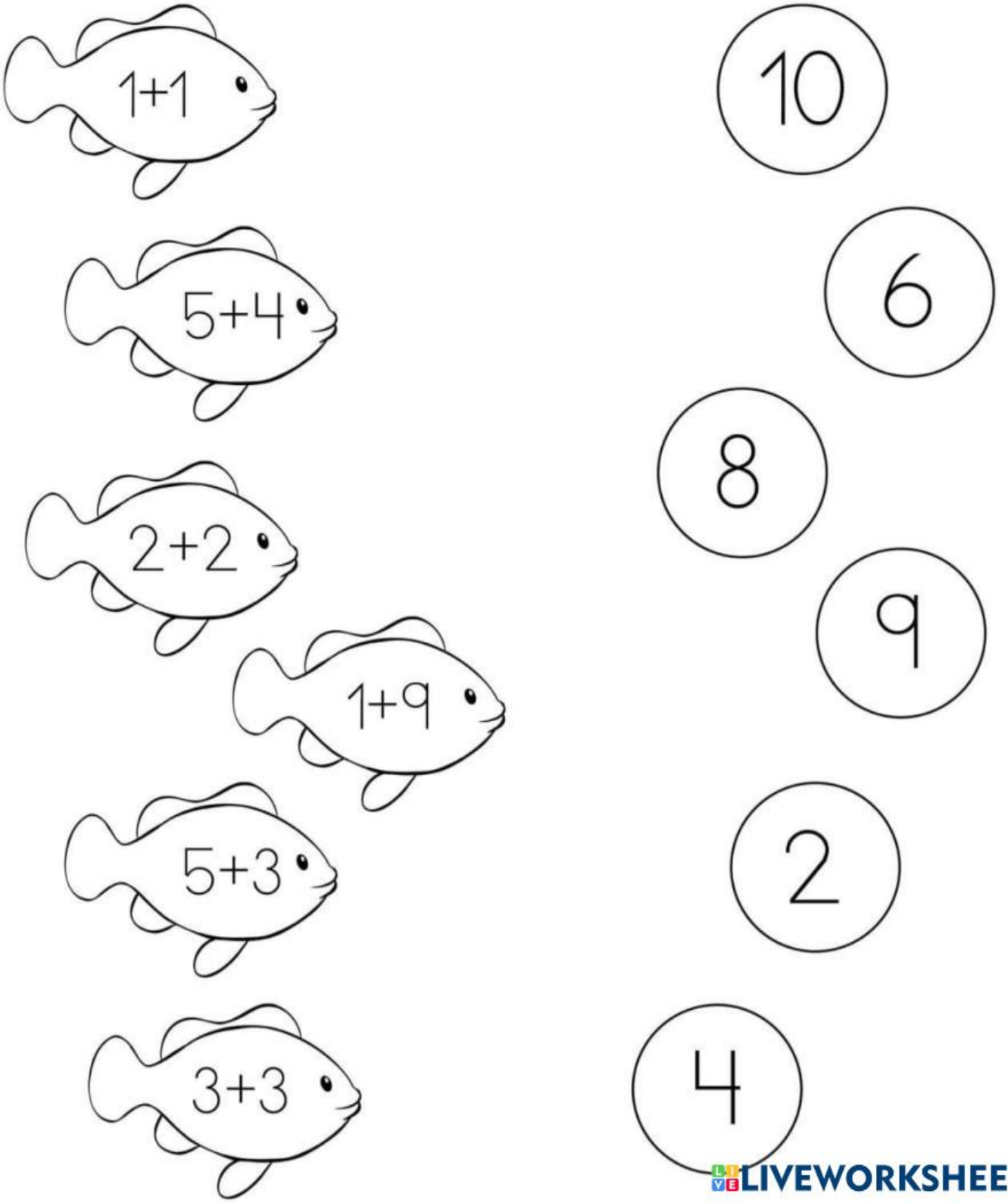

Draw a line to match each addition fact to the correct answer.

LIVEWORKSHEETS