Name : _____ No. _____ Class: _____

SSS,SAS,ASA and AAS Congruence Triangle Worksheet

Instruction : Look at the figure below and identify what's the relation of two triangle to conclude that the triangles are congruent.

1. _____

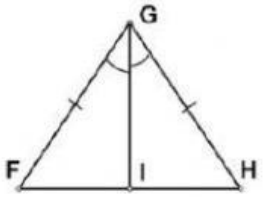

2. _____

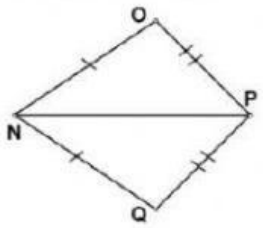

3. _____

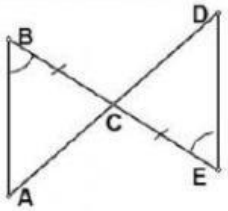

4. _____

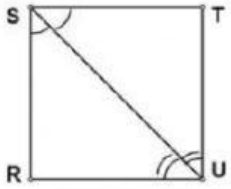

5. _____

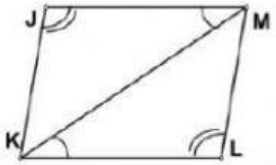

6. _____

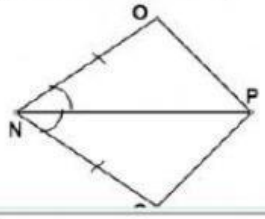

7. _____

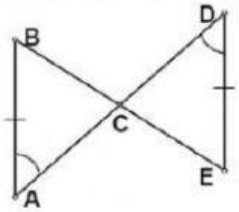

8. _____

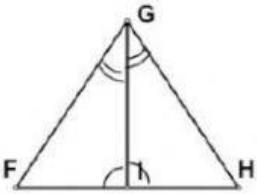

9. _____

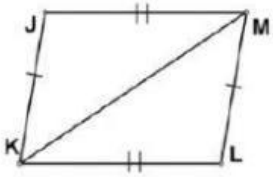

10. _____

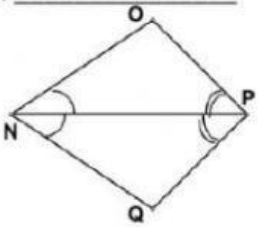

11. _____

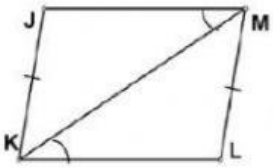

12. _____

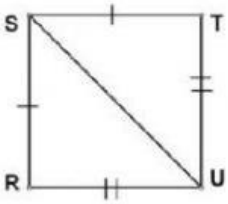

LIVEWORKSHEETS

13. _____ 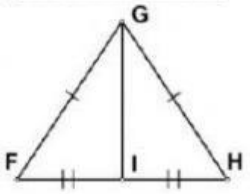	14. _____ 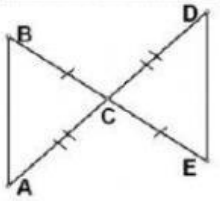	15. _____ 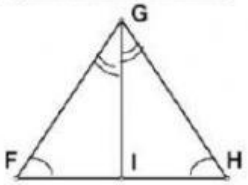
16. _____ 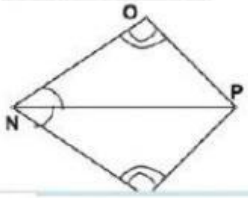	17. _____ 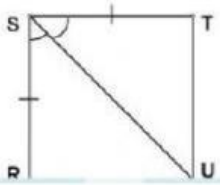	18. _____ 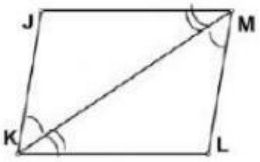

LIVEWORKSHEETS