EMIRATES PRIVATE SCHOOL
ACADEMIC YEAR 2025 – 2026
MATHS WORKSHEET

Name:	**KG 2 – Section: A / B / C / D / E / F** (Circle the section)
Date:	

Classwork: Find the sum using the number line.

5 + 3 = ☐	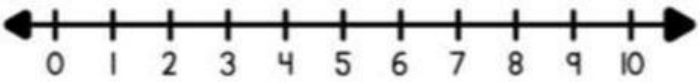
1 + 2 = ☐	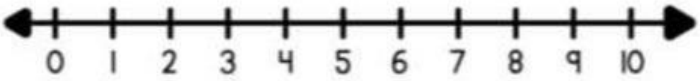
7 + 1 = ☐	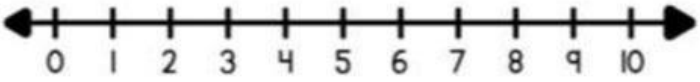
4 + 4 = ☐	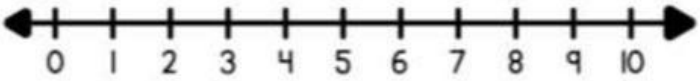
6 + 2 = ☐	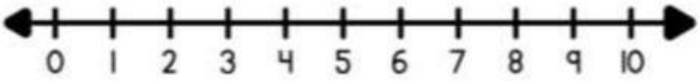
3 + 7 = ☐	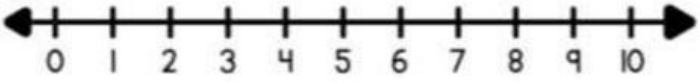

LIVEWORKSHEETS

EMIRATES PRIVATE SCHOOL
ACADEMIC YEAR 2025 – 2026
MATHS WORKSHEET

Name:	**KG 2 – Section: A / B / C / D / E / F** (Circle the section)
Date:	

Homework: Find the sum using the number line.

7 + 2 = ☐	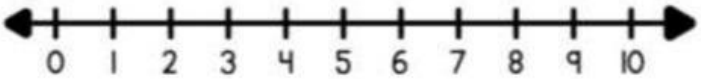
1 + 3 = ☐	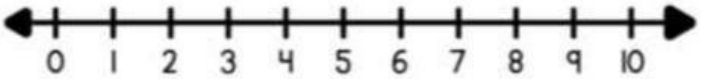
6 + 2 = ☐	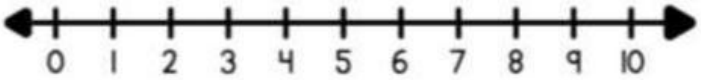
2 + 4 = ☐	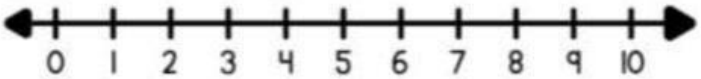
8 + 2 = ☐	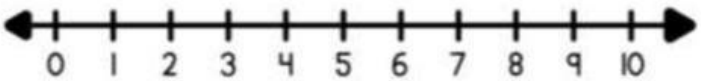
5 + 4 = ☐	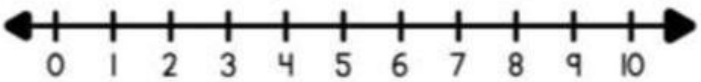

LIVEWORKSHEETS