How many red hearts can you count??

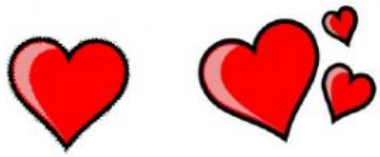	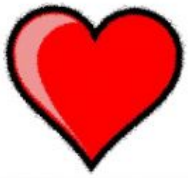
6 4 3	2 1 5
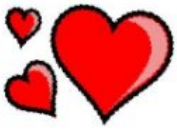	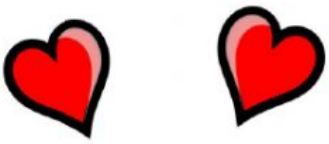
3 2 0	7 2 3
	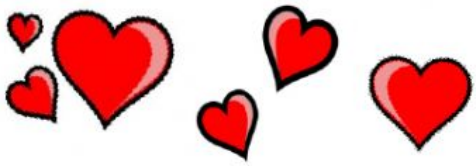
0 7 2	6 1 4

LIVEWORKSHEETS