3.

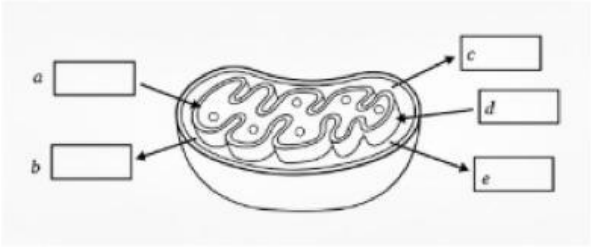

Label the diagram

Needed	Released
a.	b.
d.	c.
	e.

4.

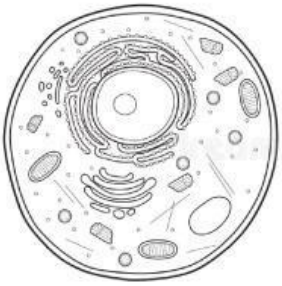

Label 3 organelles they have IN COMMON.

_____ cell

5.

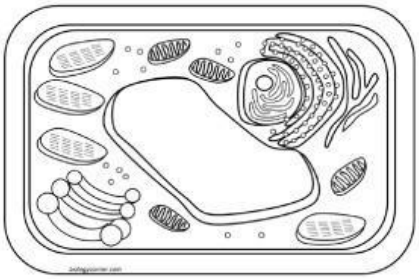

Label 3 organelles that are DIFFERENT.

_____ cell

Activity 3: Law of Conservation

1. Fill in the form of ENERGY.
Photosynthesis

[ ] Energy >> [ ] Energy

2. Fill in the form of ENERGY.
Cellular respiration

[ ] Energy >> [ ] Energy

3.

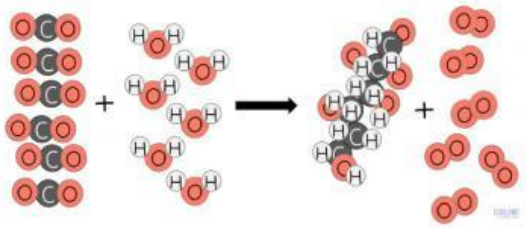

Fill in the form of MATTER
Photosynthesis

_____ + _____ >> _____ + _____

110 grams into _____

4.

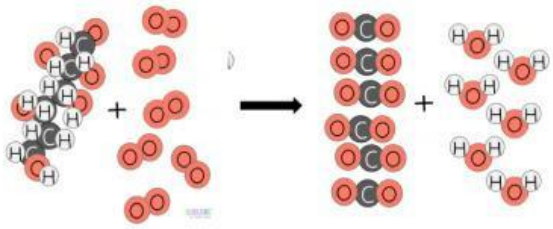

Fill in the form of MATTER
Cellular Respiration

_____ + _____ >> _____ + _____

_____ into 110 grams

5. Matter/ Energy cannot be _____ or _____ only _____.

LIVEWORKSHEETS