Name _____ Date: _____ Class: _____

Perpendicular, Intersecting and Parallel Lines

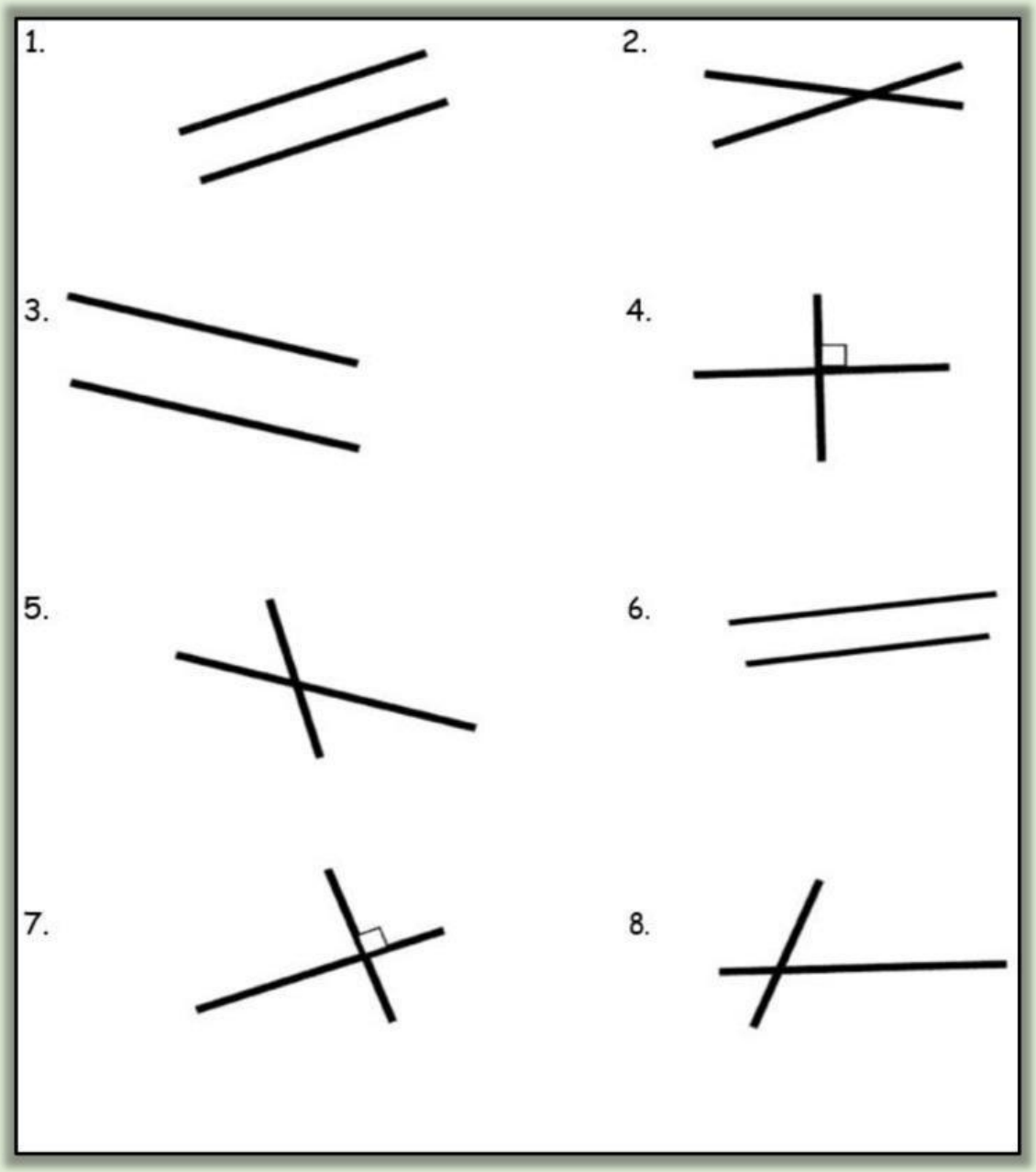

Look at each diagram below. Choose either perpendicular, intersecting or parallel from the drop-down menus.

LIVEWORKSHEETS