Campbell Academy Foundation Inc.

Lower Calajoan, Minglanilla Cebu

K2 Science Practice Activity in Lesson 8

Prepared by Ms. Jovy

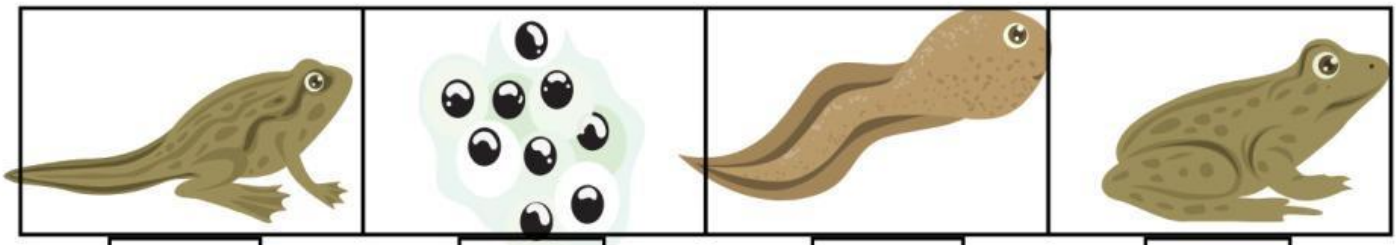

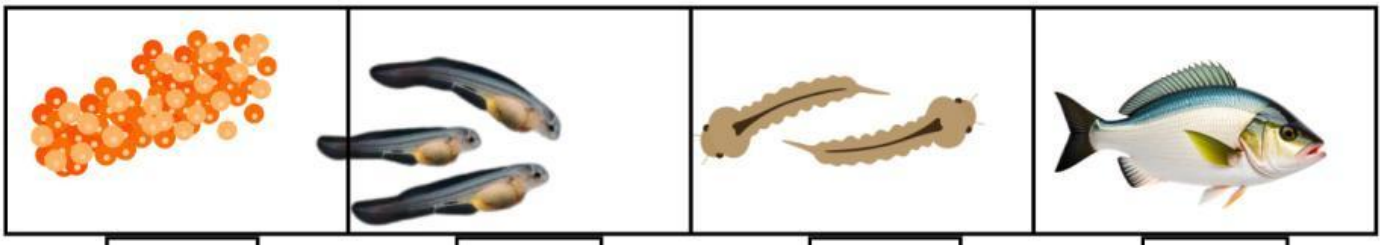

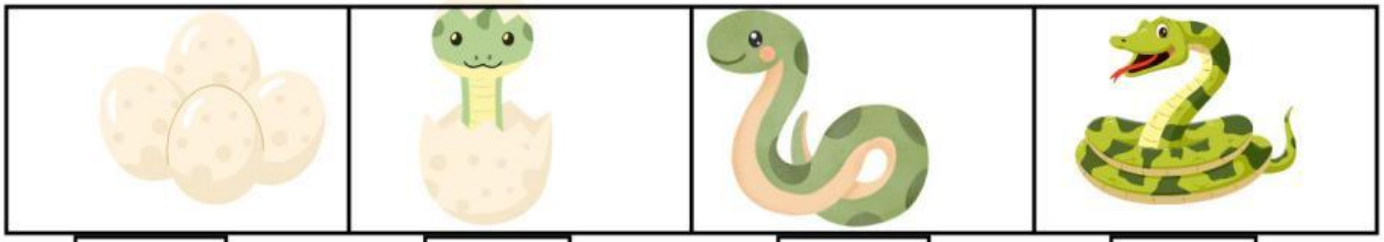

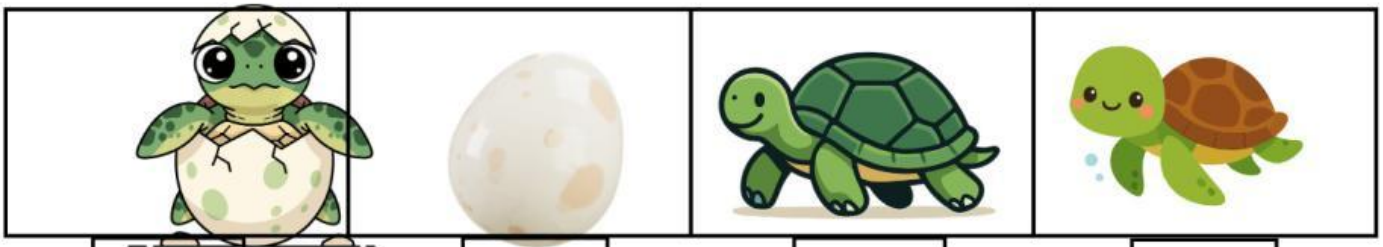

Directions: Type the number **1, 2, 3,** or **4** in the box below the picture to show how animals grow and change. Start with **1** for the first stage and end with **4** for the last stage.

LIVEWORKSHEETS