AYO BERHITUNG

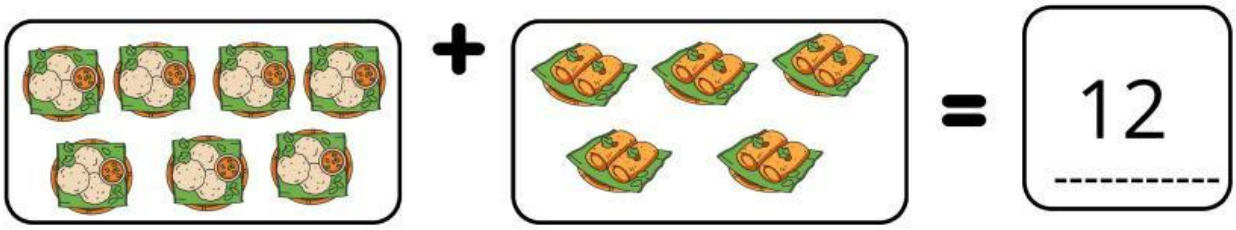

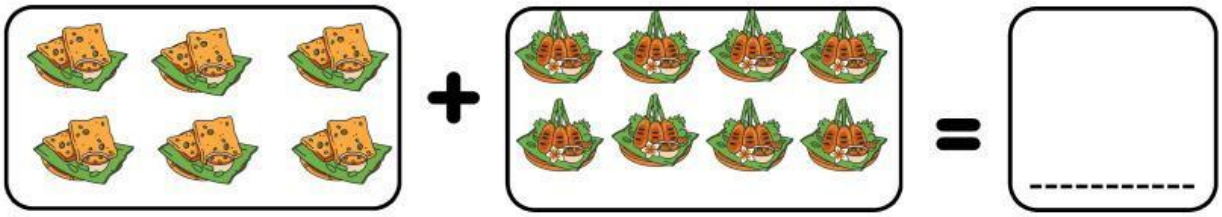

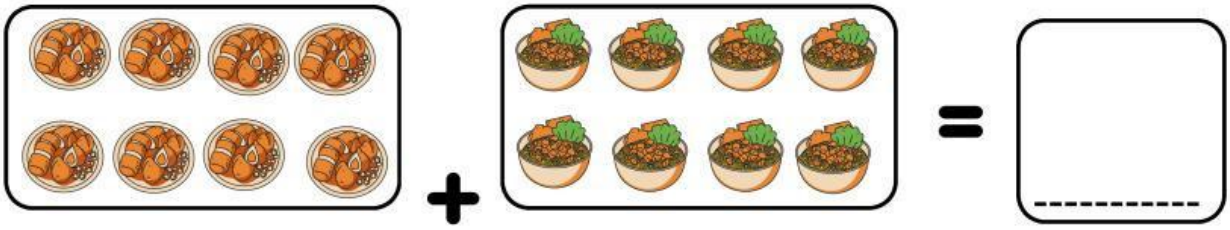

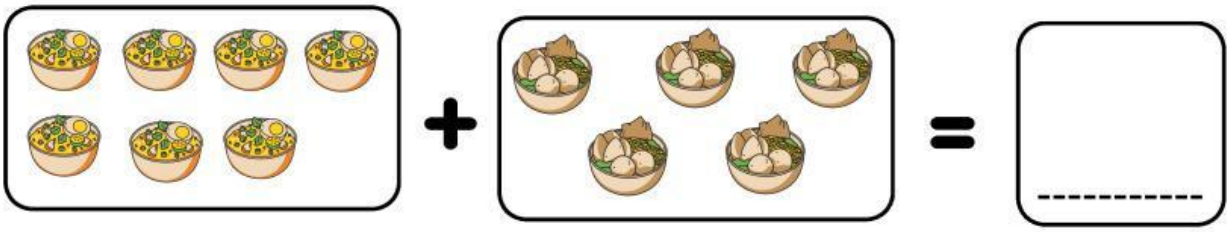

Hitunglah hasil dari operasi penjumlahan dan isikan di kotak yang disediakan!

LIVEWORKSHEETS

Mengenal Bangun Ruang

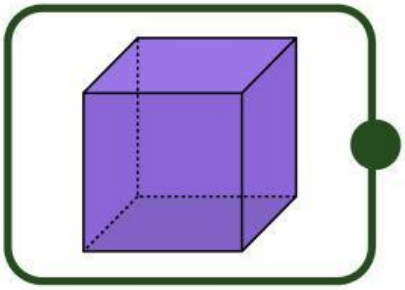

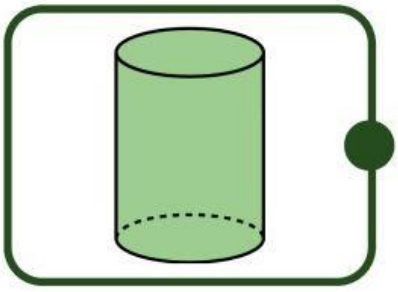

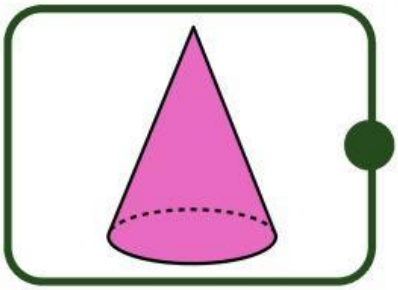

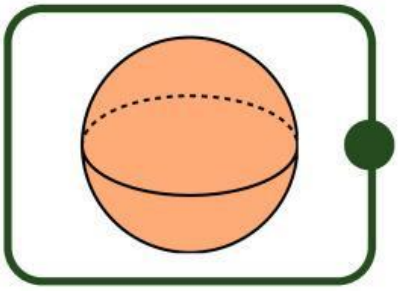

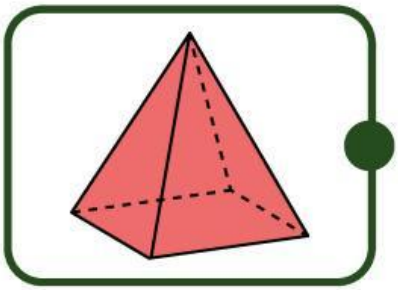

Hubungkan gambar dengan nama yang sesuai!

TABUNG

BOLA

KUBUS

LIMAS

KERUCUT

LIVEWORKSHEETS

HITUNGLAH!

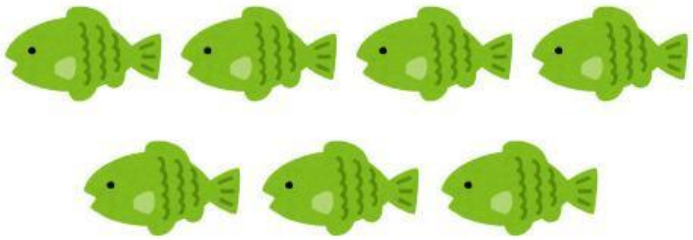

Berapa banyak hewan di dalam kotak ini?
Lingkarilah jumlah yang benar!

6 7 8
9 10

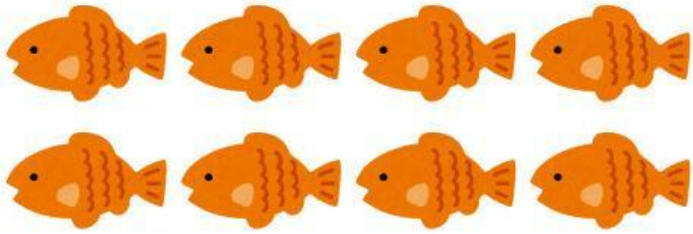

6 7 8
9 10

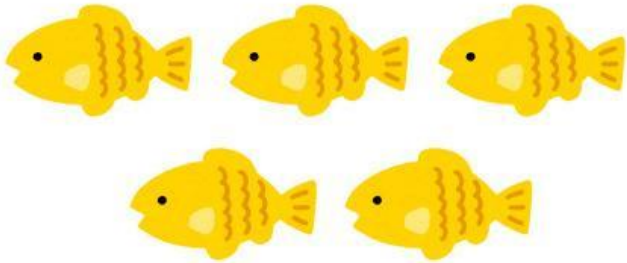

6 7 8
9 10

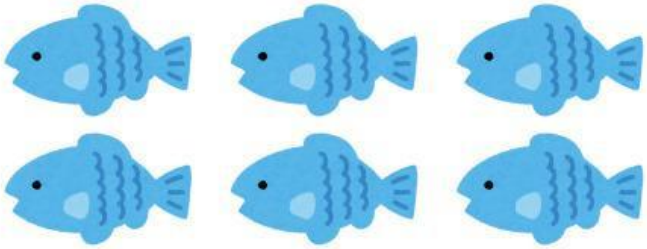

6 7 8
9 10

LIVEWORKSHEETS

ANGKA HILANG

Isi bagian yang kosong sesuai dengan urutan angka!

- 6 7 8
- _ 4 5
- 7 8 _
- 1 _ 3

LIVEWORKSHEETS

Penjumlahan dengan Kode

Tulis hasil penjumlahan lingkaran berwarna sesuai dengan kode angka berikut ini!

1 2 3 4 5

● + ● = 3

● + ● = ☐

● + ● = ☐

LIVEWORKSHEETS