ESCRIBE EL RESULTADO DE CADA SUMA

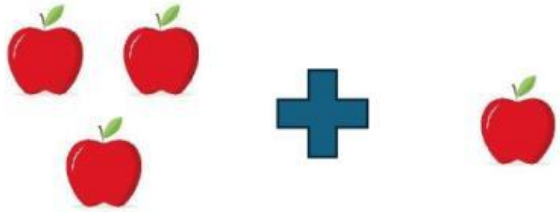	
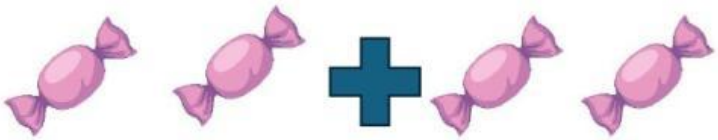	
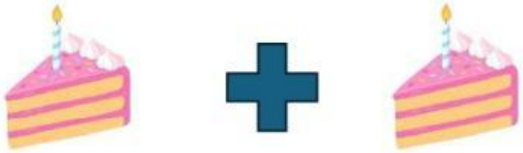	
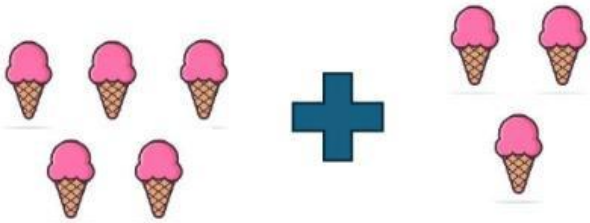	
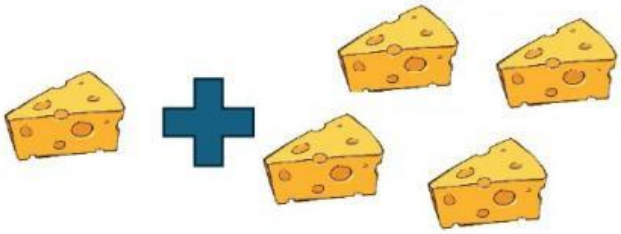	
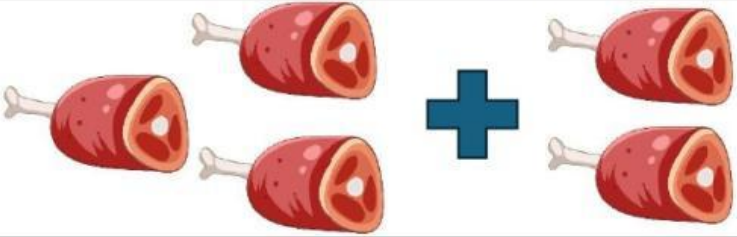	

LIVEWORKSHEETS