Cognome Nome Classe Data

INSERISCI LE PAROLE GIUSTE :

PUNTO RETTA PIANO SPAZIO SEGMENTO

SEMIRETTA ANGOLO

| | |
|---|---|
| 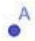 | |
| 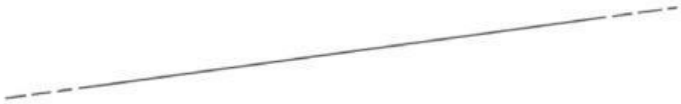 | |
| 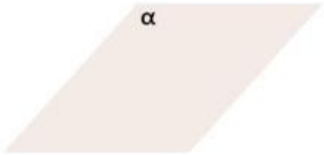 | |
| 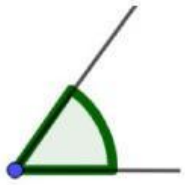 | |
| 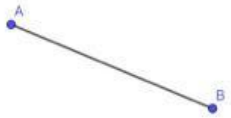 | |
| 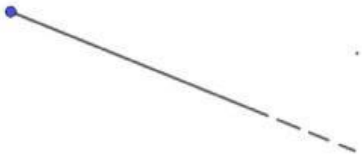 | |
| 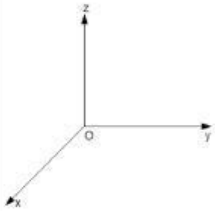 | |

LIVEWORKSHEETS

Cognome Nome Classe Data

INSERISCI LE PAROLE GIUSTE :

ANGOLO RETTO ANGOLO PIATTO ANGOLI OPPOSTI AL VERTICE

DUE ANGOLI COMPLEMENTARI DUE ANGOLI SUPPLEMENTARI

| | |
|---|---|
| 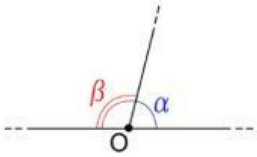 | |
| 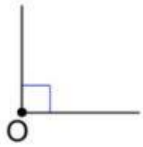 | |
| 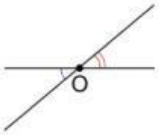 | |
| 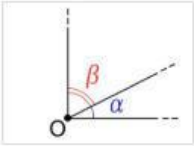 | |
| 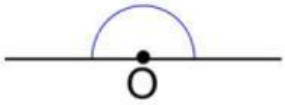 | |

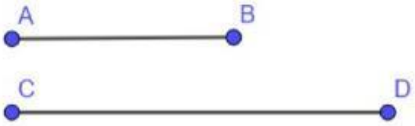

AB + CD = 99 cm
CD = AB + 23 cm

AB = …….
CD = ……..

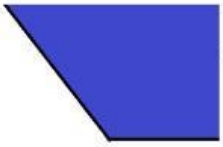
α

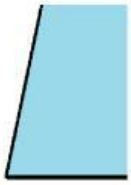
β

α + β = 240°
α - β = 66°
α = …… β = ……..

LIVEWORKSHEETS