Name: _____

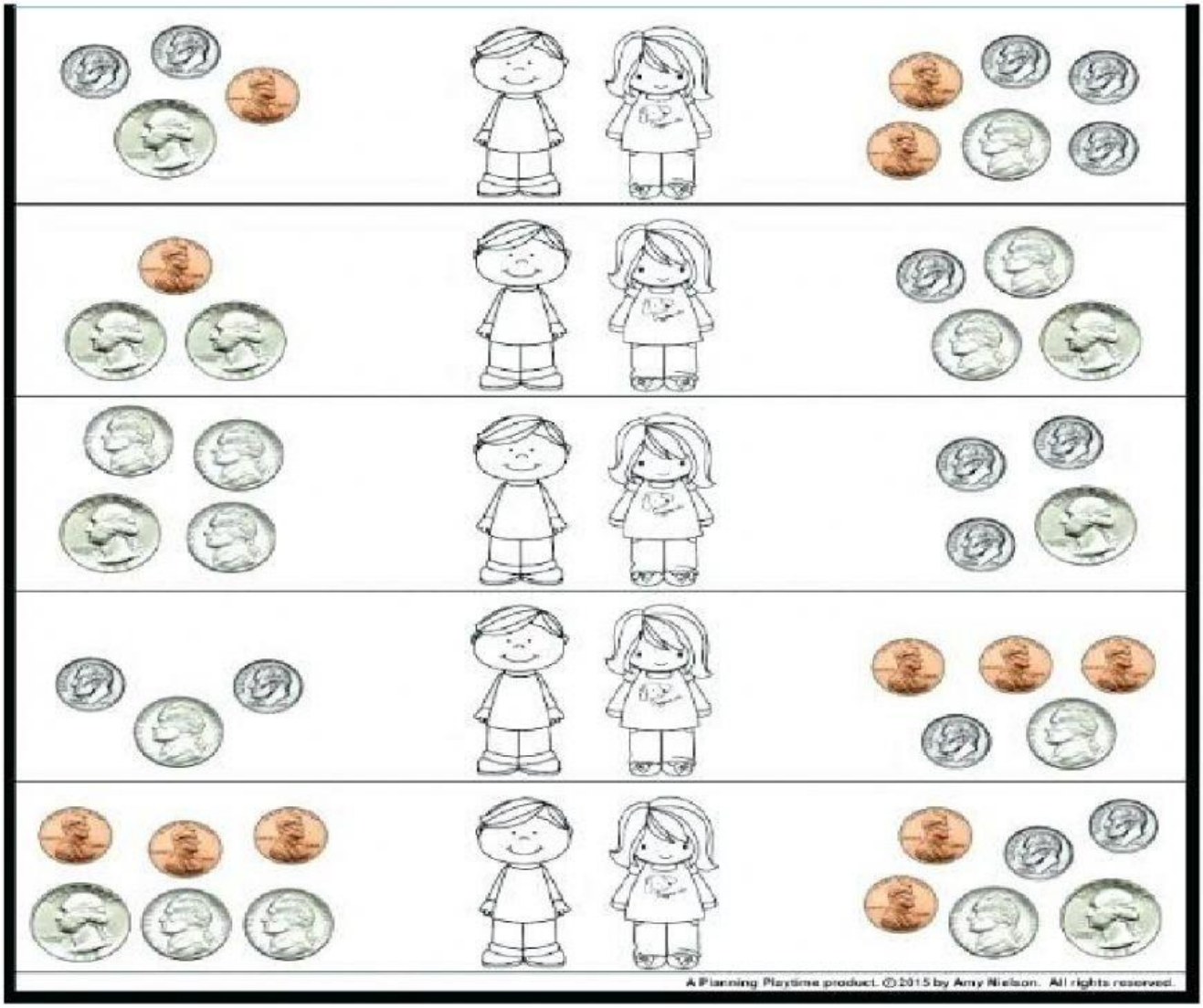

Who has the most money?

Count the money next to each child.

Circle the child that has the most money.

LIVEWORKSHEETS