Maestra Tablet

ALUNNO : _____

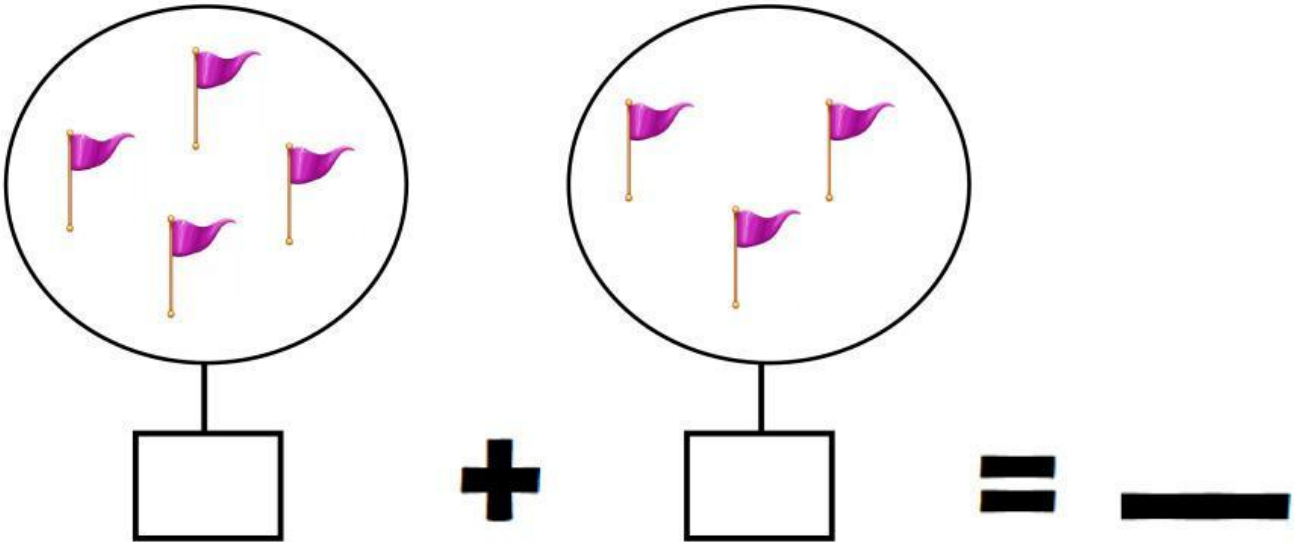

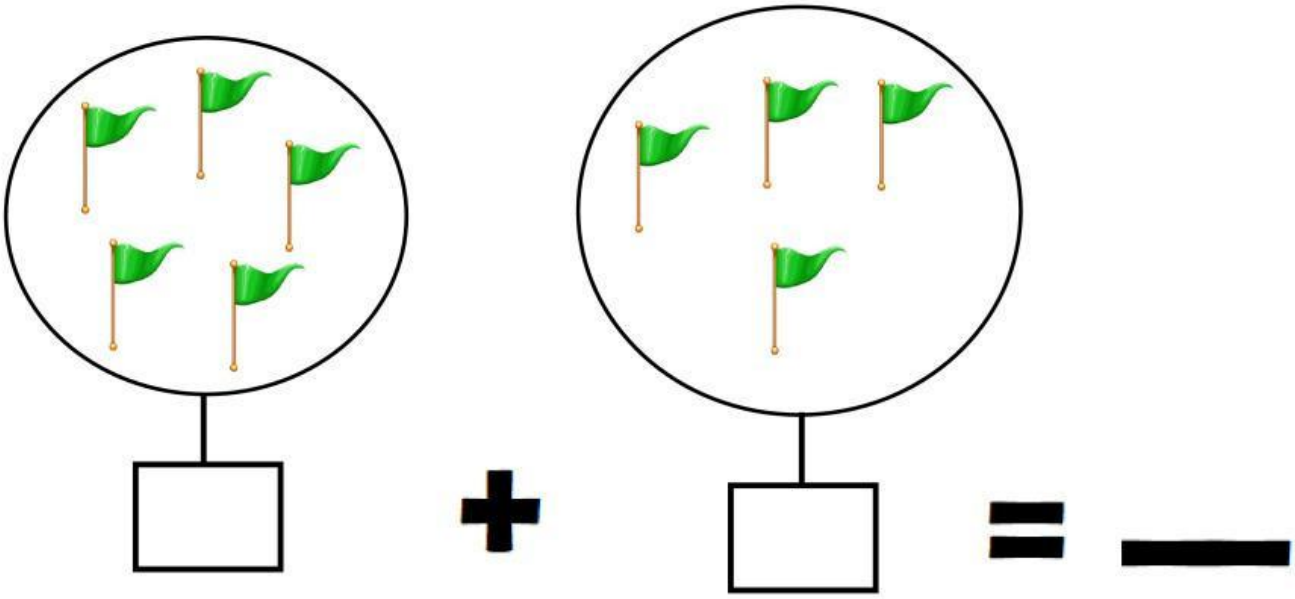

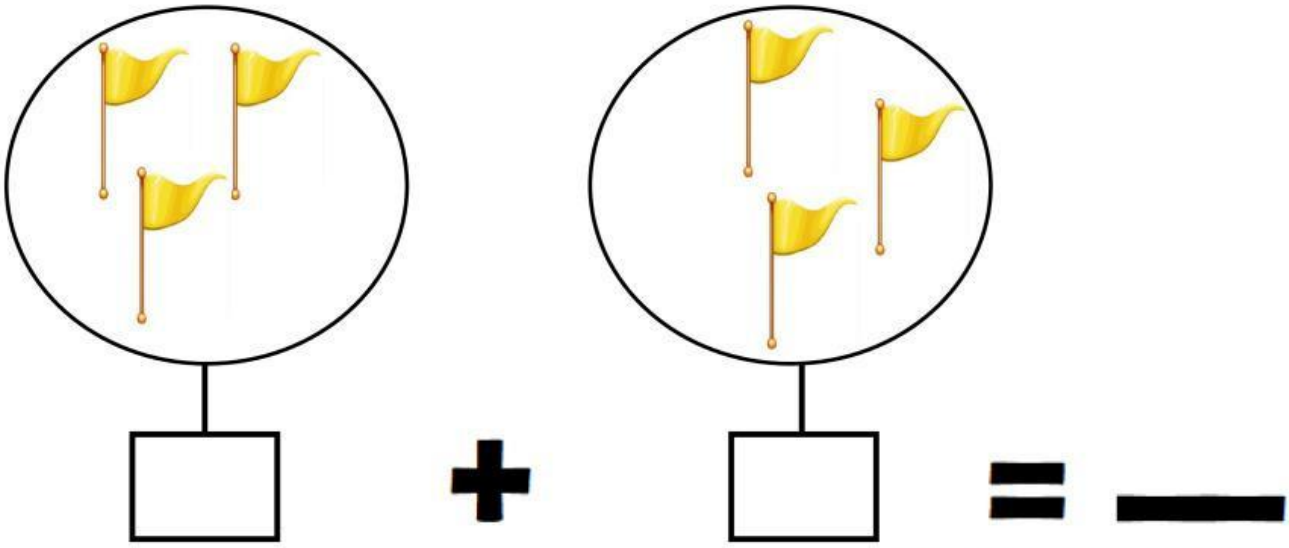

CONTA, SCRIVI GLI ELEMENTI DI OGNI INSIEME E LA LORO SOMMA

LIVEWORKSHEETS

Maestra Tablet

ALUNNO : _____

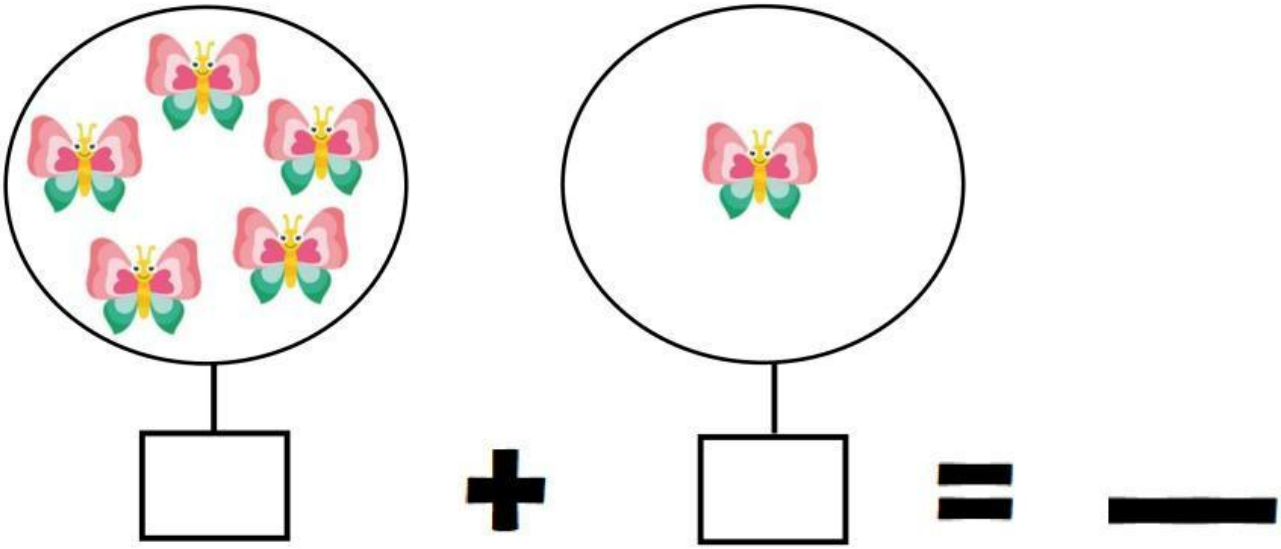

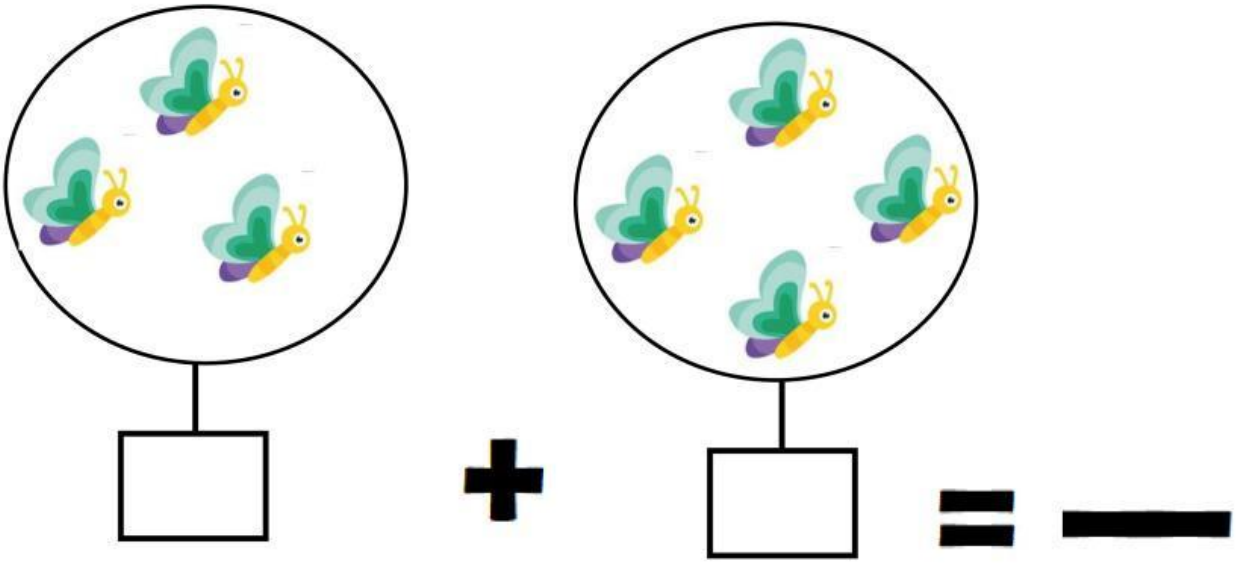

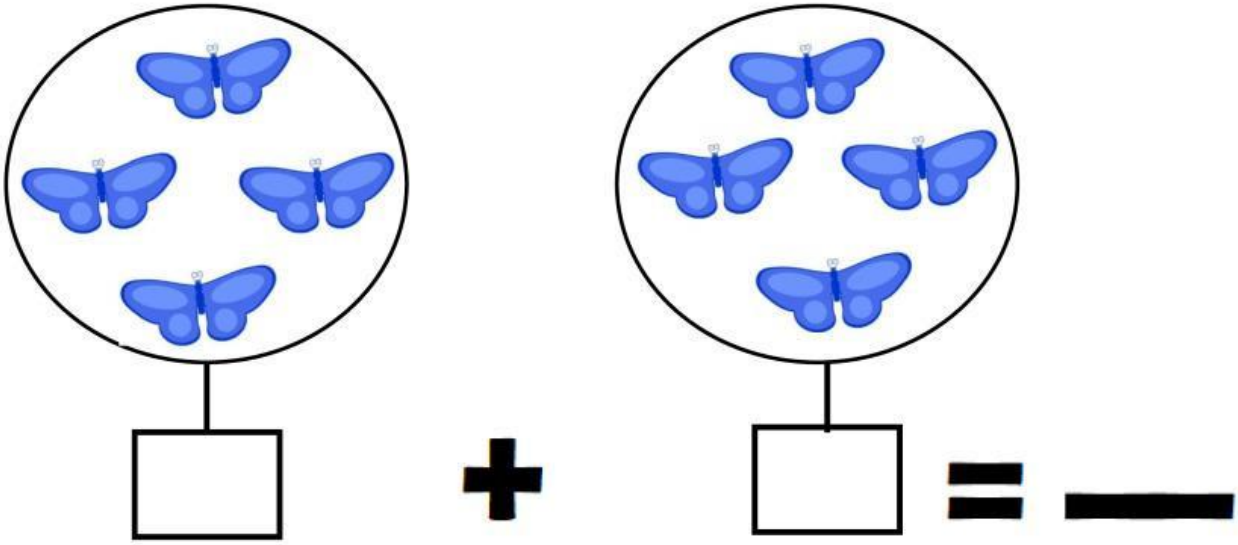

CONTA, SCRIVI GLI ELEMENTI DI OGNI INSIEMELA E LA LORO SOMMA

LIVEWORKSHEETS