Which costs more?

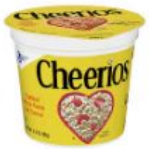 Cheerios 2.00	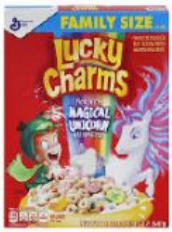 Lucky Charms 5.00
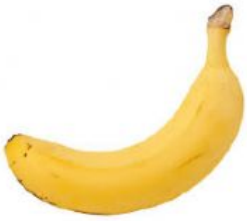 One Banana 1.00	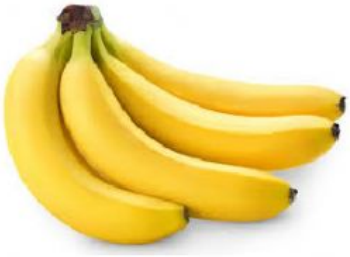 Bunch of Bananas 3.00
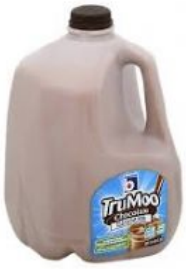 Gallon of chocolate milk 5.00	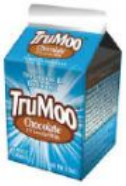 Small carton of chocolate milk 1.00
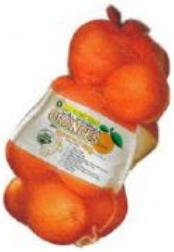 8 pounds or oranges 9.00	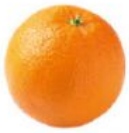 One orange 2.00

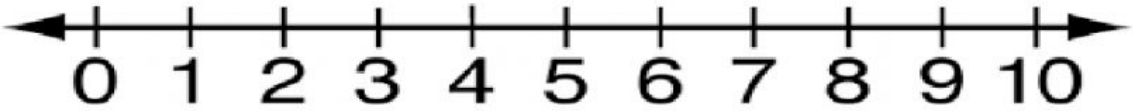

less more

LIVEWORKSHEETS