VAMOS PRATICAR A SOMA!

USE OS DESENHOS PARA RESOLVER AS OPERAÇÕES ABAIXO.

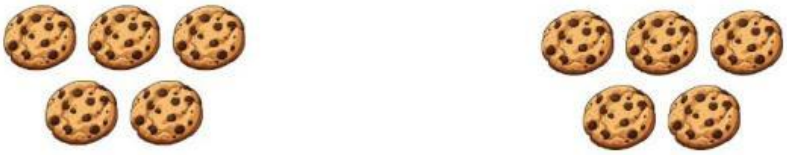

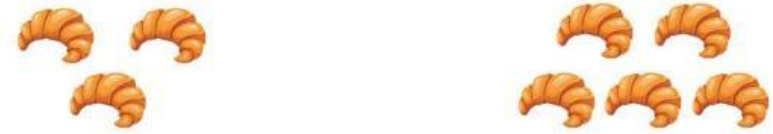

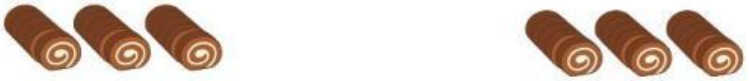

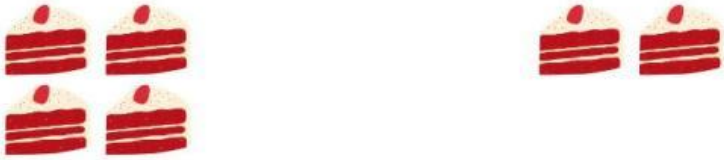

LIVEWORKSHEETS

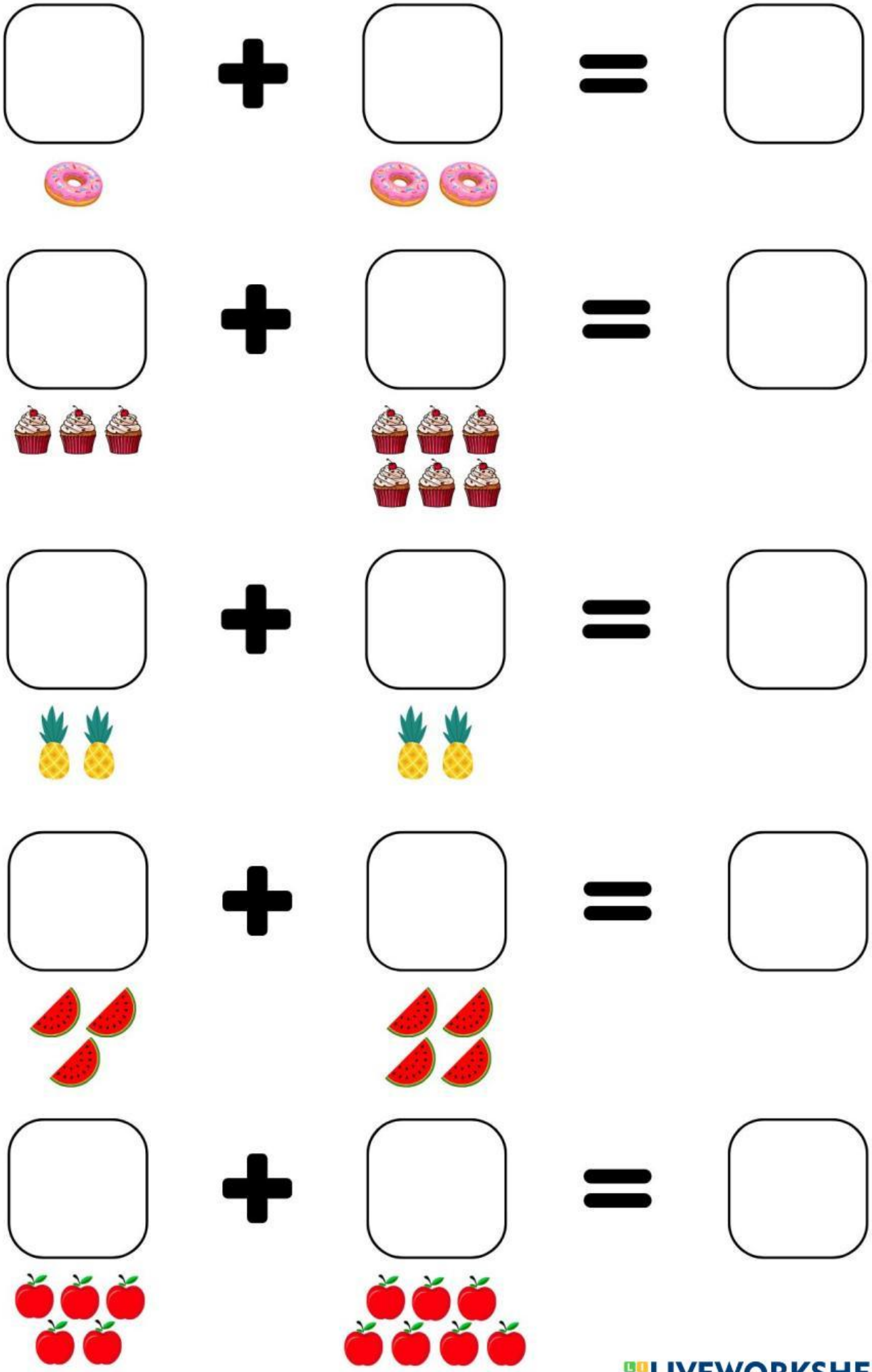

LIVEWORKSHEETS