Identifikasi Jenis-Jenis Bangun Ruang

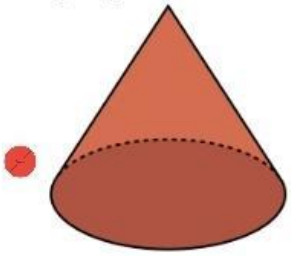

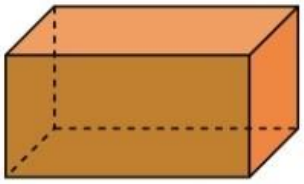

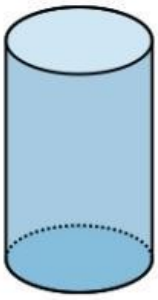

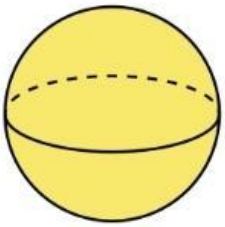

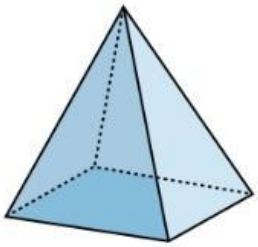

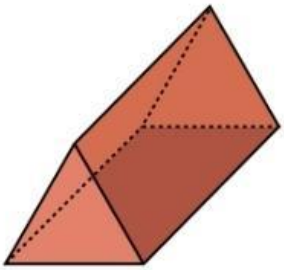

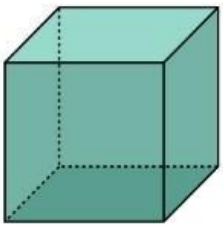

Pasangkanlah bangun yang sesuai dengan memberikan garis penghubung pada titik yang ada

- Tabung
- Kerucut
- Kubus
- Prisma
- Balok
- Bola
- Limas

LIVEWORKSHEETS

Identifikasi Jaring-Jaring Bangun Ruang

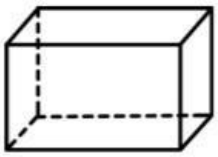

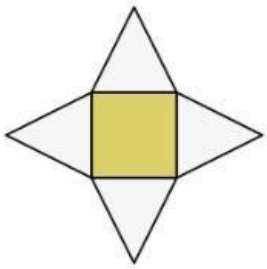

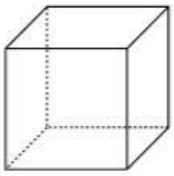

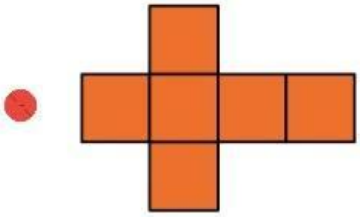

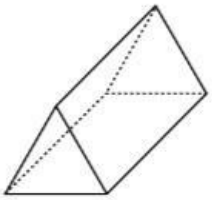

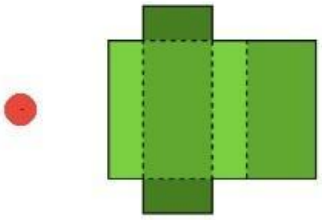

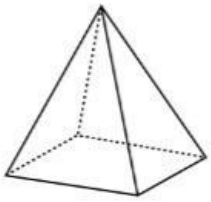

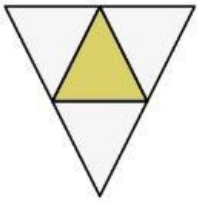

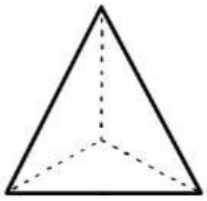

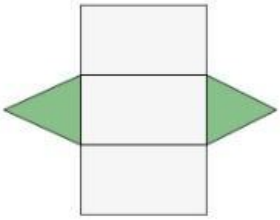

Pasangkanlah bangun yang sesuai dengan memberikan garis penghubung pada titik yang ada

LIVEWORKSHEETS

Identifikasi Jaring-Jaring Bangun Ruang

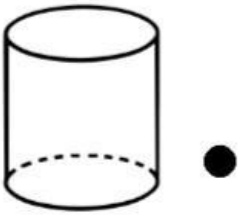

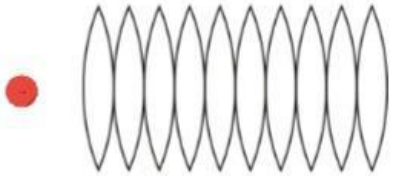

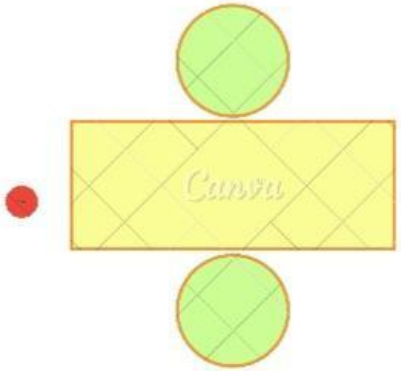

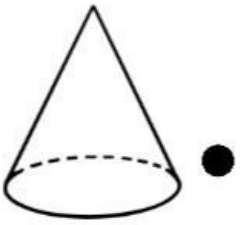

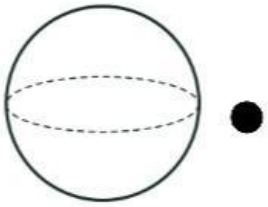

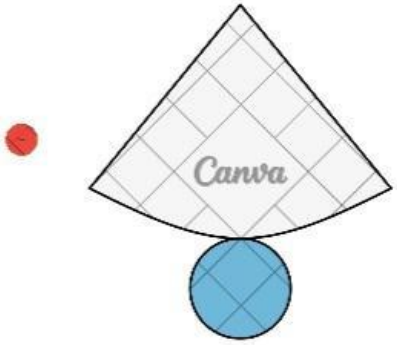

Pasangkanlah bangun yang sesuai dengan memberikan garis penghubung pada titik yang ada

LIVEWORKSHEETS

Identifikasi Sisi, Rusuk, dan Titik Sudut

Isilah data berikut dengan benar

	Nama Bangun	Jumlah		
		Sisi	Rusuk	Titik Sudut
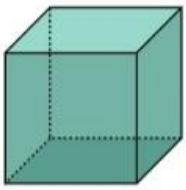	.....	....	....	....
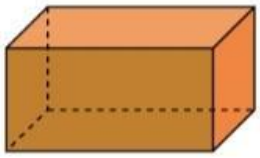	.....	....	....	....
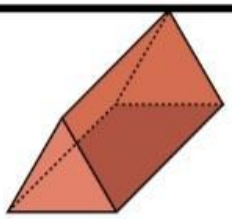	.....	....	....	....
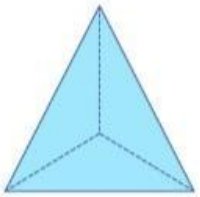	.....	....	....	....
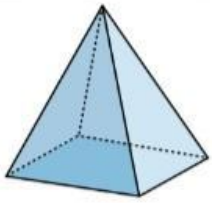	.....	....	....	....
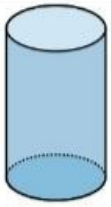	.....	....	....	....
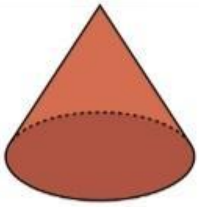	.....	....	....	....
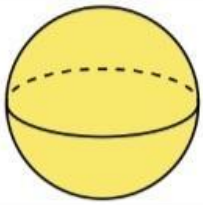	.....	....	....	....

LIVEWORKSHEETS