Exercise 1

Count the number of tens and ones. Then write the number in the blank.

1. 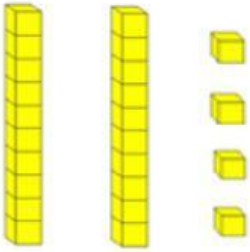

_____ tens and _____ ones

2. 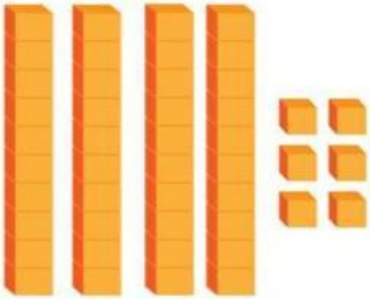

_____ tens and _____ ones

3. 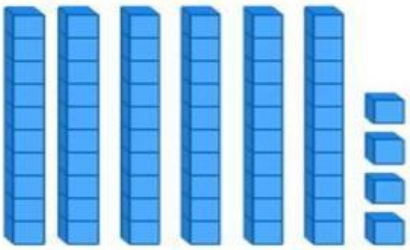

_____ tens and _____ ones

4. 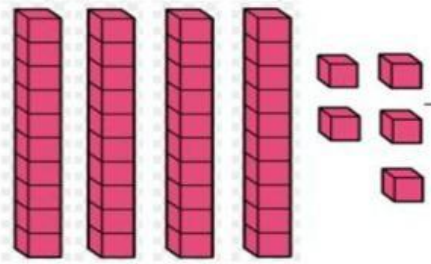

_____ tens and _____ ones

5. 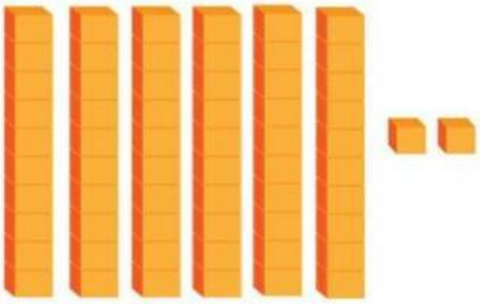

_____ tens and _____ ones

LIVEWORKSHEETS

Exercise 2

Write the number of objects on the line.

1.

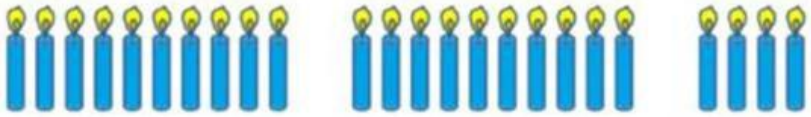

2.

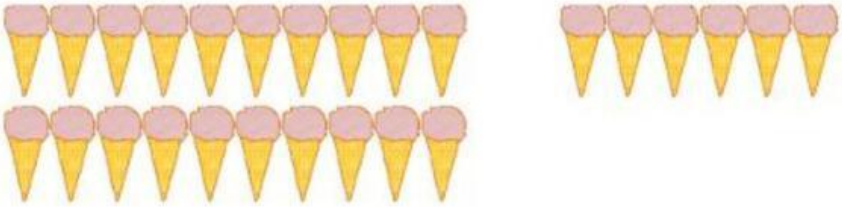

3.

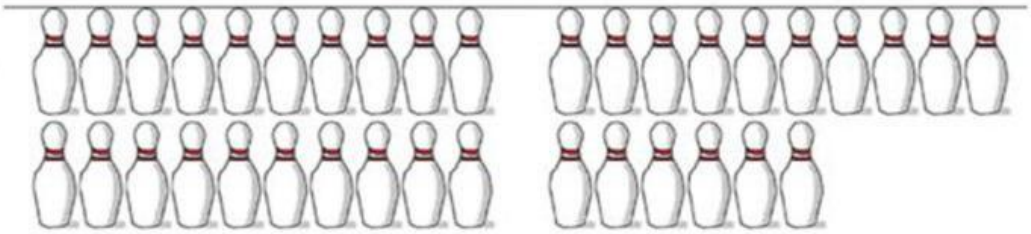

4.

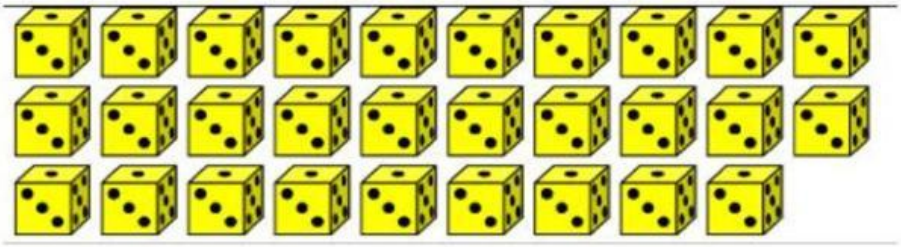

5.

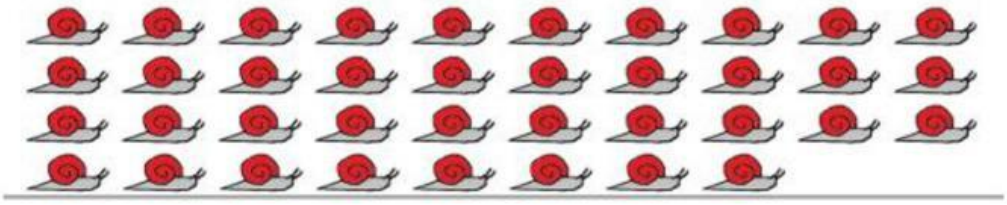

LIVEWORKSHEETS

Exercise 3

Write the number of tens and ones for each number.

1. 35 _____ tens

_____ ones

2. 19 _____ tens

_____ ones

3. 27 _____ tens

_____ ones

4. 50 _____ tens

_____ ones

5. 12 _____ tens

_____ ones

LIVEWORKSHEETS