Name: _____ Date: _____

Renewable and Non-renewable Energy

***Directions**: Complete the grid by writing the energy source type and whether is it renewable or non-renewable. Then answer the question below.*

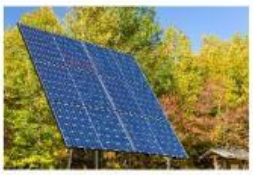		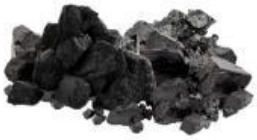	
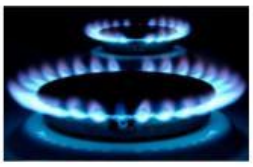		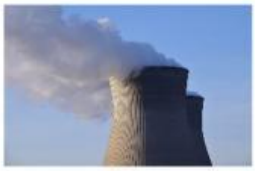	
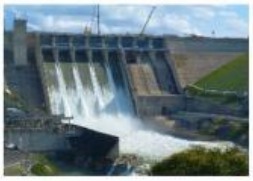		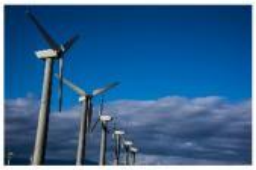	
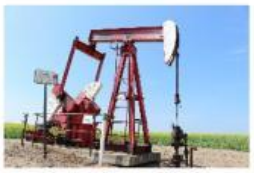		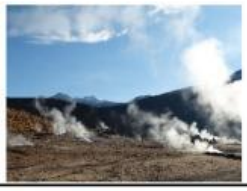	
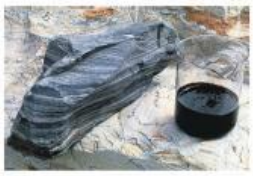		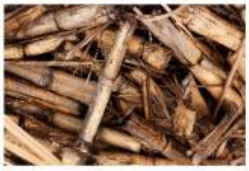	

Questions

1) *The worlds most abundant fossil fuel is?*

_____

2) *Which fossil fuel is primarily made of methane (CH_4)?*

_____

3) *Which 2 forms of energy are considered unconventional fossil fuels?*

_____

4) *What is the primary element used for nuclear energy?*

_____

5) *Where are wind turbines for wind energy typically located?*

_____

©underthemicroscope
LIVEWORKSHEETS