Compara las fracciones representadas. Coloca el signo correspondiente entre ellas.

MAYOR > menor

$\frac{8}{9}$

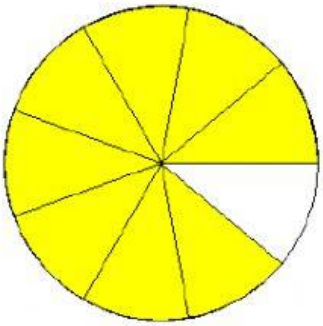

$\frac{1}{6}$

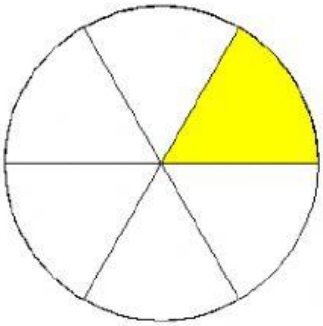

$\frac{7}{9}$

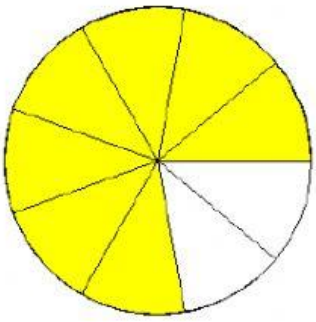

$\frac{9}{9}$

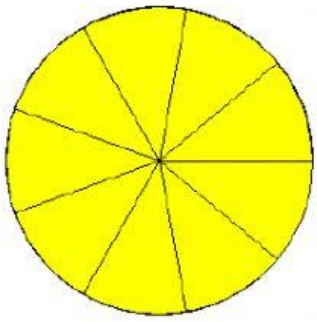

$\frac{3}{8}$

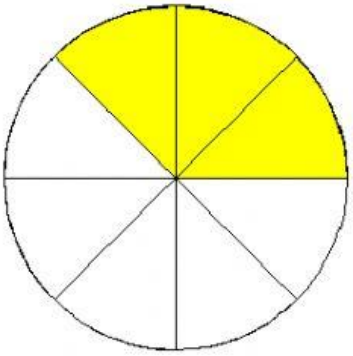

$\frac{3}{6}$

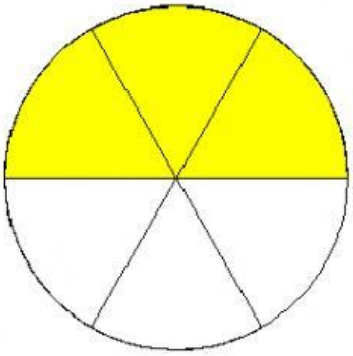

$\frac{4}{9}$

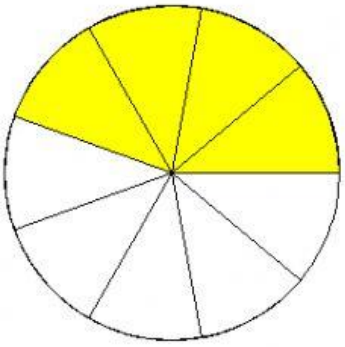

$\frac{4}{6}$

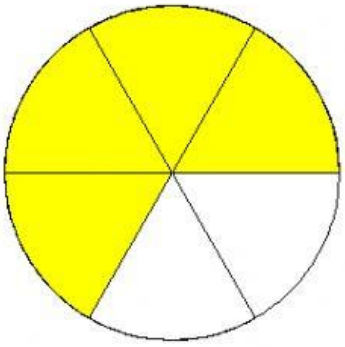

$\frac{3}{5}$

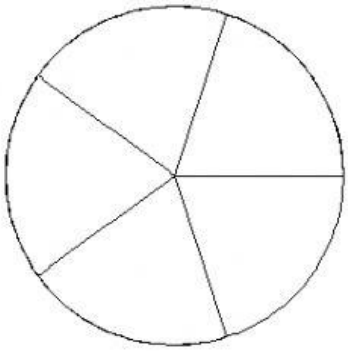

$\frac{3}{4}$

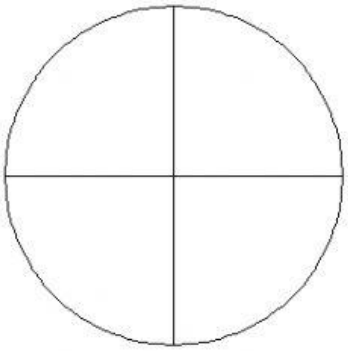

$\frac{3}{9}$

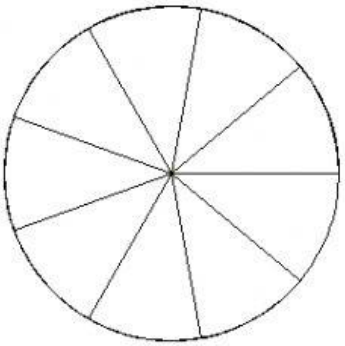

$\frac{6}{7}$

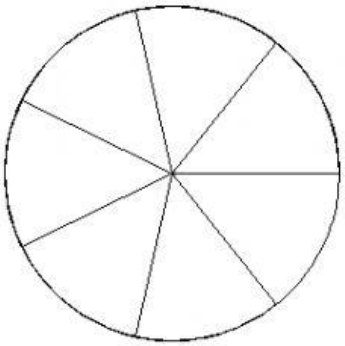

LIVEWORKSHEETS