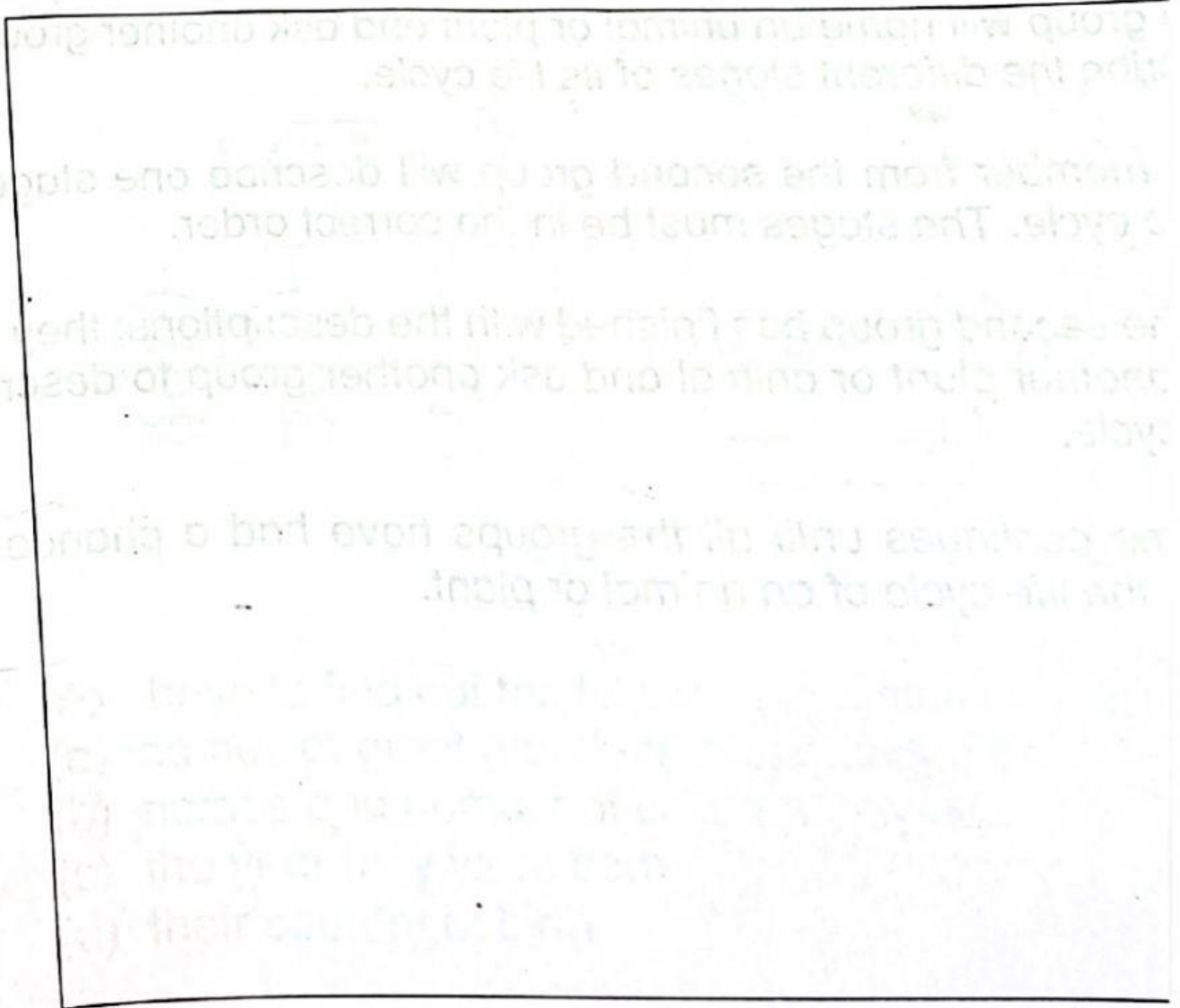


4. Observe the growth of the onion daily.  
(a) Write down the number of days for its first flower to appear  
\_\_\_\_\_ days

(b) Write down the number of days for its first new bulb to appear  
\_\_\_\_\_ days

5. Draw a simple diagram to show the life cycle of an onion.




6. Name three other plants which grow from the same seed as the onion.

---

---


ss skills: *Observing, communicating*

at the onion given to you, and the diagram below showing the  
-section of an onion.



ly the bud, leaves, stem and roots of the onion in the  
ove.

of the onion does it grow from?



in a jar of water as shown in