Name: Date:

The Time

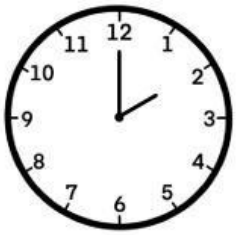

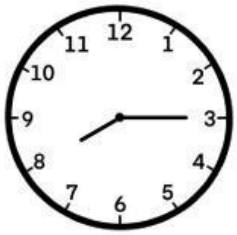

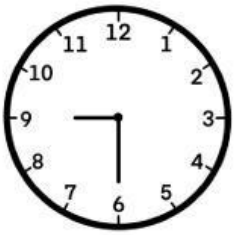

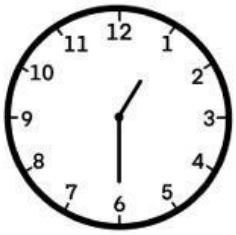

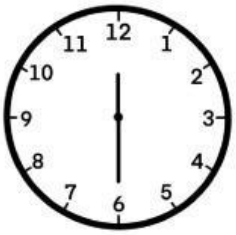

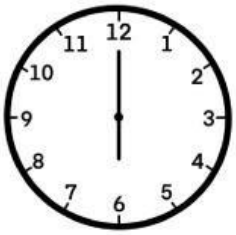

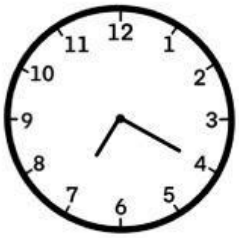

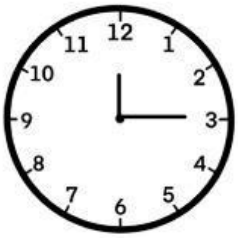

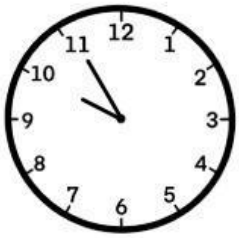

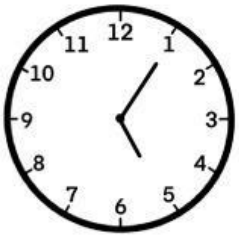

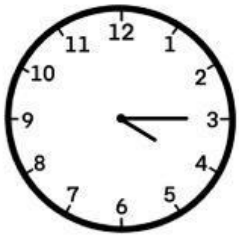

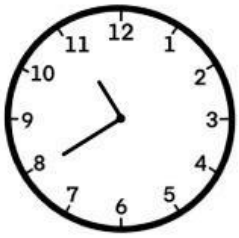

Look at the clocks and write the time in the correct place

LIVEWORKSHEETS