FUN Time

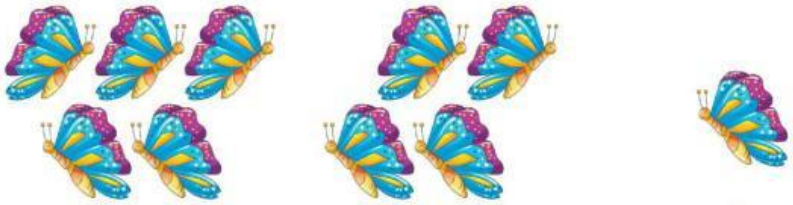

Count the objects, subtract and write their number in the box. One has been done for you :

5 – 4 = 1

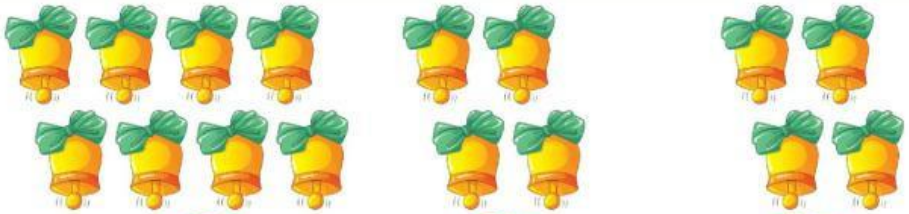

__ – __ = __

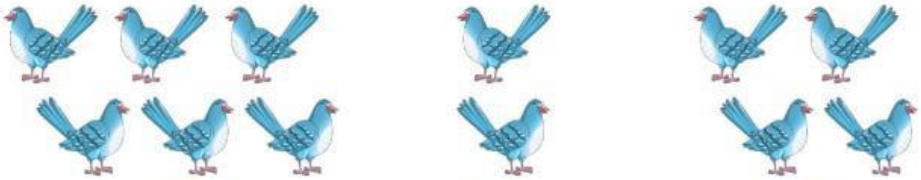

__ – __ = __

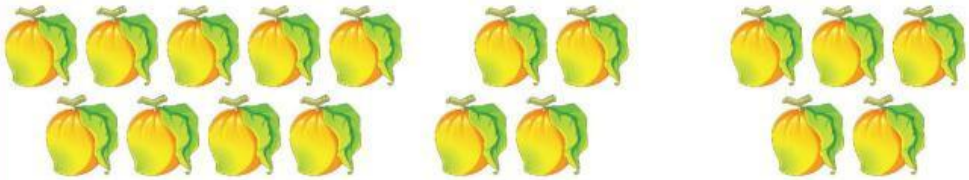

__ – __ = __

LIVEWORKSHEETS