C. Count, add and circle the correct number. One has been done for you :

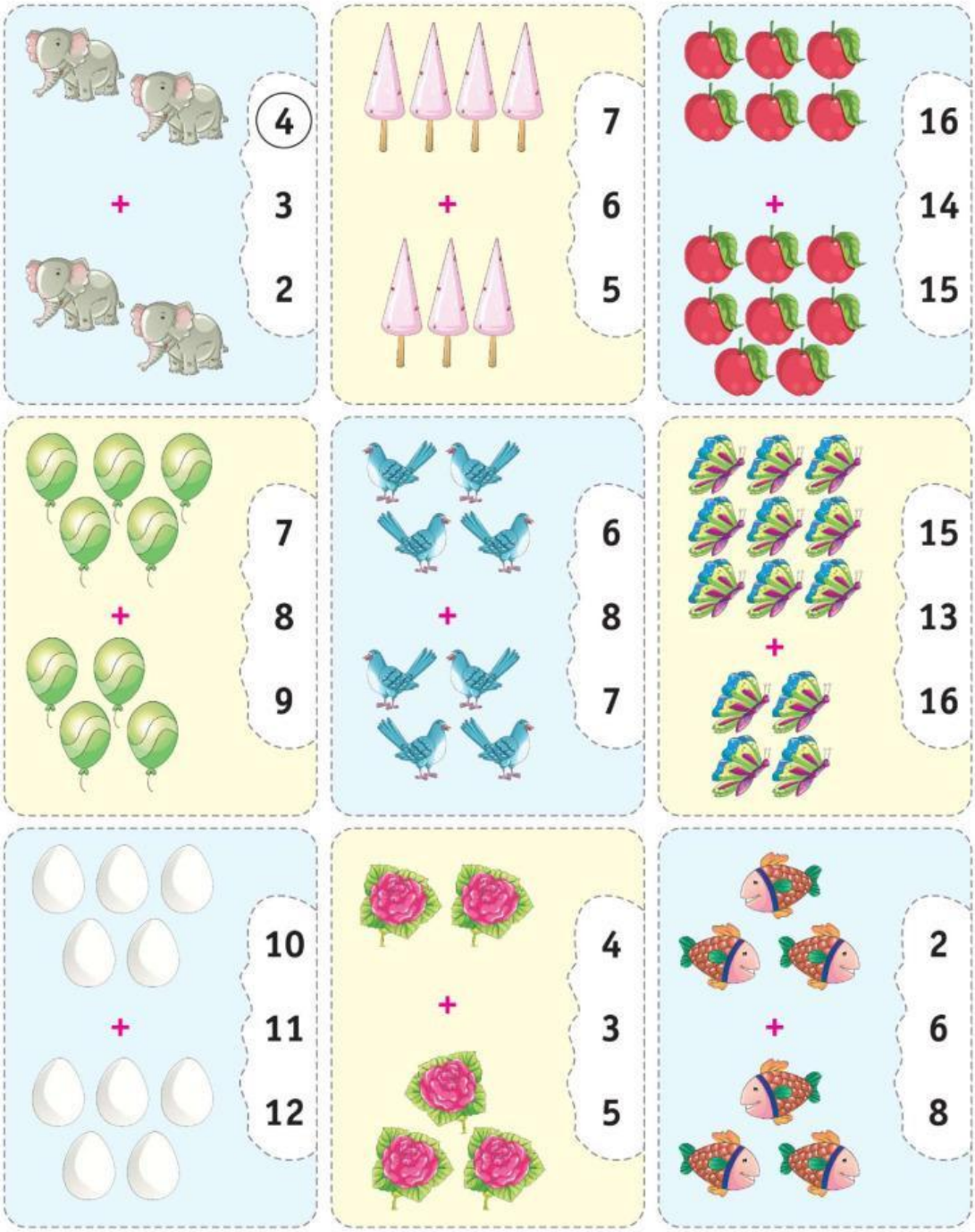

LIVEWORKSHEETS