Pakistan International School- English Section (PISJ-ES)

Y4-Math

U22-L1

Tables, diagrams, tally charts and frequency tables (C.W)

Challenge 2

1 Hassan asked some people, 'Where do you go to buy your bread?' He made a tally chart for their answers.

Location	Tally	Frequency
supermarket	𝍸 𝍸 𝍸 𝍸 III	
corner shop	𝍸 𝍸 I	
market stall	𝍸 𝍸 𝍸	
bakery	𝍸 𝍸 II	

a Count the tally marks. Write the totals in the Frequency column.

b Where do most people buy their bread? _____

c Which is the least popular location? _____

d How many more people shopped at the supermarket than at the market stall? [ ]

e How many people did Hassan ask altogether? [ ]

LIVEWORKSHEETS

Pakistan International School- English Section (PISJ-ES)

Homework:

Challenge 1 Complete the table by totalling the frequency from the tally.
Favourite snacks in Class 4A

Snack	Tally	Frequency
crackers	||	
popcorn	卌 卌 ||||	
fruit	卌 ||||	
vegetables	卌	5

LIVEWORKSHEETS