Name: _____

School Transport

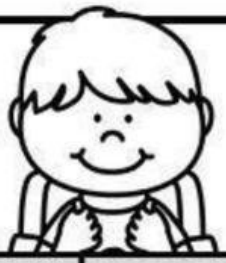

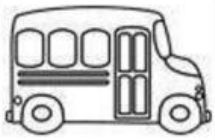							
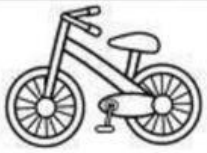							
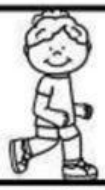							
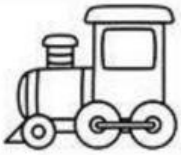							

Total

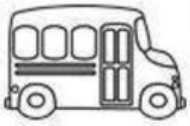 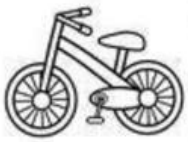 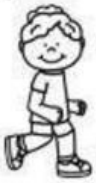 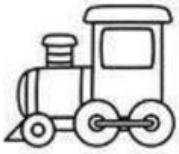

1.How many people walk to school?

_____

2.How many people ride their bike?

_____

3.Which transport type is most popular?

_____

4.Which transport type is least popular?

_____

LIVEWORKSHEETS