(c)

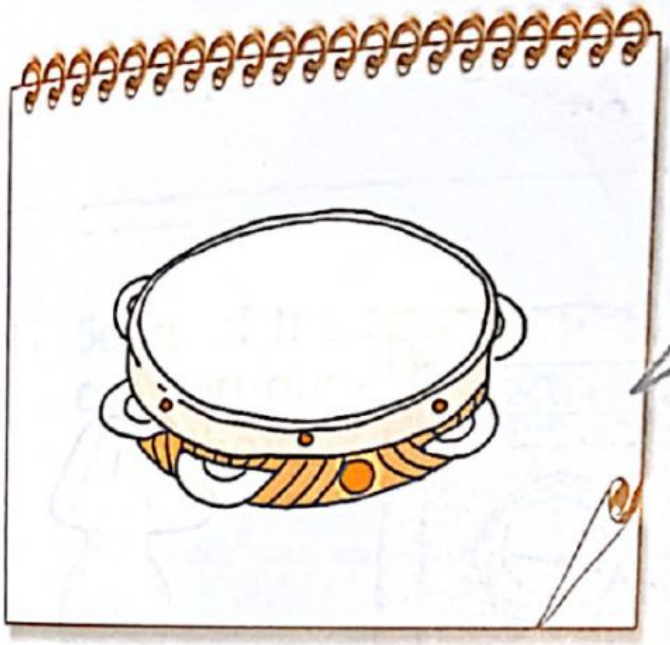

By

_____

_____

_____

(d)

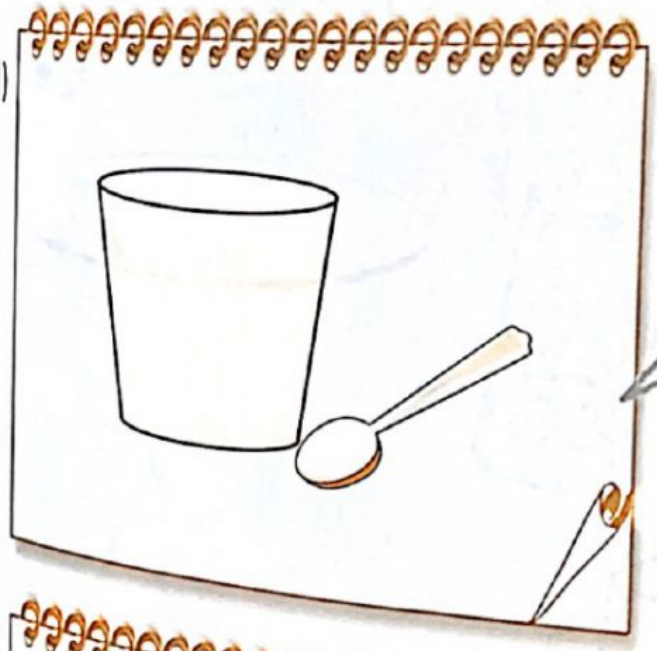

By

_____

_____

(e)

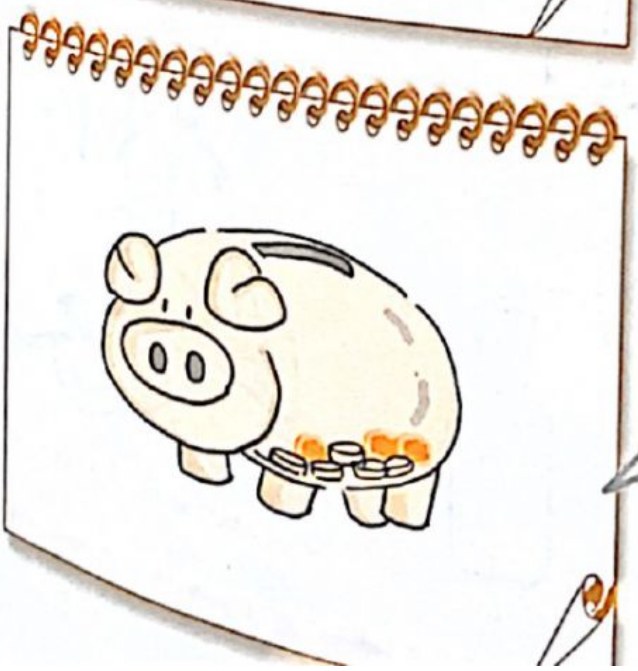

By

_____

_____

_____

LIVEWORKSHEETS

w do you make sounds with the following things? Fill the blanks with the words in the box.

blowing	plucking	shaking
knocking	beating	

(a)

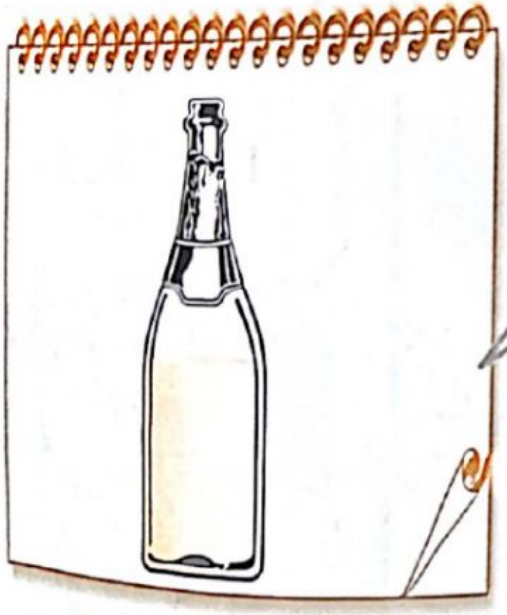

By _____

_____

(b)

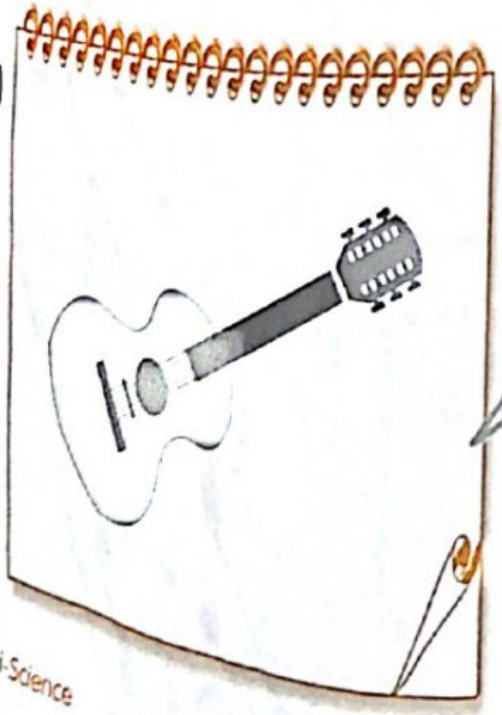

By _____

LIVEWORKSHEETS

7.

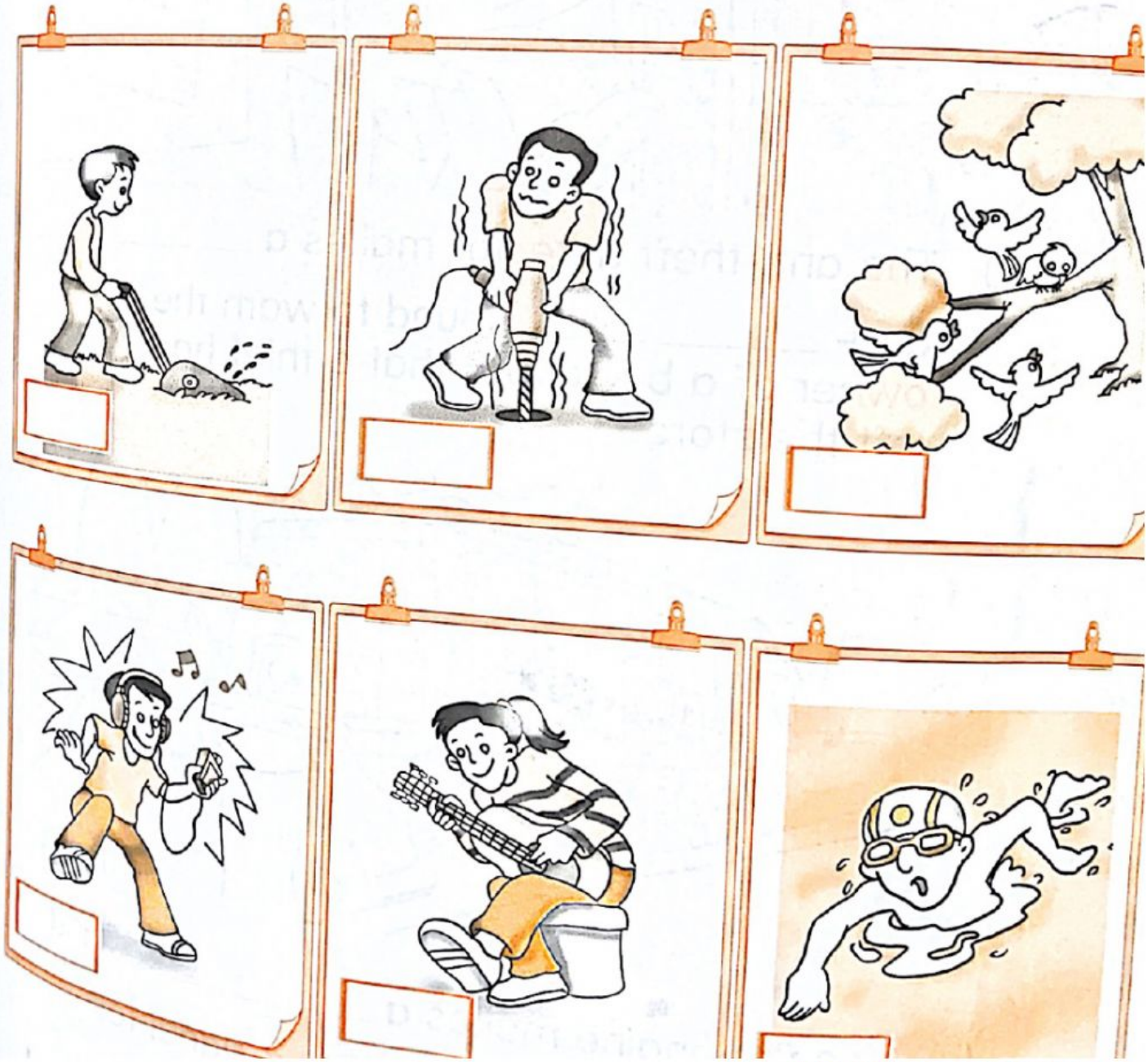

(a) An unpleasant and harmful sound is called

_____.

(b) Some of the sounds depicted in the pictures belc can hurt our ears. Identify the noises by putting c 'X' in the box next to the picture.

LIVEWORKSHEETS

Circle the things that are designed to make sounds.

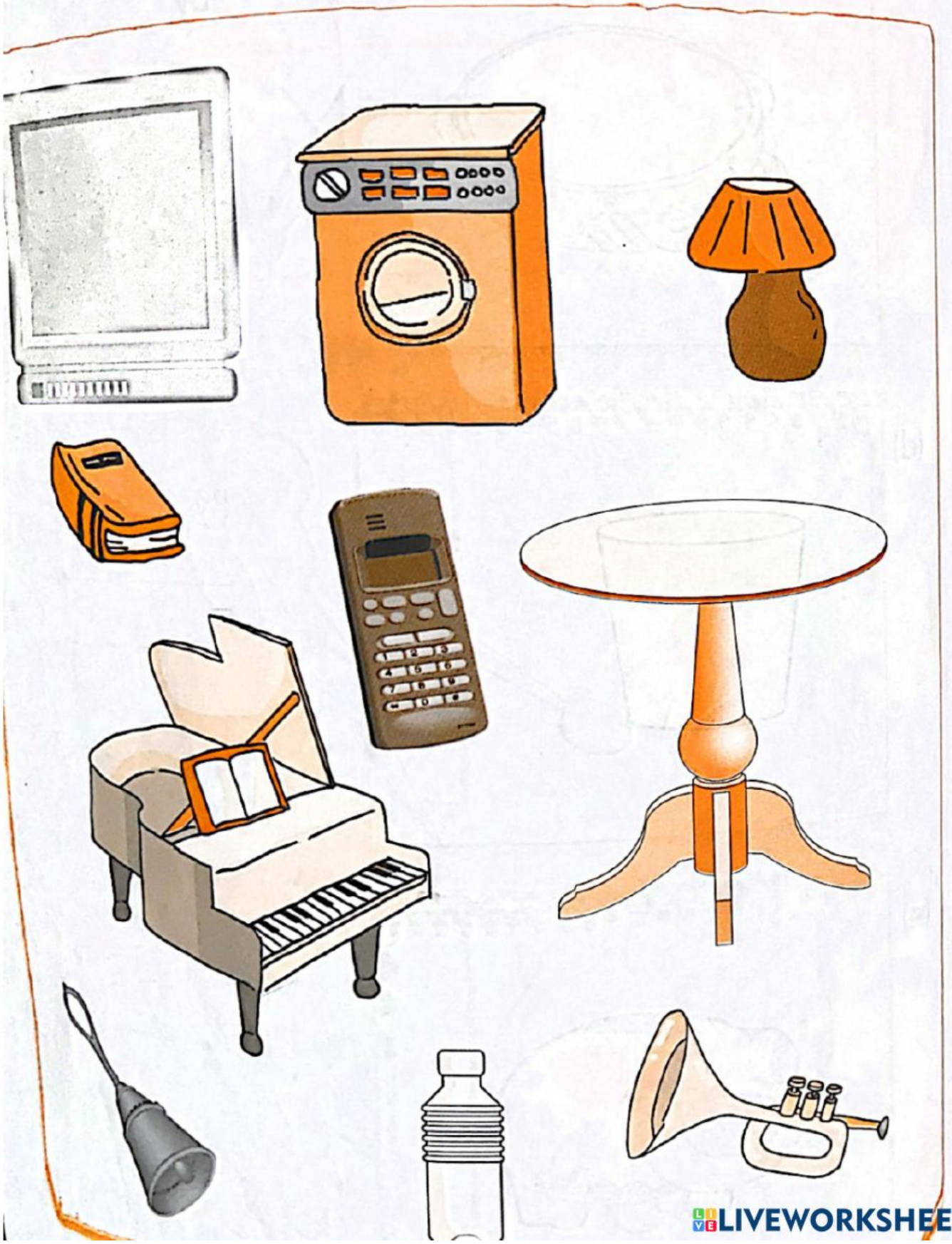

LIVEWORKSHEETS

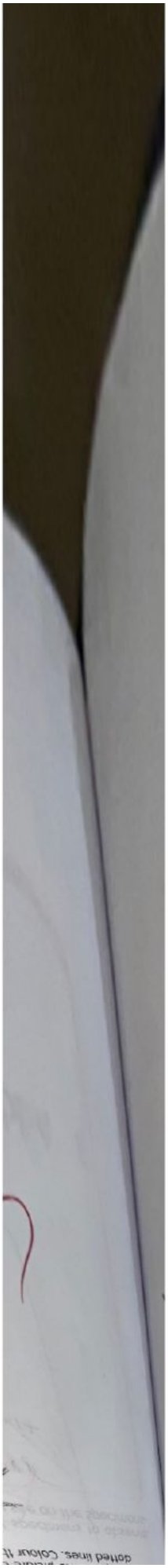

LIVEWORKSHEETS

8.

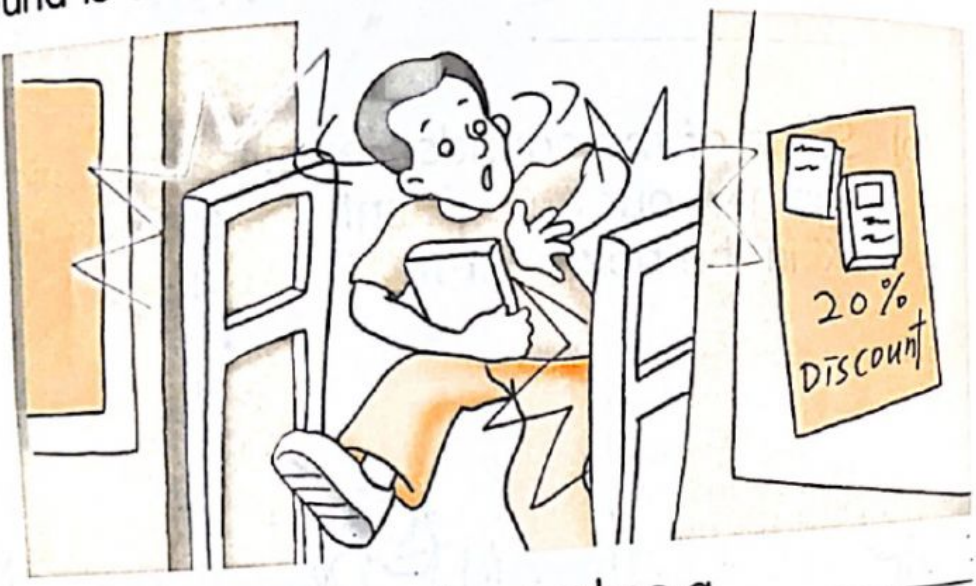

Study the two pictures below. Fill in the blanks to describe how sound is useful.

(a)

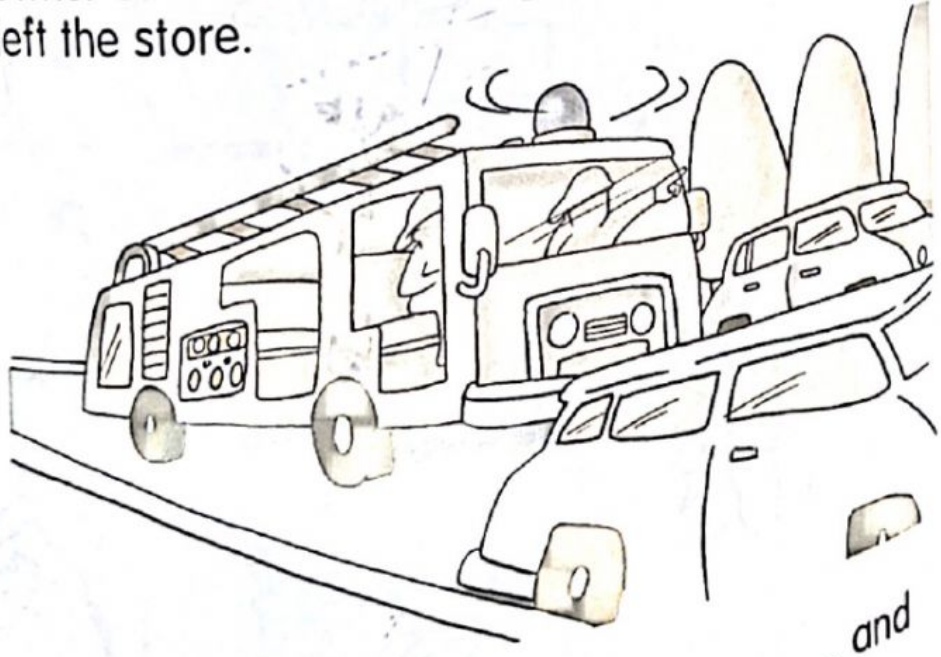

The anti-theft detector makes a _____ and _____ sound to warn the owner of a bookstore that a thief has left the store.

(b) The fire-engine makes a _____ and _____ sound. This is a signal for us to give way.

LIVEWORKSHEETS