GRADE 2 – SCIENCE – LIGHT AND ELECTRICTY

1. Look and choose

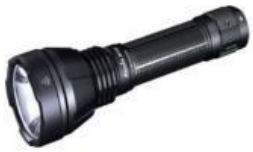

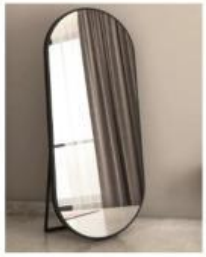

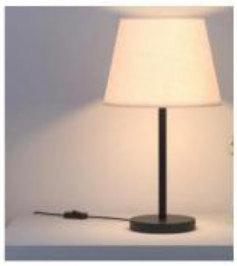

....

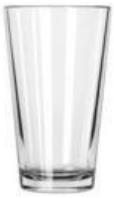

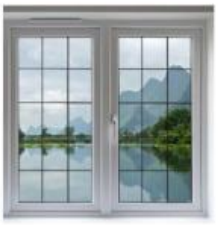

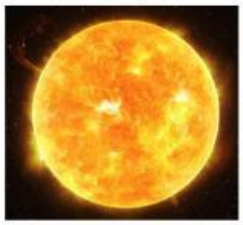

....

2. Look at each picture. Is it a light source? Explain your answer

Object	Is it a light source? How do I know?
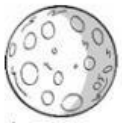 the Moon	I know the Moon is not a light source because it does not make its own light.
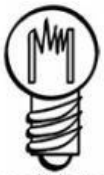 small lamp	
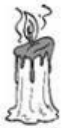 candle	
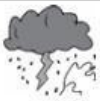 lightning	
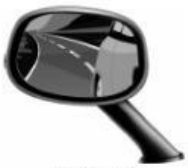 mirror	

LIVEWORKSHEETS

3.

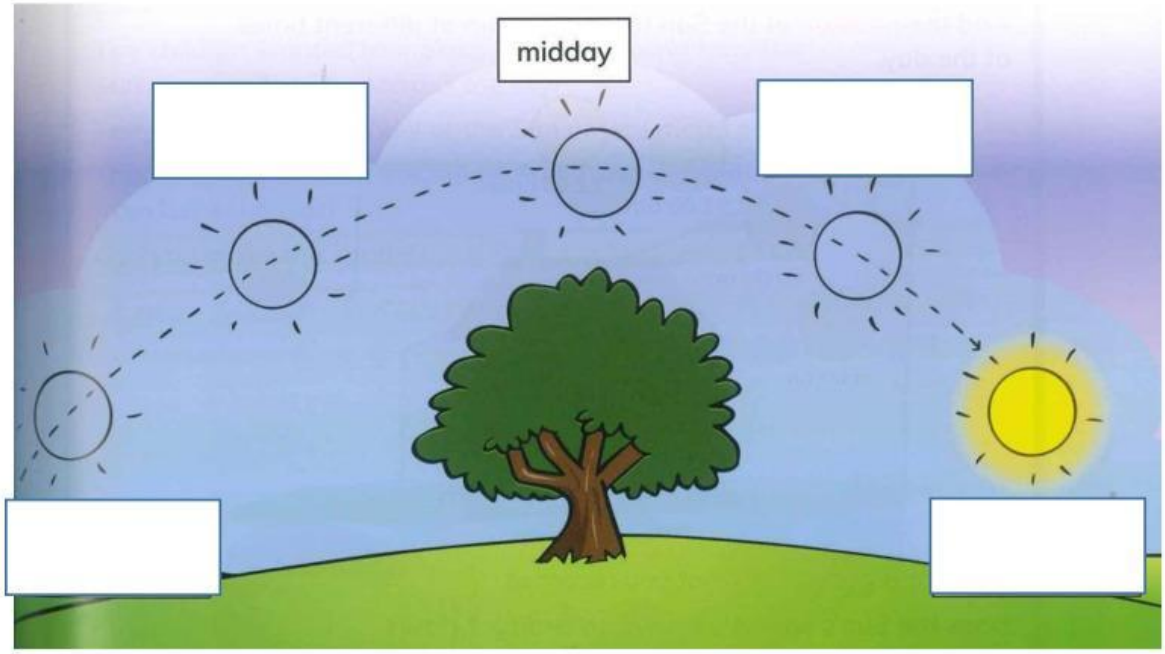

Choose the correct anwer

4.

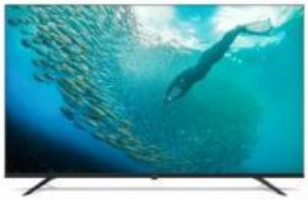

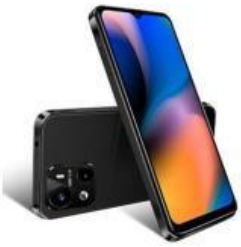

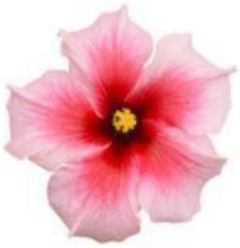

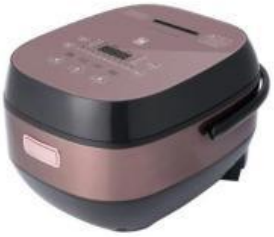

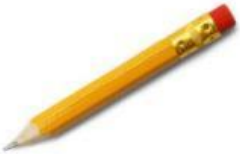

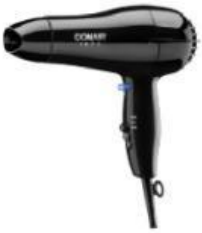

Tick (✓) the things that use electricty

LIVEWORKSHEETS