INSIDE THE EARTH

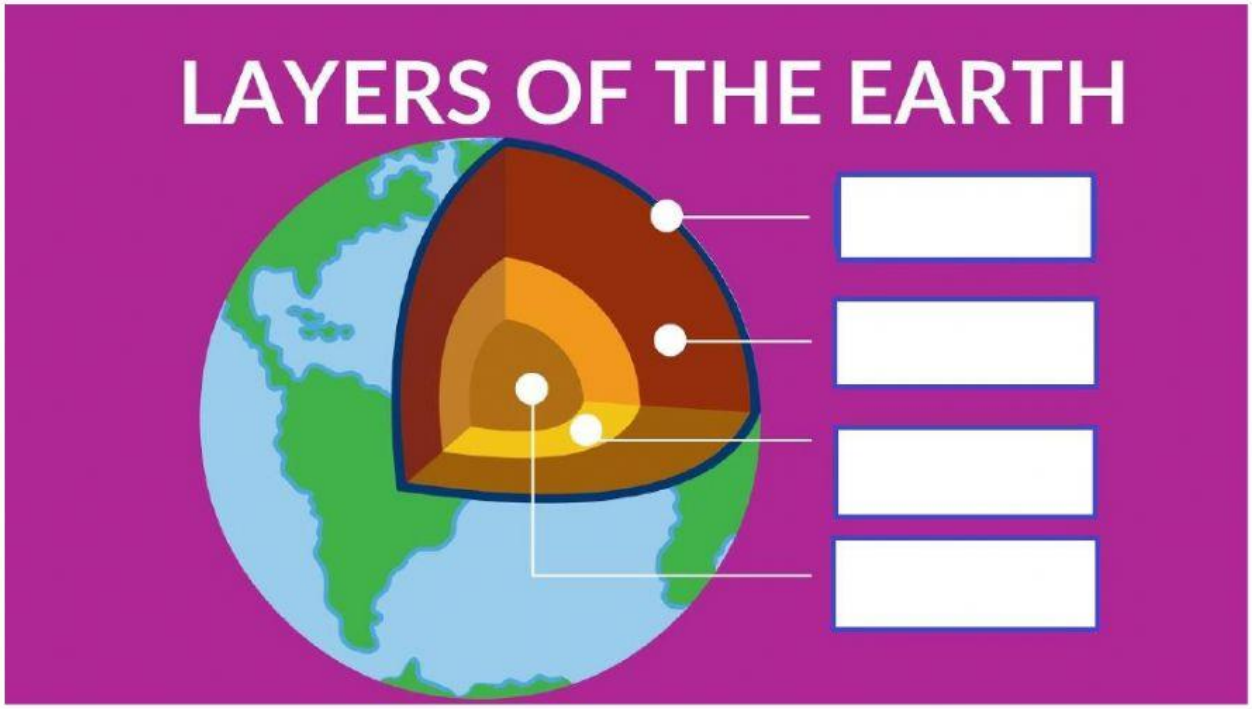

I . Drag the names of the layers of the earth to the correct place.

CRUST	MANTLE	OUTER CORE	INNER CORE

II.

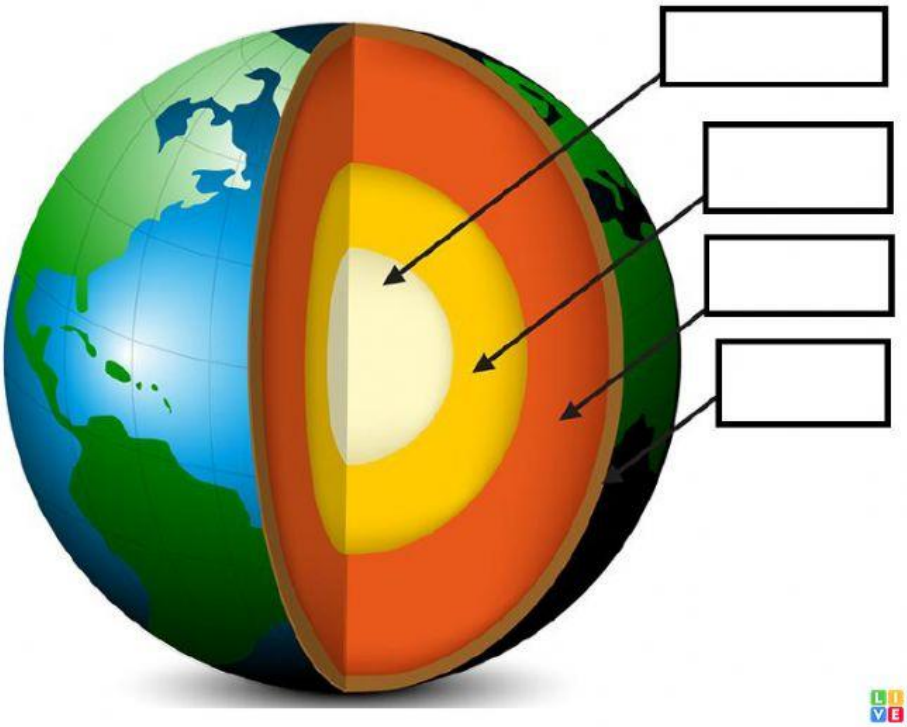

Write the layers of the earth.

LIVEWORKSHEETS

III.

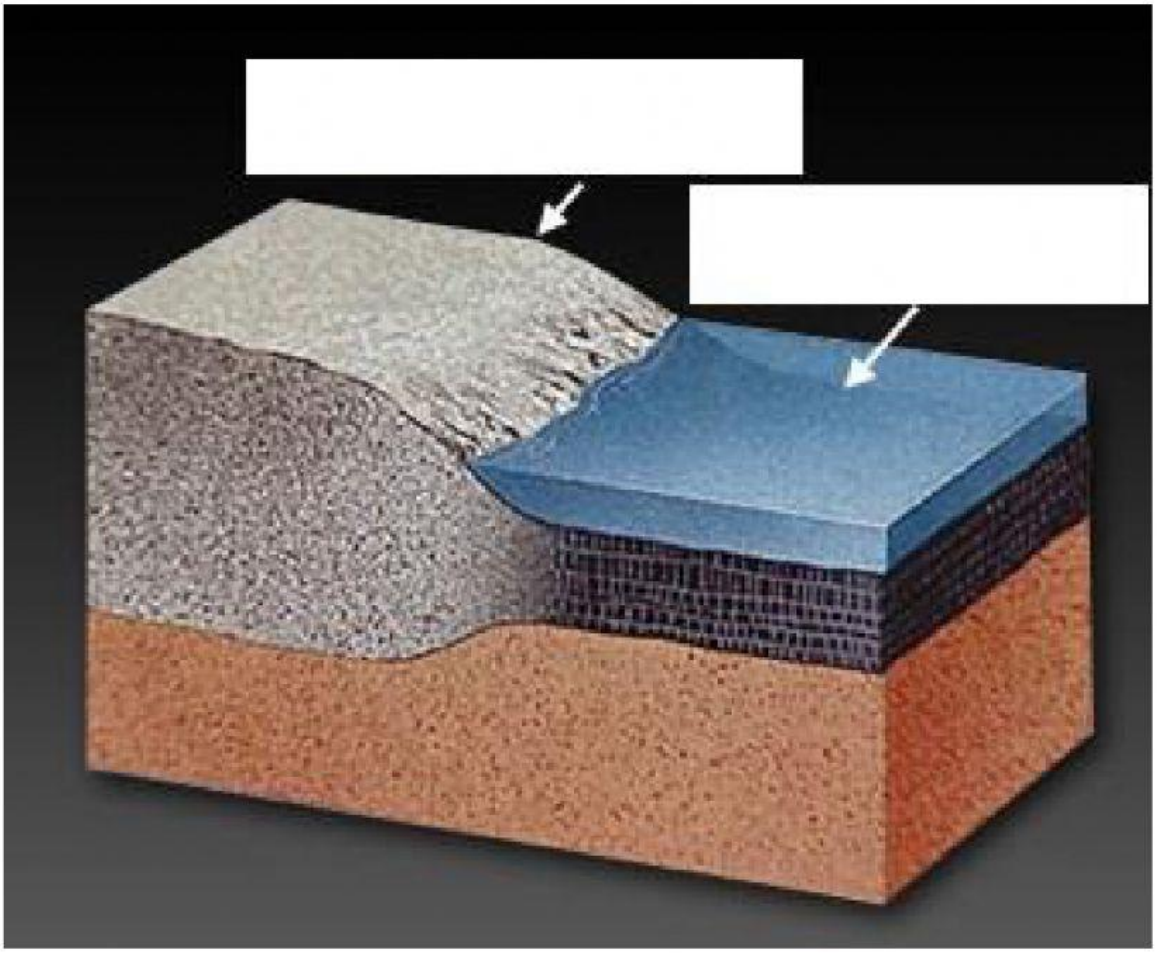

The crust is the thinnest layer and there are two types of crust.

Please write the name of every type of crust in the picture.

IV Read these sentences and choose TRUE or FALSE.

a) The mantle is between the crust and the outer core. TRUE FALSE

b) The crust is the largest layer of the earth. TRUE FALSE

c) Humans have visited the mantle of the earth. TRUE FALSE

d) Scientist think the inner core is made of iron and nickel. TRUE FALSE

e) The outer core is solid. TRUE FALSE

LIVEWORKSHEETS

V. MATCH

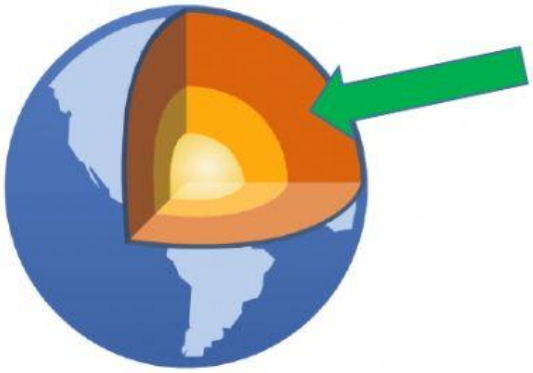

INNER CORE

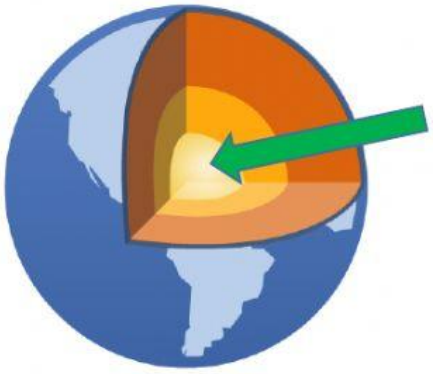

MANTLE

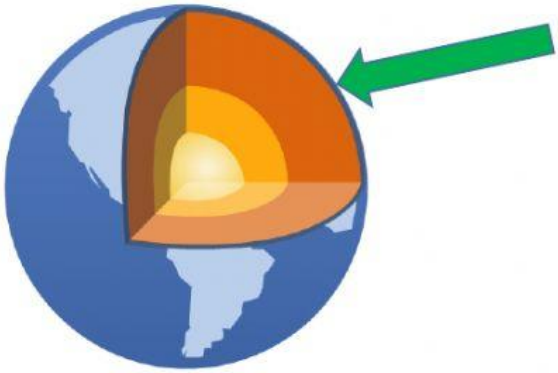

OUTER CORE

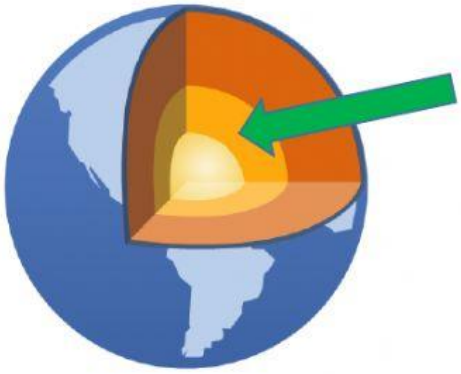

CRUST

LIVEWORKSHEETS