Name: _____

Mathe matics Money Nickels

Select the correct number of nickels that equal the amount shown

15 ¢	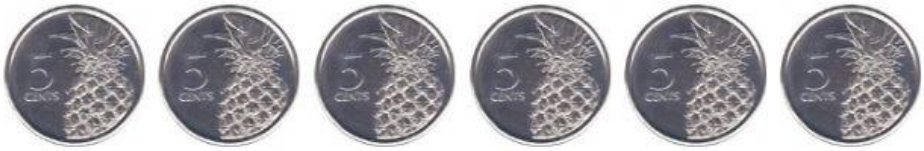
30¢	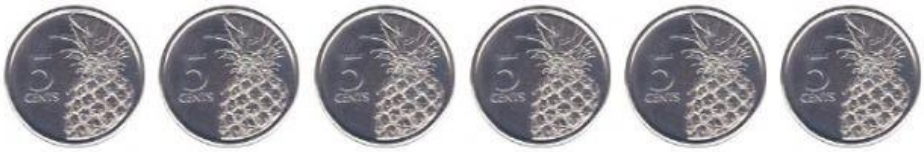
55¢	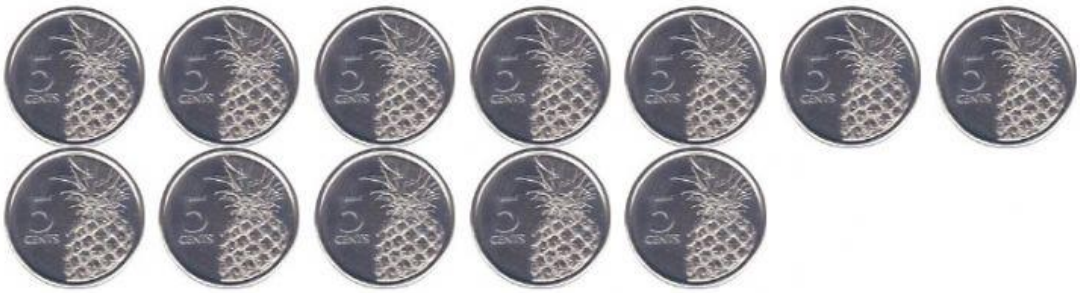
70¢	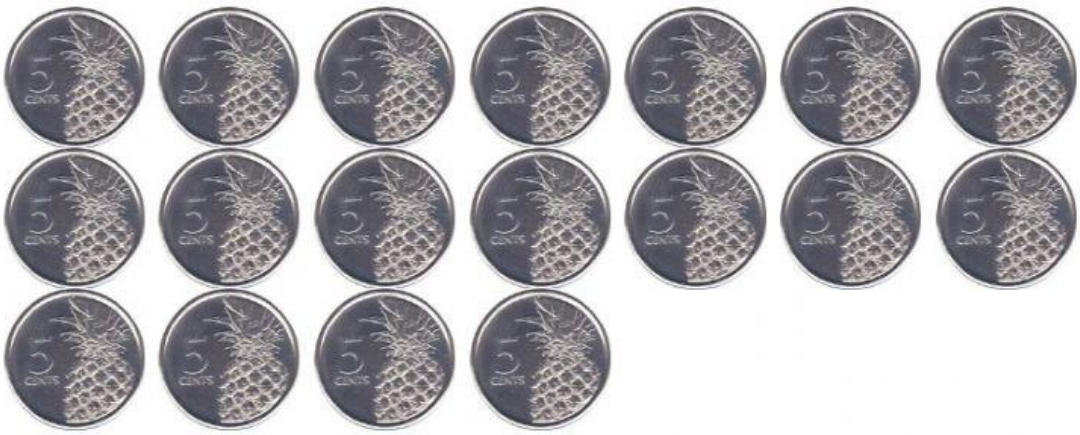

LIVEWORKSHEETS

95¢	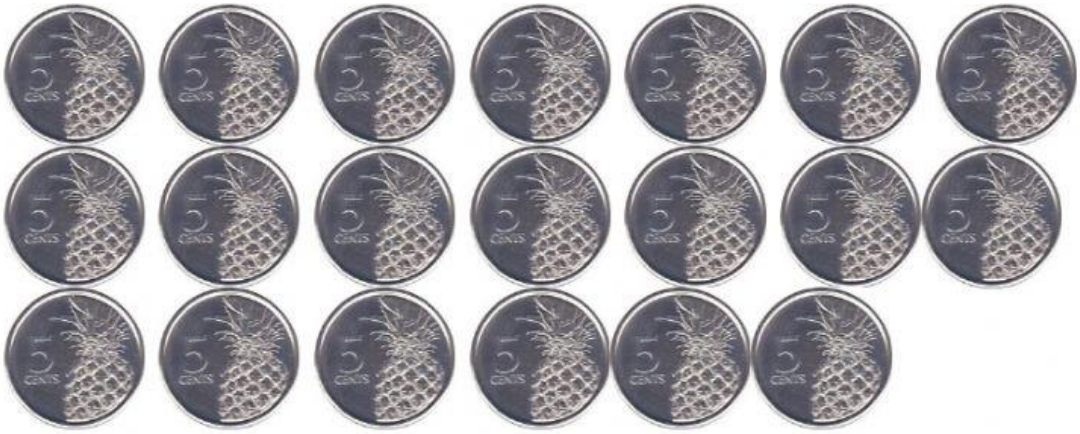

Count the group of nickels and select the item that can be bought with the group of nickels.

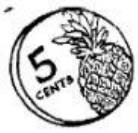	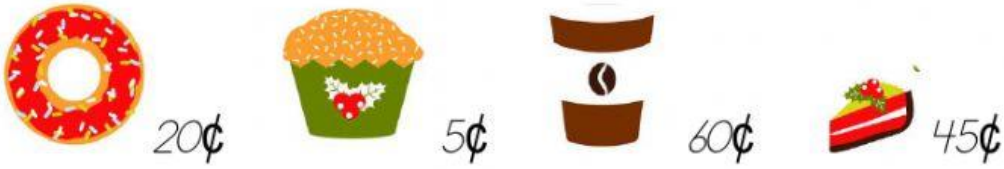
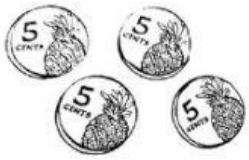	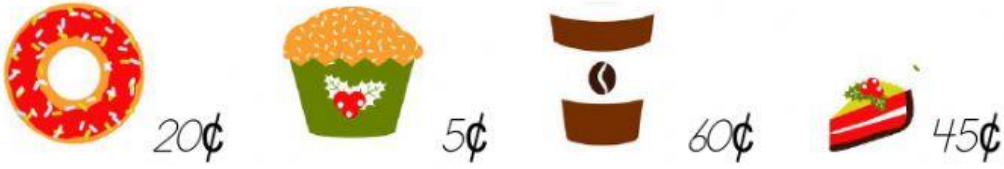
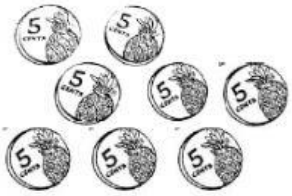	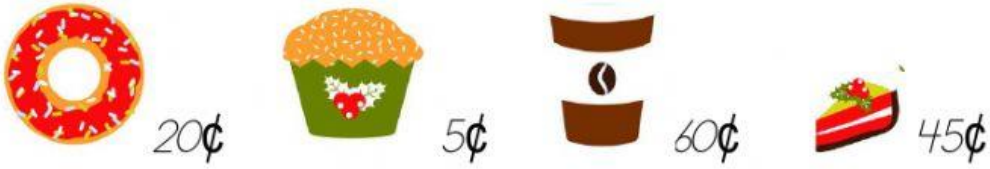

LIVEWORKSHEETS

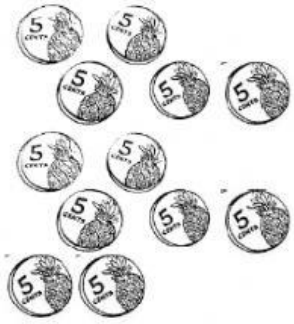	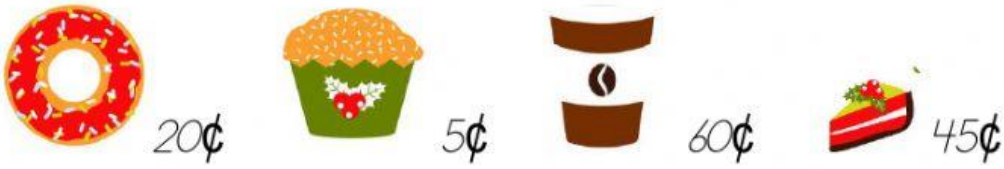

LIVEWORKSHEETS