LKPD

MATEMATIKA

MENGENAL BILANGAN

KELAS 1

Dibuat oleh: Rizky Zulfa Amelia (2410125220151)

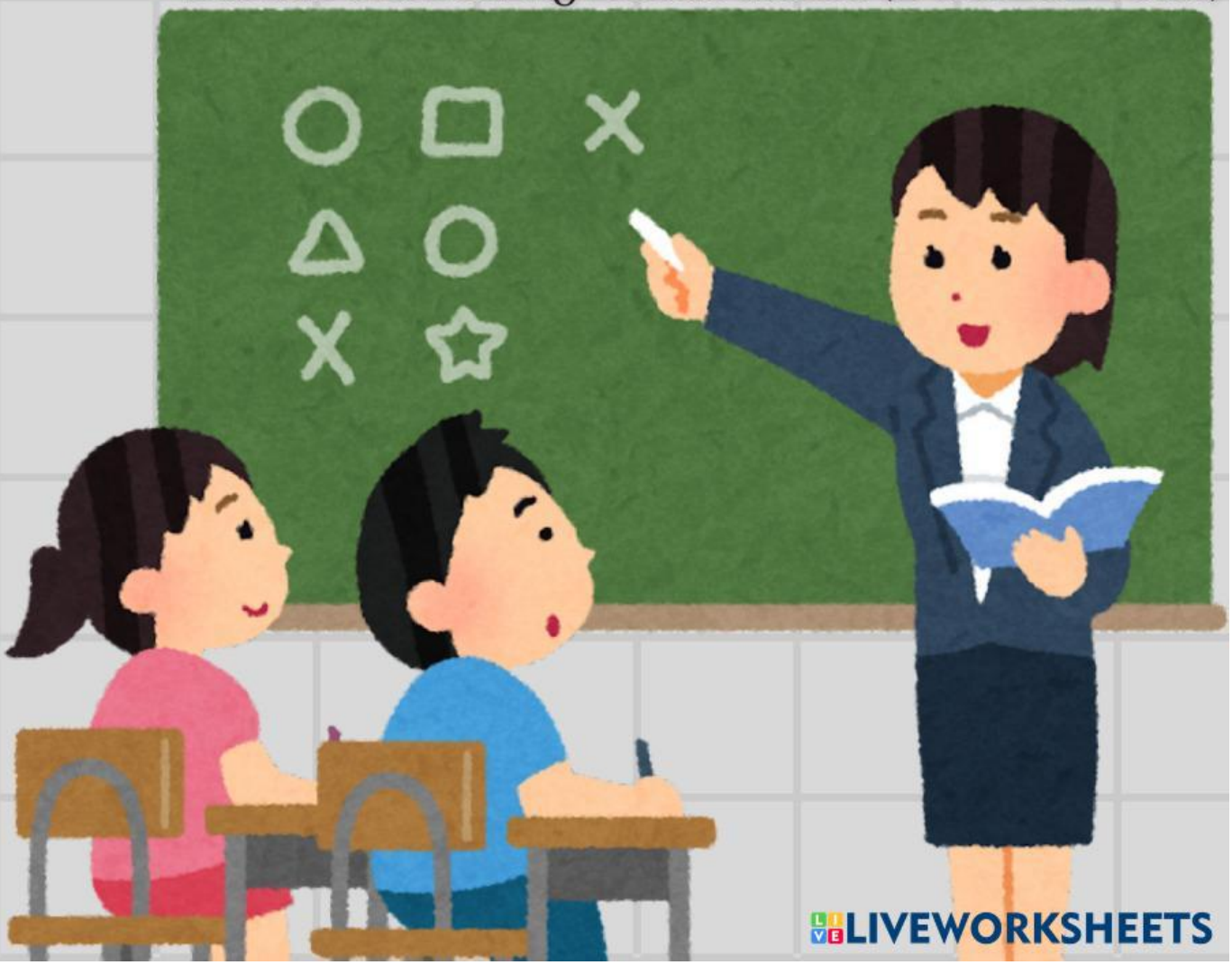

LIVEWORKSHEETS

Tujuan Pembelajaran

1. Siswa dapat mengelompokkan binatang berdasarkan jumlah kakinya, khususnya binatang berkaki empat, dengan cara membulatkan (menggambar lingkaran) pada binatang yang sesuai.

2. Siswa dapat mengenali bentuk bangun datar (segitiga, persegi panjang, dan lingkaran) melalui gambar.

3. Siswa dapat menghitung jumlah binatang dalam gambar dengan cermat.

4. Siswa dapat menuliskan hasil hitungan dengan benar.

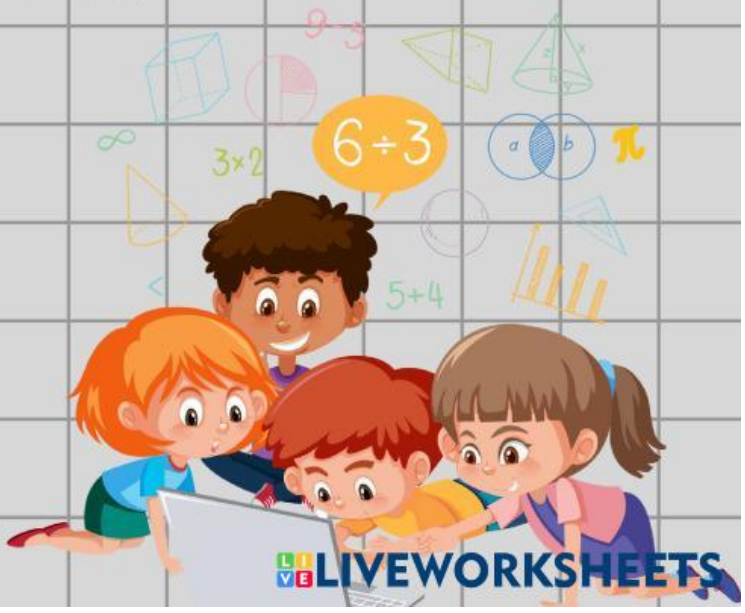

LIVEWORKSHEETS

Nama: Kelas:

BERHITUNG

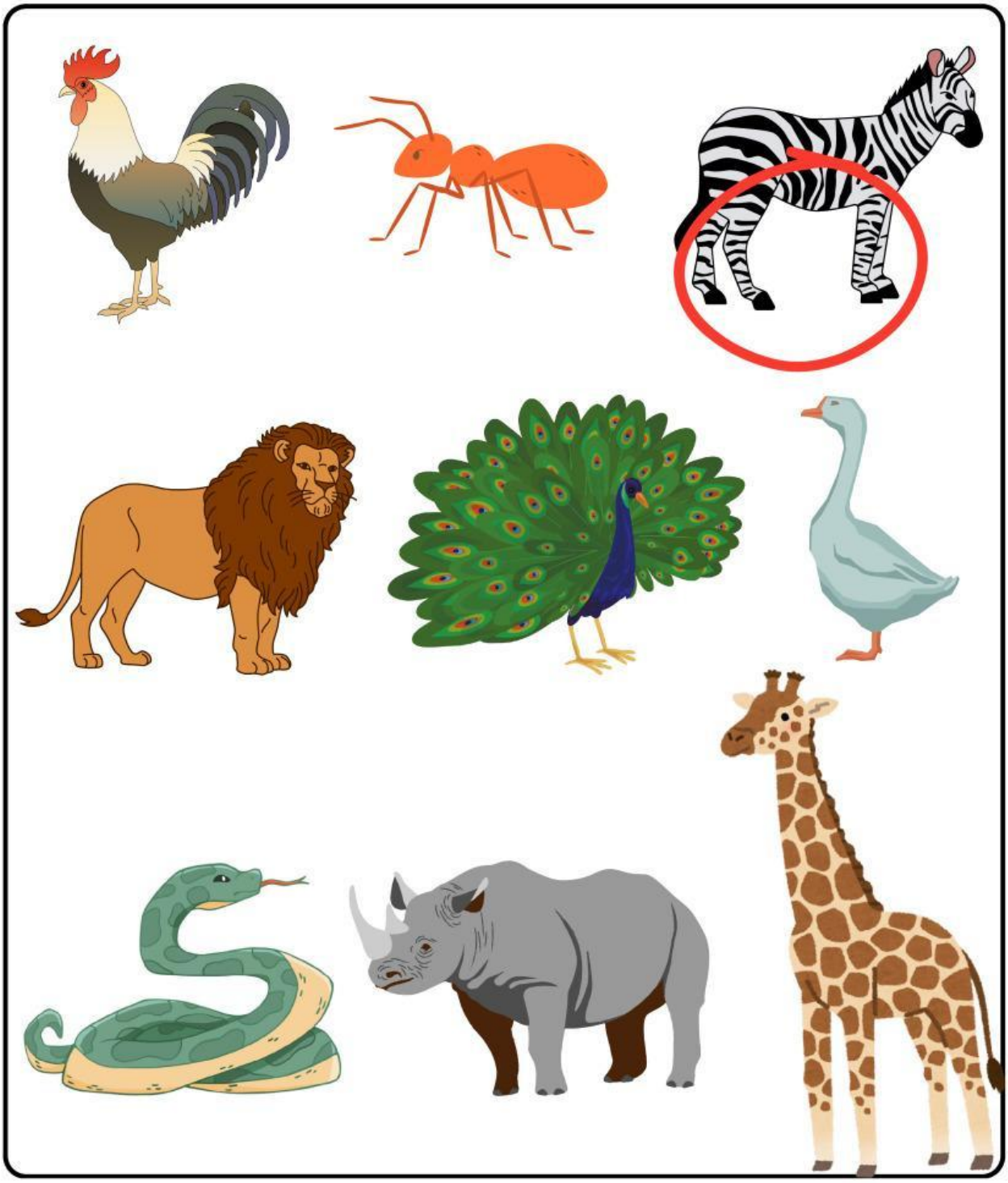

Lingkari gambar binatang yang ber-kaki empat seperti zebra, singa, badak dan jerapah . Jangan lingkari binatang dengan jumlah kaki berbeda, seperti ayam, semut, bebek, burung atau ular!

LIVEWORKSHEETS

Nama: Kelas:

BERHITUNG

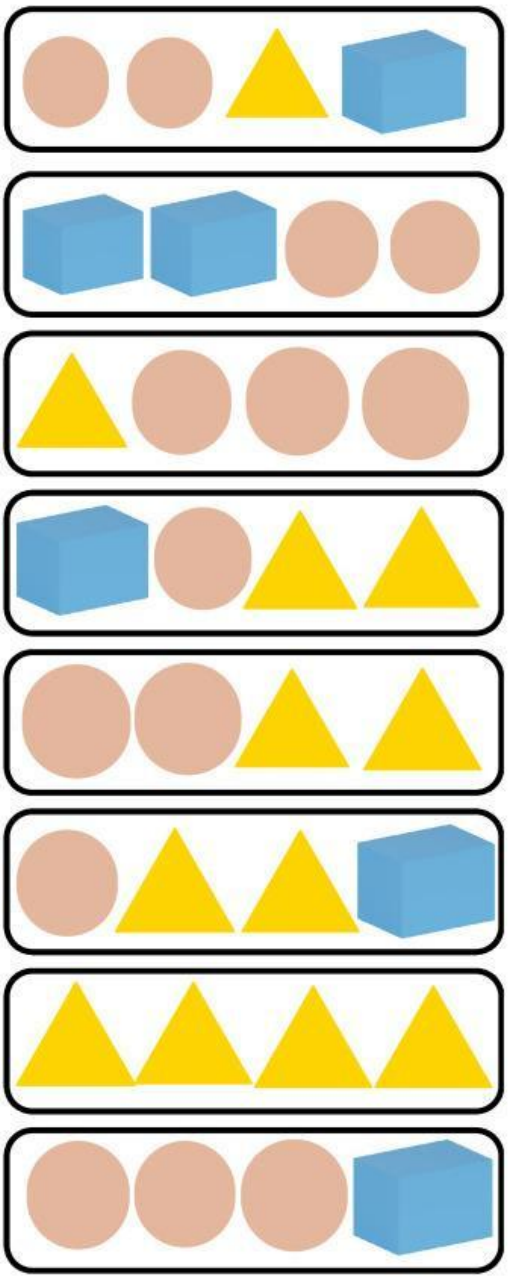

Hitunglah jumlah masing-masing bentuk lingkaran, segitiga serta balok dibawah ini.

Ayo mulai!

1	1	2

LIVEWORKSHEETS

Nama: Kelas:

BERHITUNG

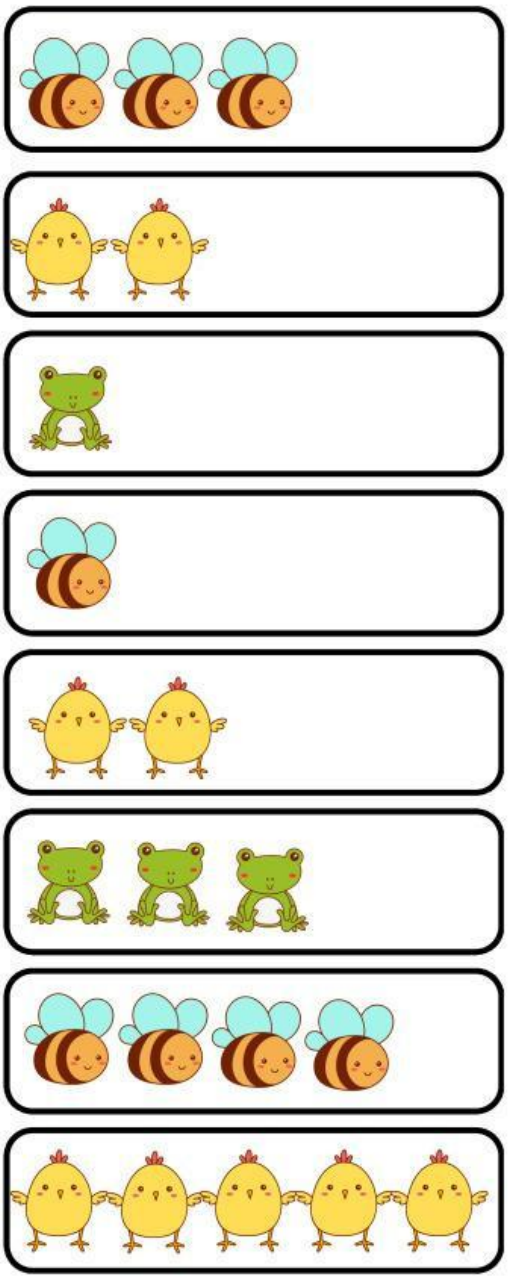

Hitunglah jumlah masing-masing hewan di tiap baris.

	3

LIVEWORKSHEETS