Line of Symmetry

Draw the line of symmetry for each shape. Write how many.

A.

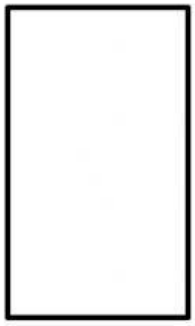

B.

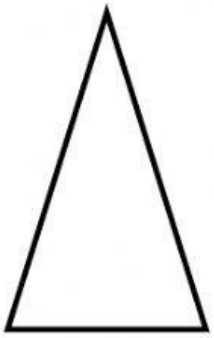

C.

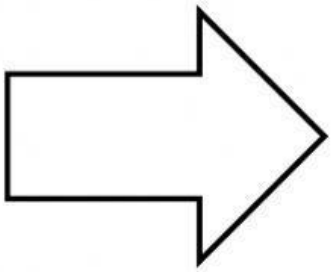

D.

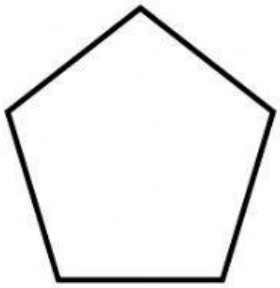

E.

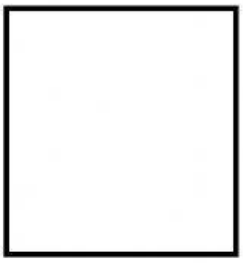

F.

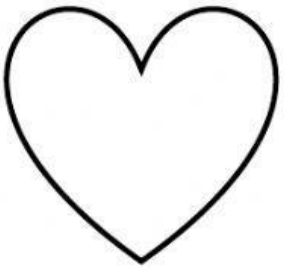

G.

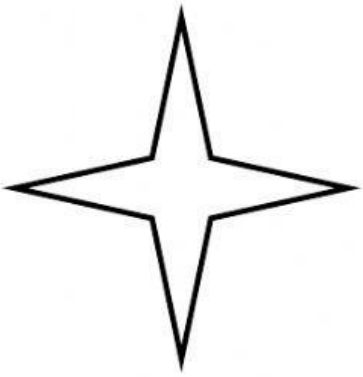

H.

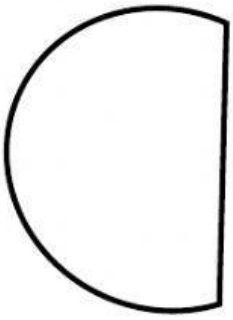

I.

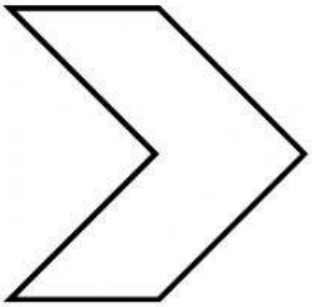

LIVEWORKSHEETS