LKPD

Matematika

Tema:

Bilangan

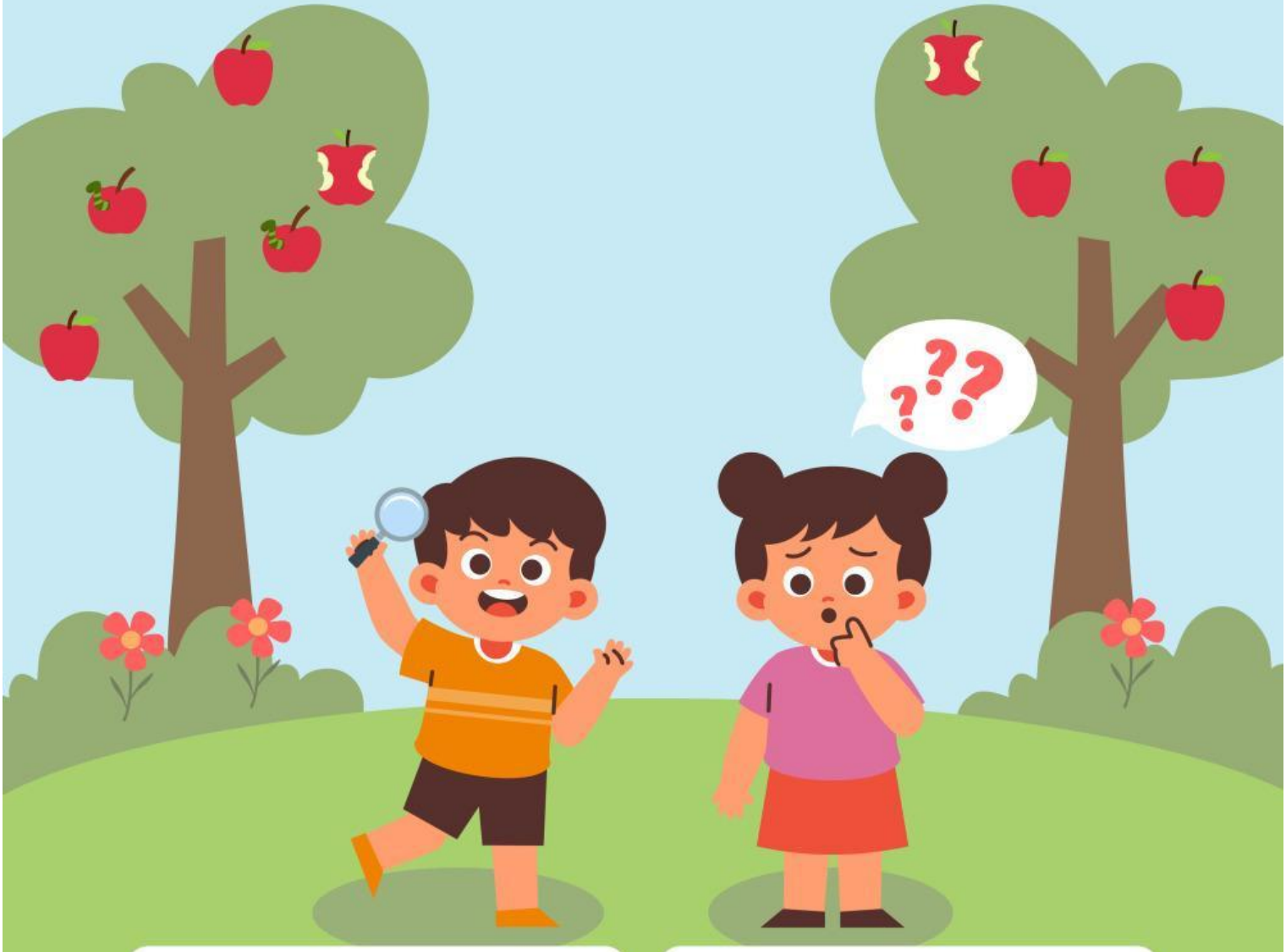

Nama:

Kelas:

LIVEWORKSHEETS

Nama : Tanggal :

AYO BERHITUNG

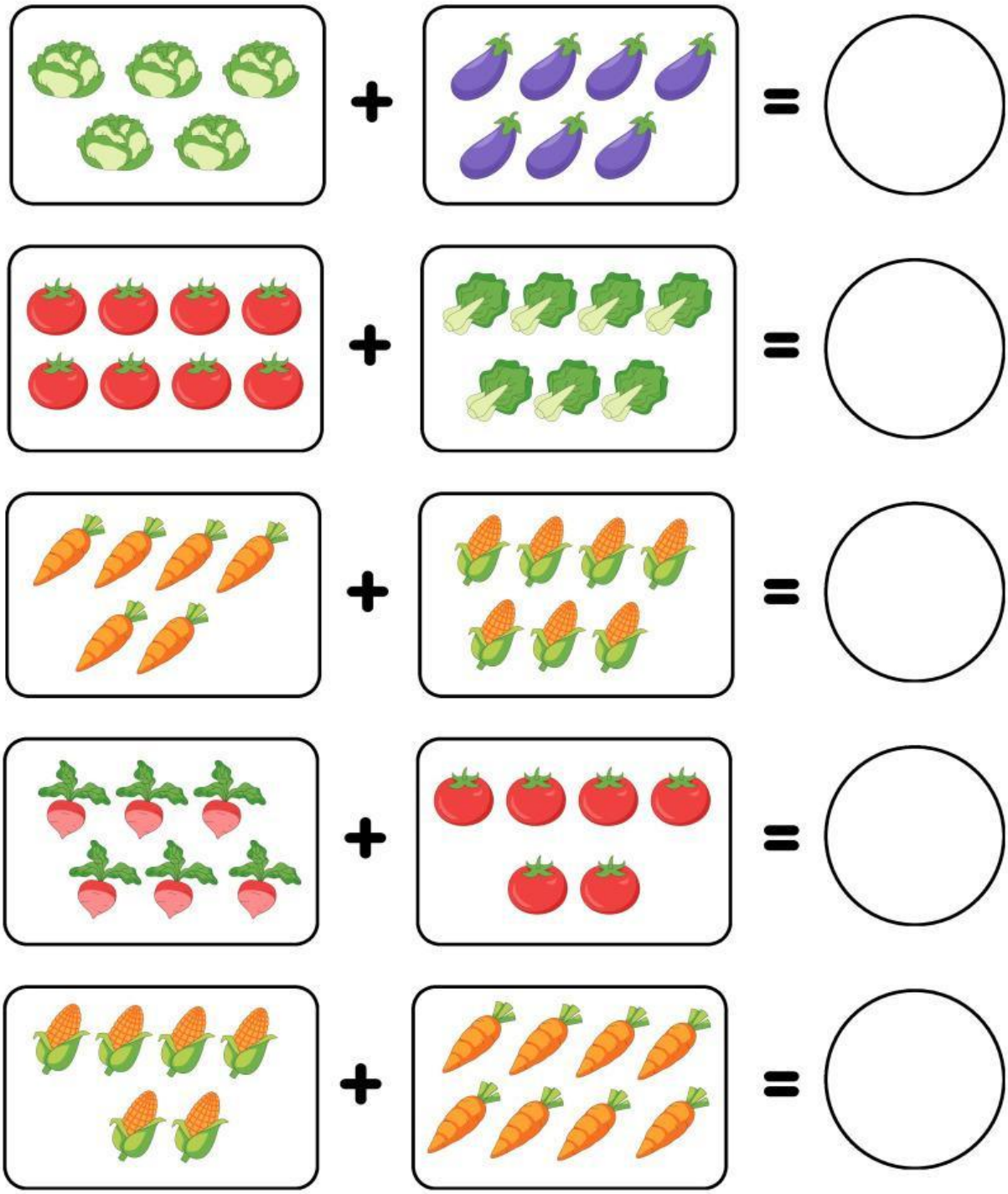

Hitunglah hasil dari operasi penjumlahan dibawah ini dengan benar!

LIVEWORKSHEETS

Nama: _____

Tanggal: _____

Menghitung 1-6

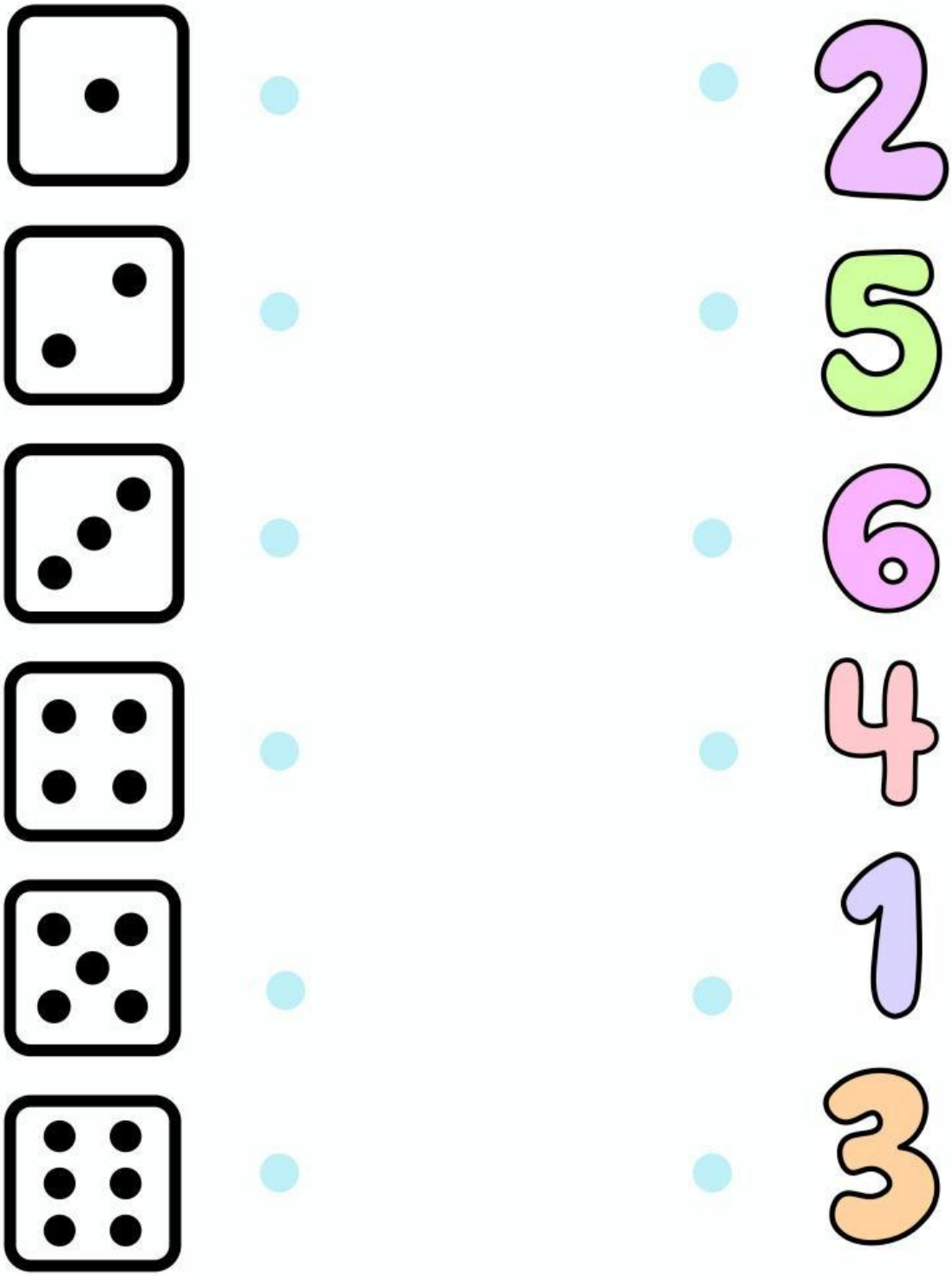

Hubungkanlah dengan garis jumlah titik pada sisi dadu dengan angka yang sesuai!

LIVEWORKSHEETS