PLANE SHAPES 2

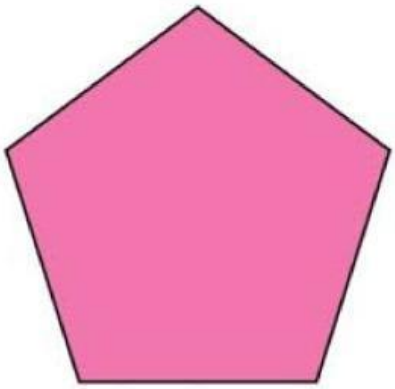

I am a _____ . rectangle pentagon square

I have ___ equal sides. 2 5 3

I have ___ corners. 2 4 5

LIVEWORKSHEETS

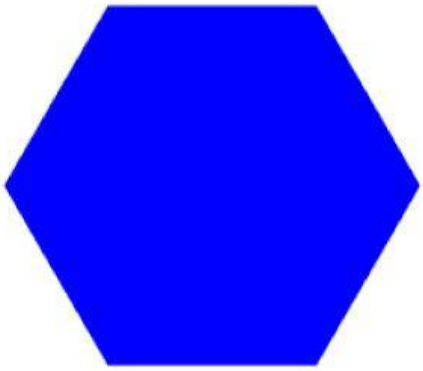

I am a _____ . hexagon triangle square

I have ___ equal sides. 2 6 4 5

I have ____ corners. 1 3 4 6

LIVEWORKSHEETS

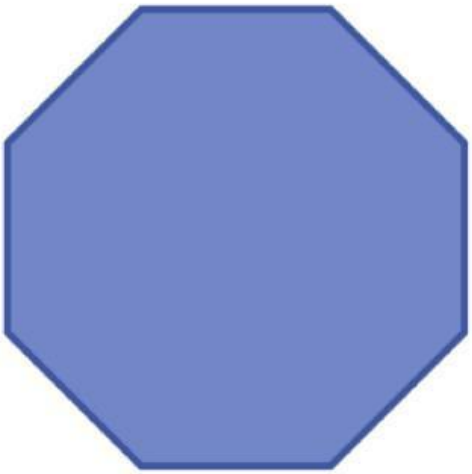

I am an _____ . octagon triangle rectangle

I have ___ equal sides. 2 8 4 5

I have ____ corners. 1 4 8

LIVEWORKSHEETS

Label the Shapes

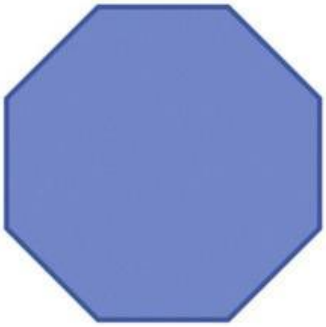

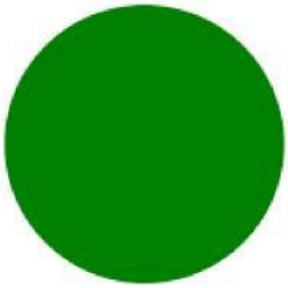

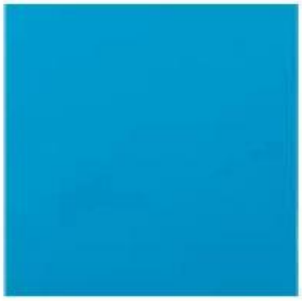

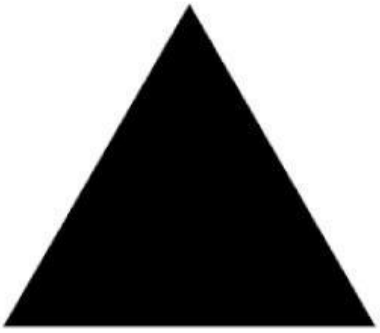

LIVEWORKSHEETS

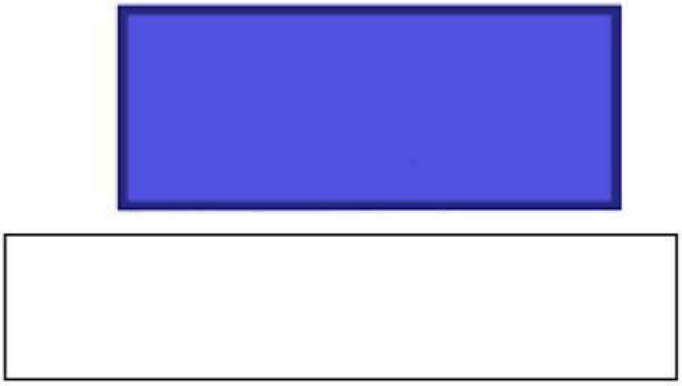

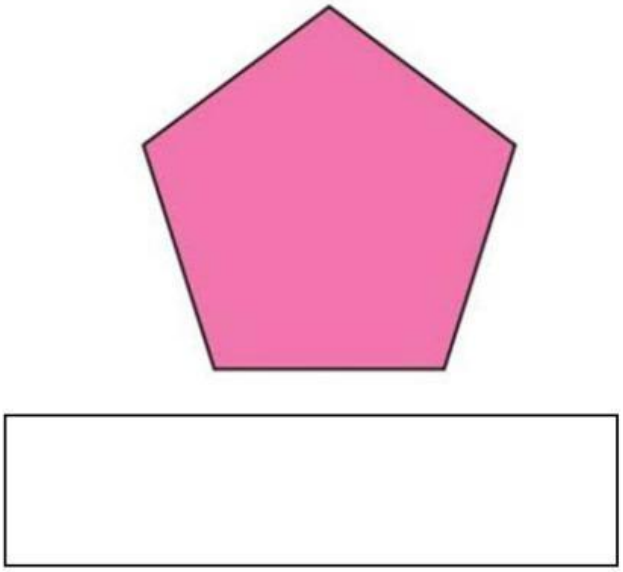

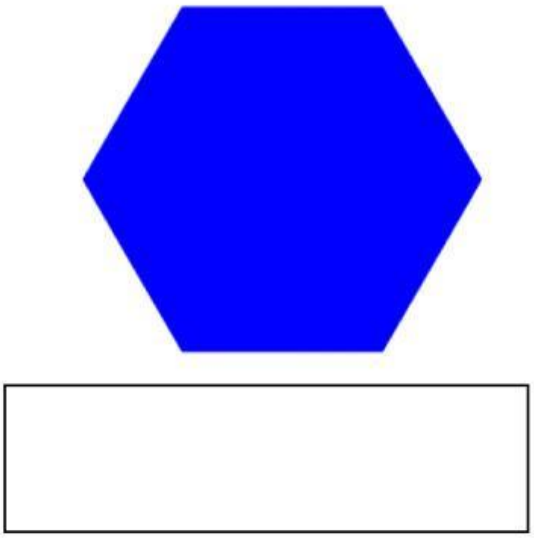

Hexagon Triangle Rectangle Octagon

Circle Square Pentagon

LIVEWORKSHEETS