Name: _____

Comparing Numbers

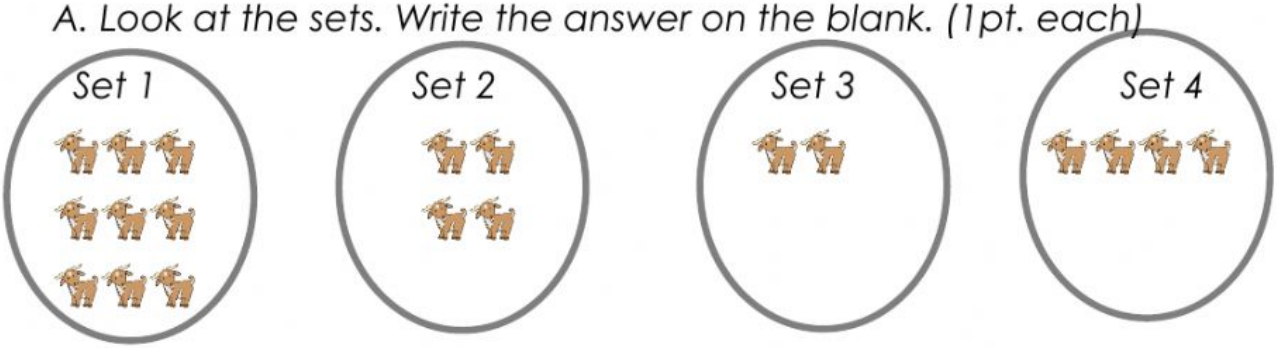

A. Look at the sets. Write the answer on the blank. (1pt. each)

1. Which set has the least amount?_____

2. Which set has the most?_____

3. Which sets have the same amount? _____ _____

A. Click the correct answer.

4.

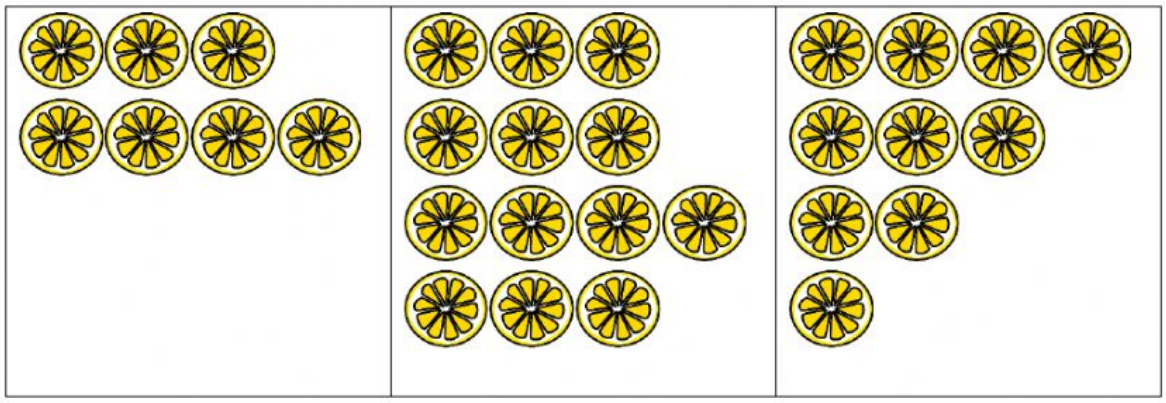

Pam needs 13 lemons to make lemonade. Which group has the amount of lemons Pam needs.?

5.

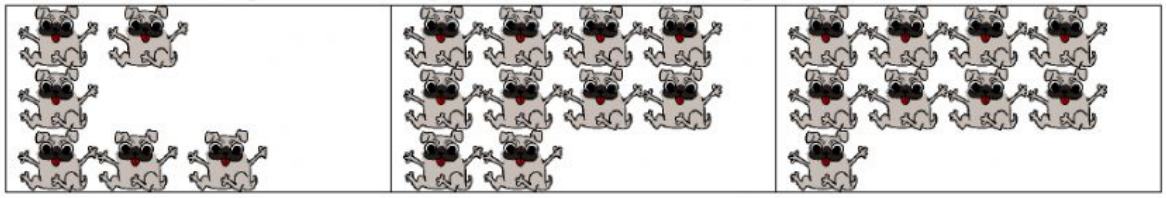

Max has 8 dogs. Which group has **less** dogs?

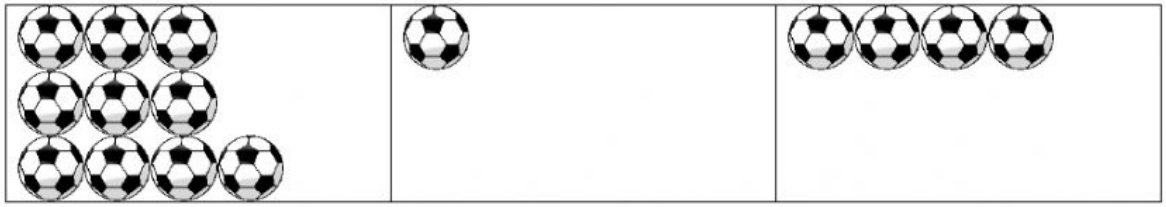

6 I have 4 balls. Which group has **more** balls?