Energy Transformations

- How does ENERGY transform in the following objects?

	ENERGY SOURCE	IT TRANSFORMS INTO
AN OVEN 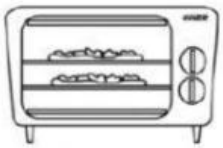	_____	_____
A PANEL 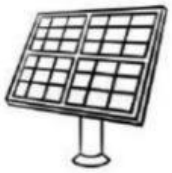	_____	_____
A SLINGSHOT 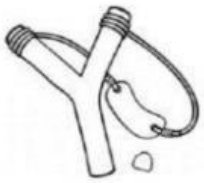	_____	_____
AN APPLE 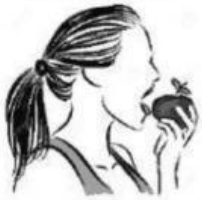	_____	_____

LIVEWORKSHEETS

A ROLLER COASTER 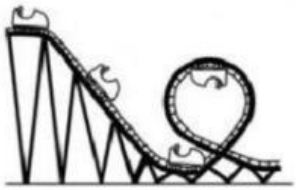	_____	_____
A CAR 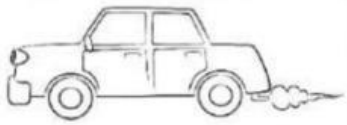	_____	_____
A LAMP 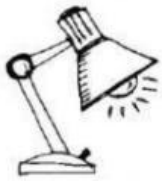	_____	_____

LIVEWORKSHEETS