NAME: _____

EXPANDED FORM

Directions: Fill in the chart below to show how many hundreds, tens and ones. The first one has been done for you.

234	200	+	30	+	4
513					
673					
947					
682					
870					
701					
457					

HOW DID YOU DO?

© 15Worksheets.com

LIVEWORKSHEETS