Identify whether the following figures are polygon or not a polygon:

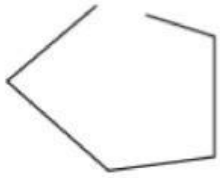	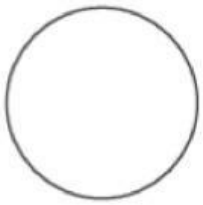
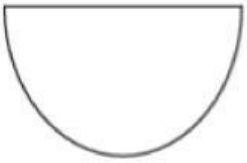	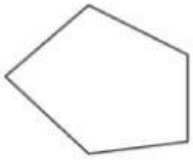
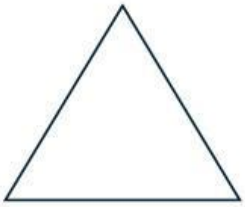	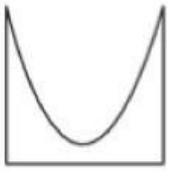
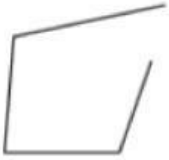	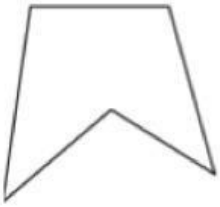

LIVEWORKSHEETS

Identify whether the following figure is a regular polygon or an irregular polygon:

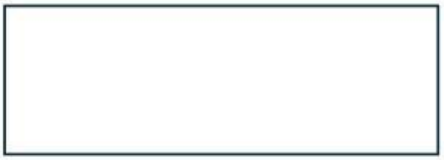	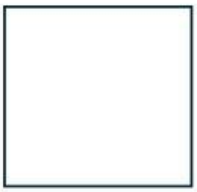
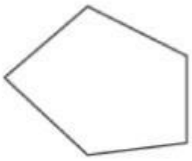	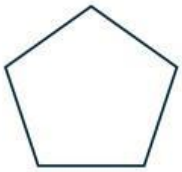
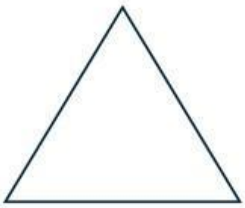	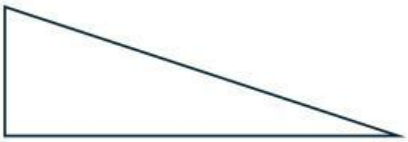
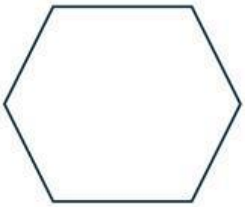	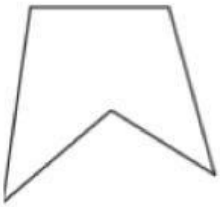

LIVEWORKSHEETS