Name: _____

Mathematics

Money Nickels

Count the group of nickels and write the amount.

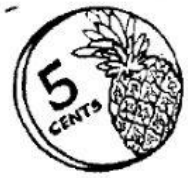 _____¢	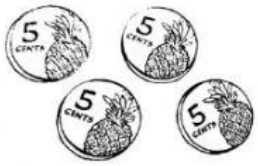 _____¢
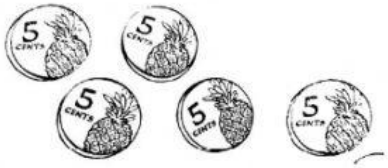 _____¢	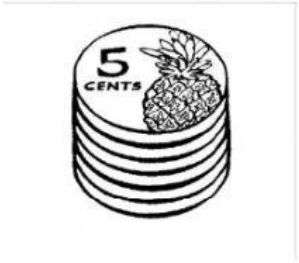 _____¢
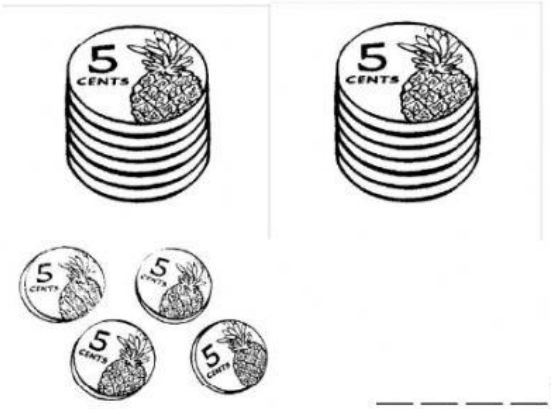 _____¢	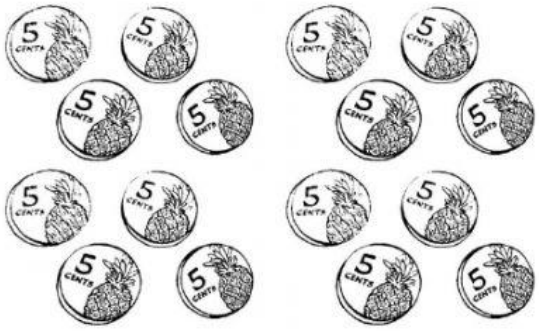 _____¢

LIVEWORKSHEETS

LIVEWORKSHEETS