Estimate and Count

1) 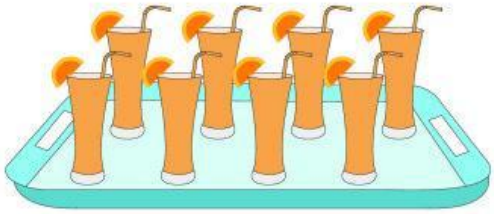

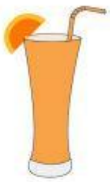

What is your estimation? _____

What is the actual count? _____

2) 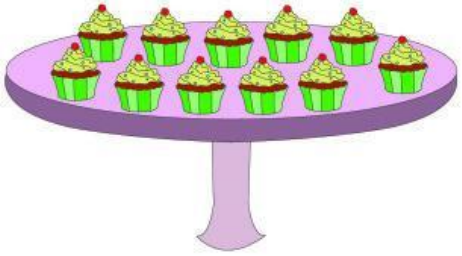

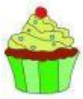

What is your estimation? _____

What is the actual count? _____

3) 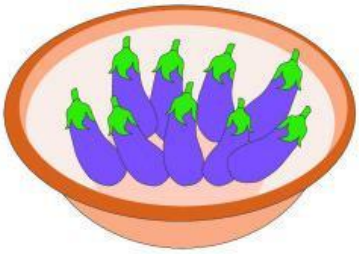

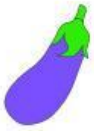

What is your estimation? _____

What is the actual count? _____

4) 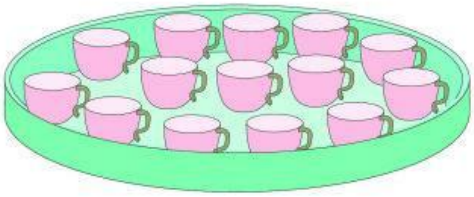

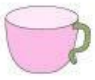

What is your estimation? _____

What is the actual count? _____

5) 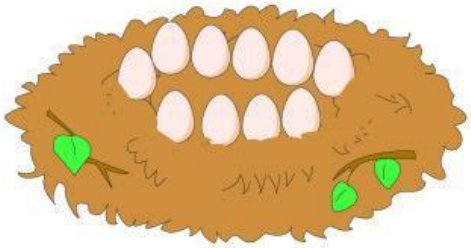

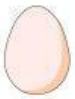

What is your estimation? _____

What is the actual count? _____

LIVEWORKSHEETS

Estimate and Count

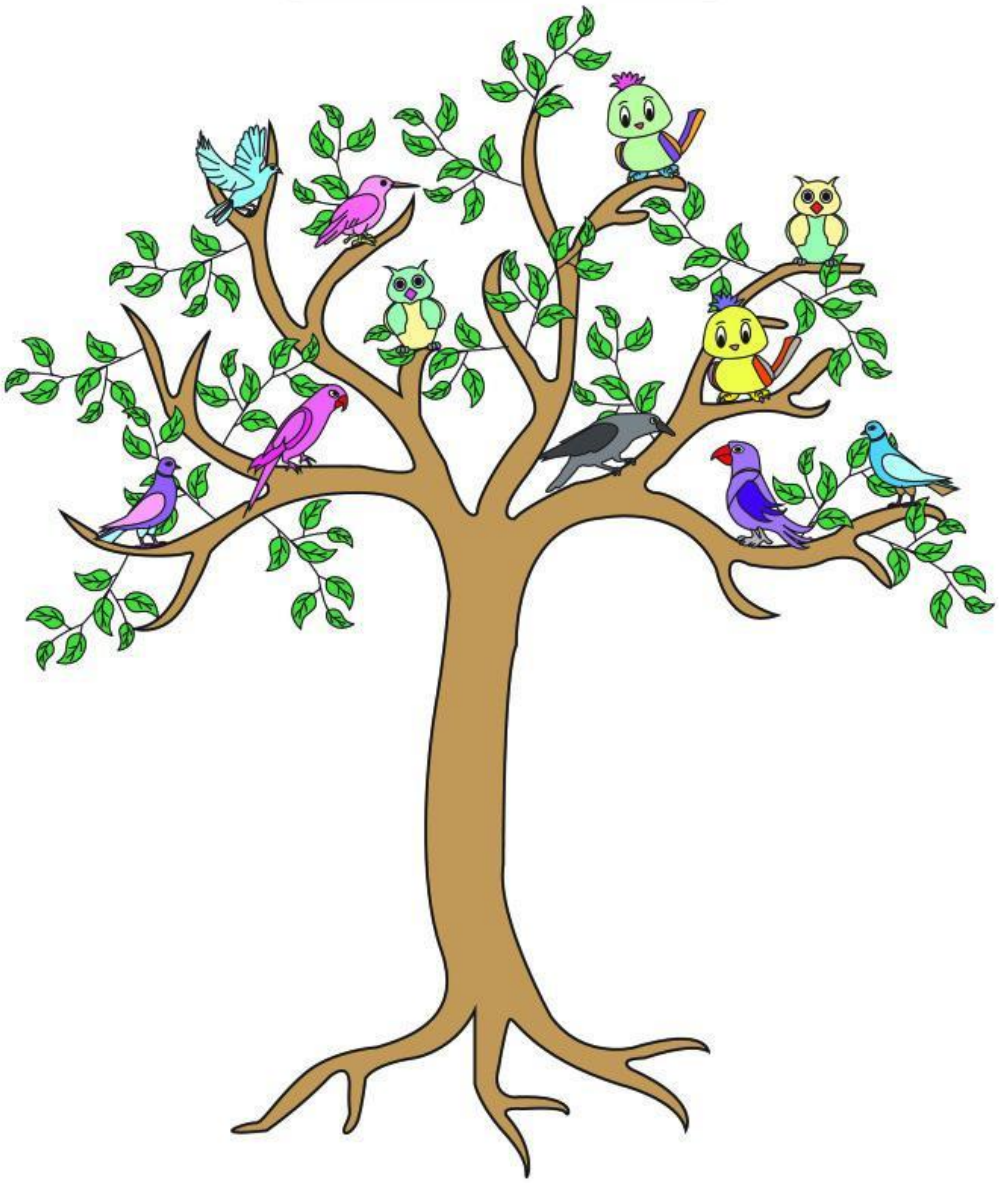

1. Estimate the number of birds on the tree.

_____

2. Count the exact number of birds.

_____

3. Did you underestimate or overestimate?

_____

LIVEWORKSHEETS